Polecenie: Wykonaj obliczenia.

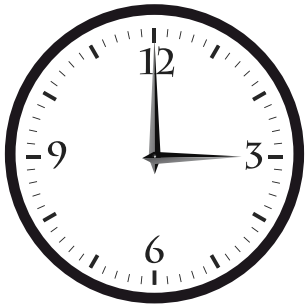

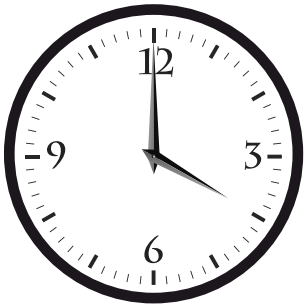

... + ... =

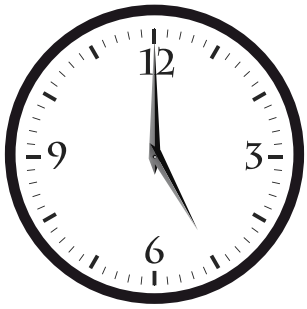

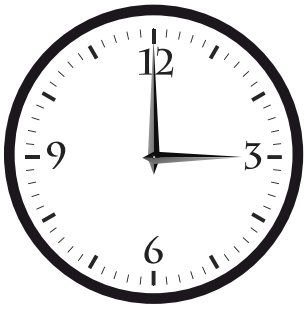

... - ... =

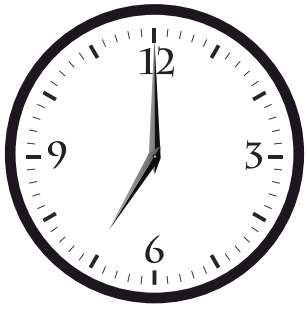

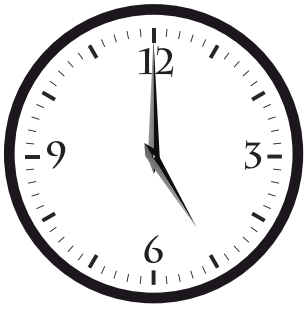

... - ... =

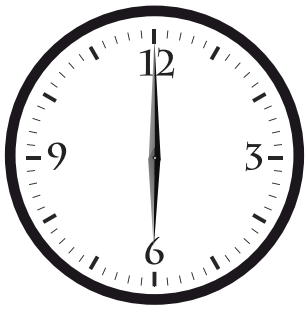

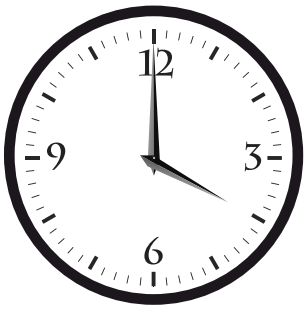

... + ... =

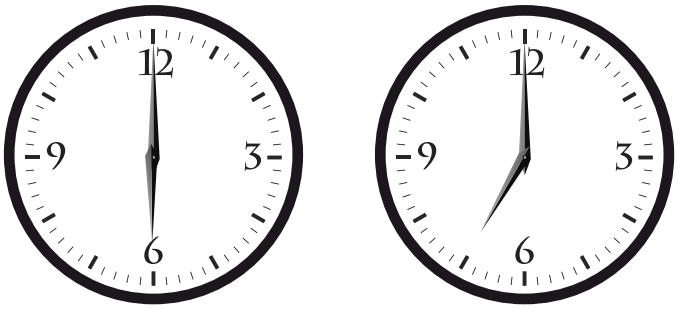

*

12
9
3
6
12
9
3
6

... + ... =