



Scenariusz nr 3 Ile tu ławek!
Polecenie: Policz i połącz zbiór z liczbą.




4



7


9

5




6

8



3



1

2

10