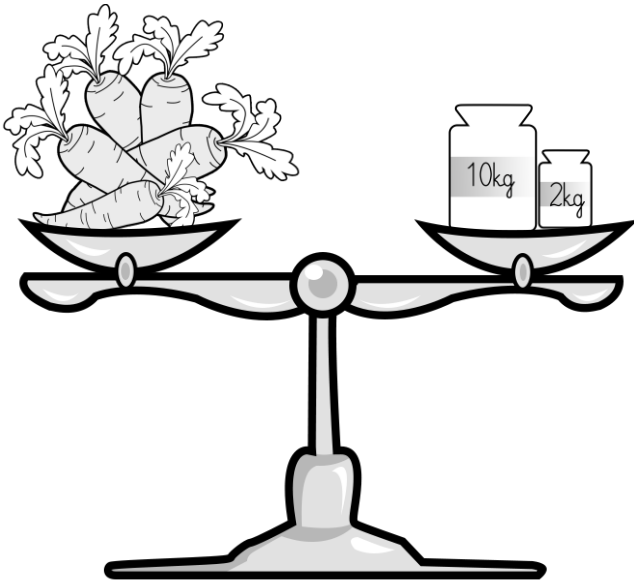






1. Policz, ile waży towar na wadze.




$$10\text{kg} + \quad =$$



$$\quad =$$



$$\quad =$$



$$\quad =$$

