ZESTAW ĆWICZEŃ DO BLOKU MATEMATYCZNO-PRZYRODNICZEGO

GIMNAZJUM

zestawy dla uczniów niewidomych

(do uwypuklenia na papierze puchnącym)

zestawy dla uczniów słabo widzących

Autorzy:

mgr Anna Kołosowska

dr Wiesława Karasińska

mgr Lucyna Kołomyjec

mgr Ewa Dziewiątkowska

mgr Beata Cieślińska - Bodzioch

mgr Magdalena Maciejak

Projekt „Bliżej świata – od konkretu do abstrakcji" jest współfinansowany ze środków Unii Europejskiej w ramach Europejskiego Funduszu Społecznego
Poddziałanie 3.3.4. POKL

Rysunki do bloku matematyczno-przyrodniczego BIOLOGIA

Autor: ***Wiesława Karasińska***

1. Kształty komórek bakterii
2. Budowa komórki roślinnej i zwierzęcej
3. Konwalia majowa – systematyka
4. Mak polny – systematyka
5. Szarotka – występowanie
6. Kształty i unerwienie blaszki liściowej – cz 1
7. Kształty i unerwienie blaszki liściowej – cz 2
8. Rozpoznawanie gatunków na podstawie blaszki liściowej
9. Budowa rośliny okrytonasiennej
10. Budowa owocu
11. Budowa ryby
12. Ryby słodkowodne w Polsce
13. Ryby morskie
14. Rekin – ryba chrzęstnoszkieletowa
15. Wieloryb
16. Orki
17. Narwal
18. Budowa jaja
19. Rozpoznawanie zwierząt
20. Parki Narodowe w Polsce

Rysunki do bloku matematyczno-przyrodniczego CHEMIA

Autor: ***Anna Kołosowska***

1. Atomy i cząsteczki
2. Modele atomów różnych pierwiastków
3. Model atomu tlenu
4. Cząsteczki dwuatomowe gazów
5. Izotopy wodoru
6. Jądro atomowe
7. Cząsteczka wody
8. Cząsteczka tlenku węgla
9. Cząsteczka tlenku siarki
10. Asocjacja cząsteczki wody
11. Gęstość gazów
12. Skład procentowy powietrza
13. Metryka pierwiastka
14. Lantanowce, aktynowce
15. Układ okresowy pierwiastków
16. Pierwiastki grup głównych od I do IV okresu
17. Dawne nazwy pierwiastków
18. Substancje szkodliwe
19. Substancje żrące
20. Termometr

Rysunki do bloku matematyczno-przyrodniczego FIZYKA

Autor: ***Beata Cieślińska-Bodzioch***

1. Skale temperatur
2. Termometr lekarski
3. Anomalna rozszerzalność cieplna wody
4. Znaczenie anomalnej rozszerzalności wody w przyrodzie
5. Zjawisko rozszerzalności zamarzniętej wody – woda w temperaturze pokojowej
6. Zjawisko rozszerzalności zamarzniętej wody – woda w trakcie zamarzania
7. Linie energetyczne podczas lata
8. Linie energetyczne zimą
9. Bimetal
10. Ciało stałe
11. Ciecz
12. Gaz
13. Menisk wklęsły i wypukły
14. Topnienie wykres

Rysunki do bloku matematyczno-przyrodniczego MATEMATYKA

Autorki: ***Ewa Dziewiątkowska, Lucyna Kołomyjec***

1. Osie
2. Oś liczbowa
3. Oś przedział otwarty
4. Oś przedział domknięty
5. Układ współrzędnych
6. Układ współrzędnych punkty
7. Układ współrzędnych punkty
8. Układ współrzędnych punkty

Rysunki do bloku matematyczno-przyrodniczego GEOGRAFIA

Autor: ***Magdalena Maciejak***

1.

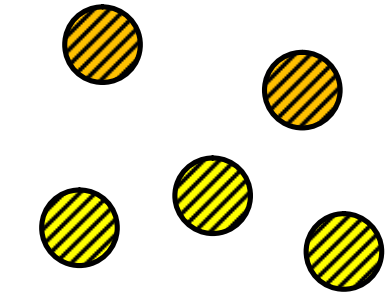

Czytanie współrzędnych geograficznych
2.

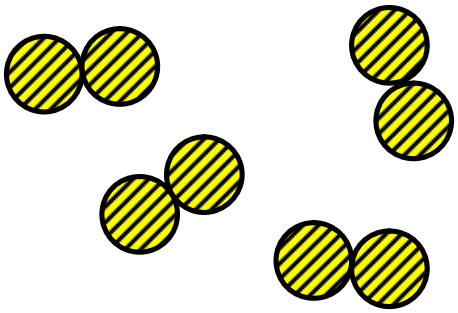

Czytanie współrzędnych geograficznych
3.

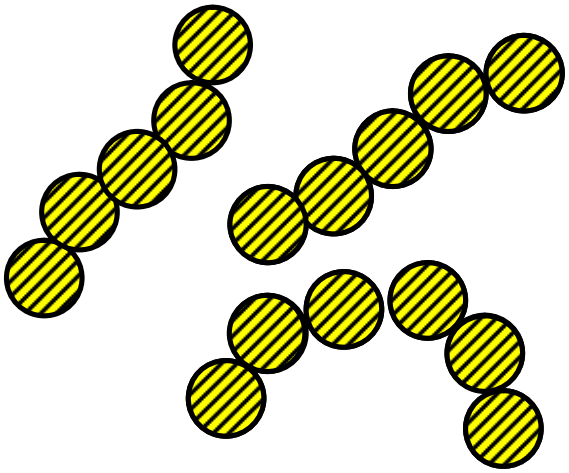

Kierunki świata
4.

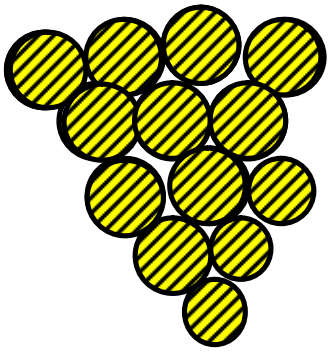

Obliczanie czasu słonecznego
5.

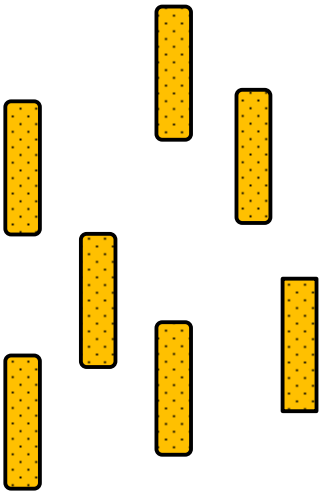

Obliczanie czasu słonecznego
6.

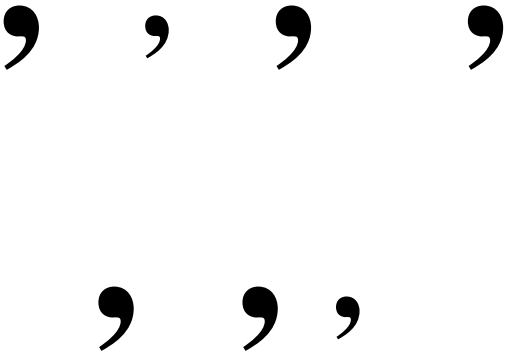

Obliczanie czasu słonecznego
7.

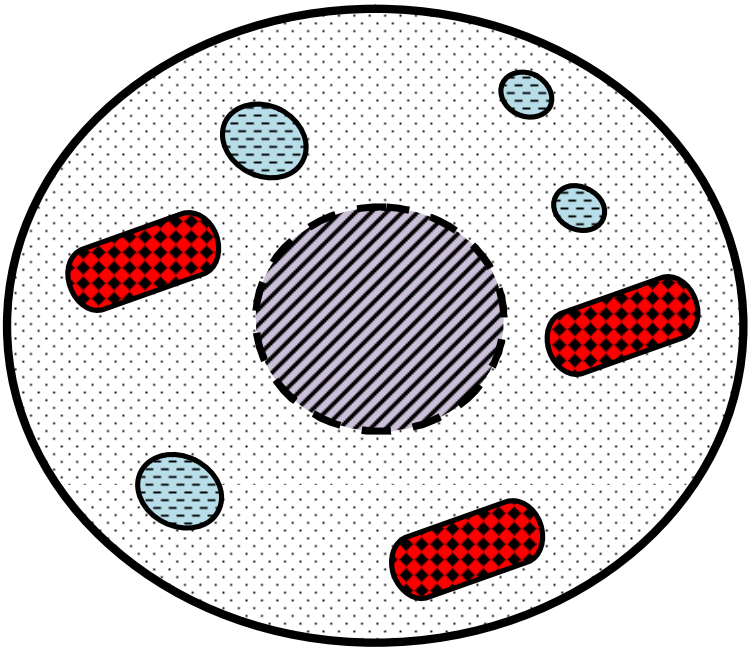

Meander
8.

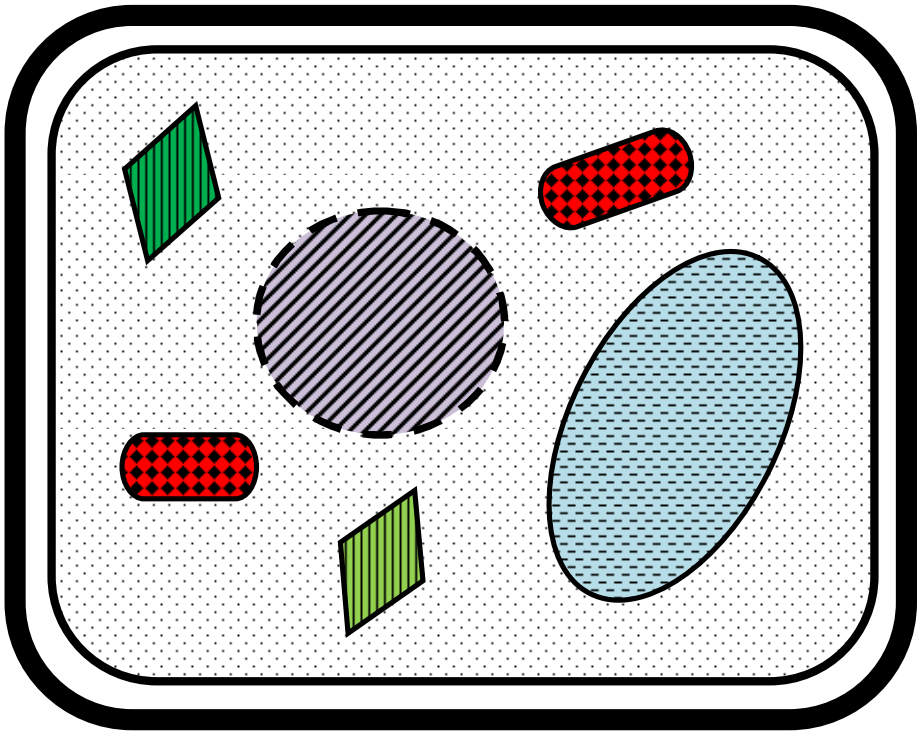

Starorzecza
9.

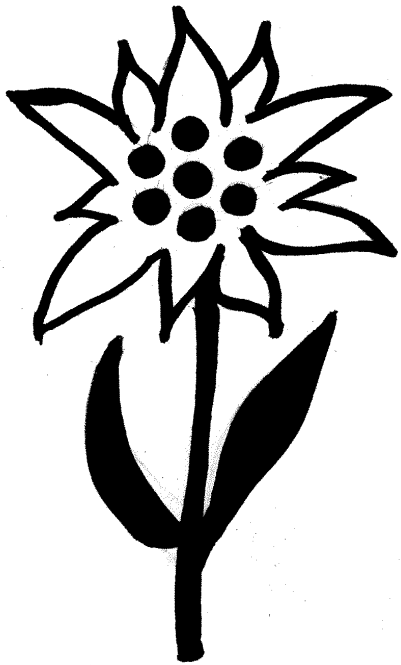

Współrzędne geograficzne Polski
10.

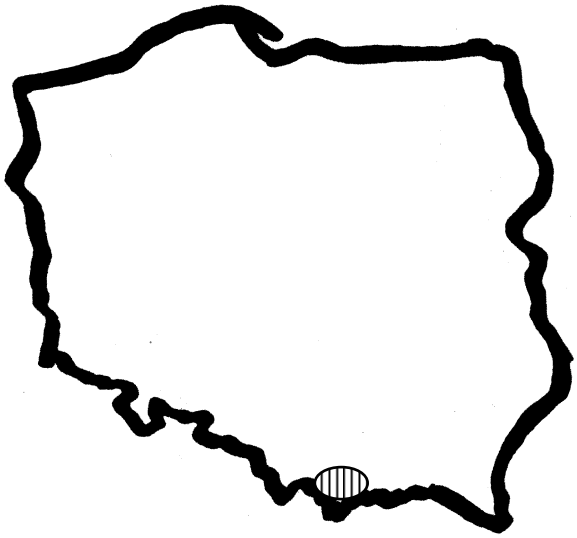

Podział administracyjny Polski

Biologia

Herbarium Classroom Resource

Oak Leaves

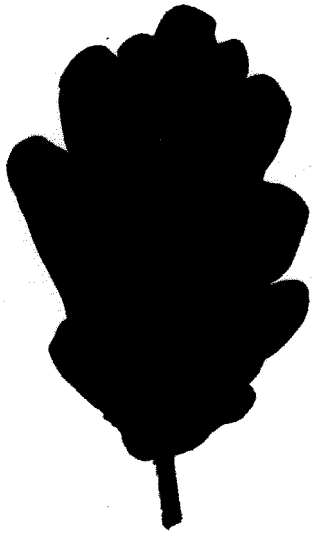

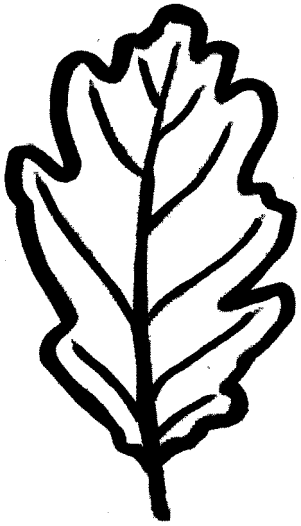

Dandelion Leaves

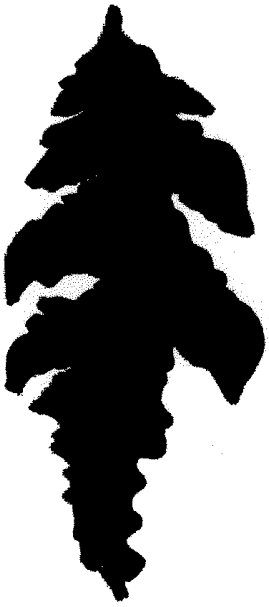

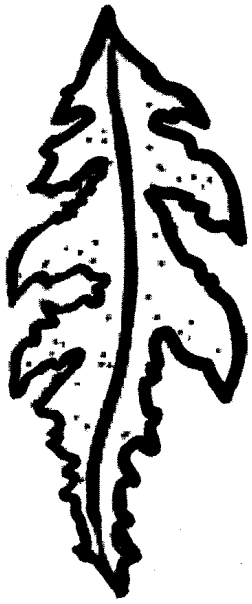

[illegible]

[illegible]

[illegible]

[illegible]

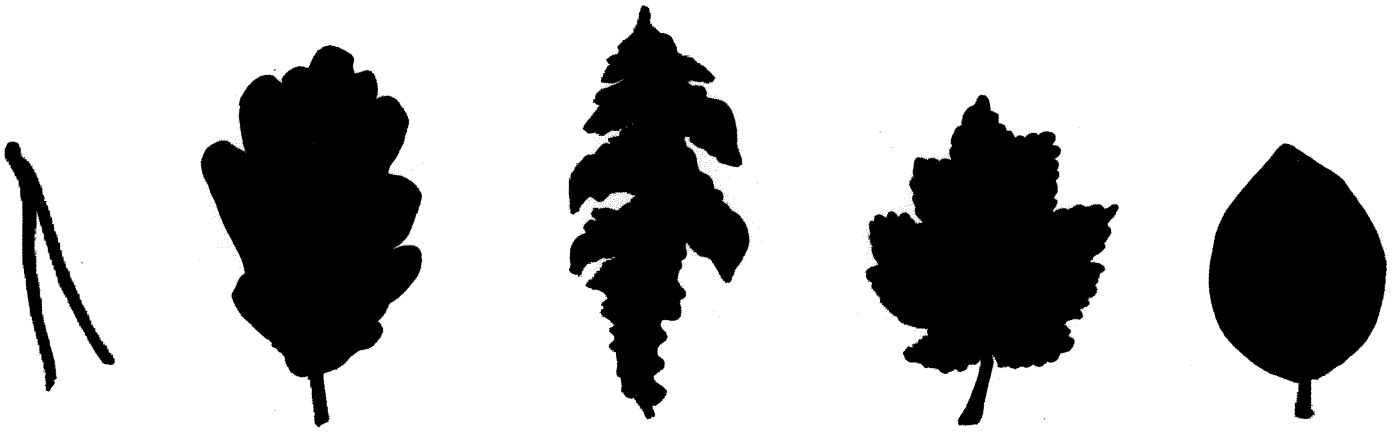

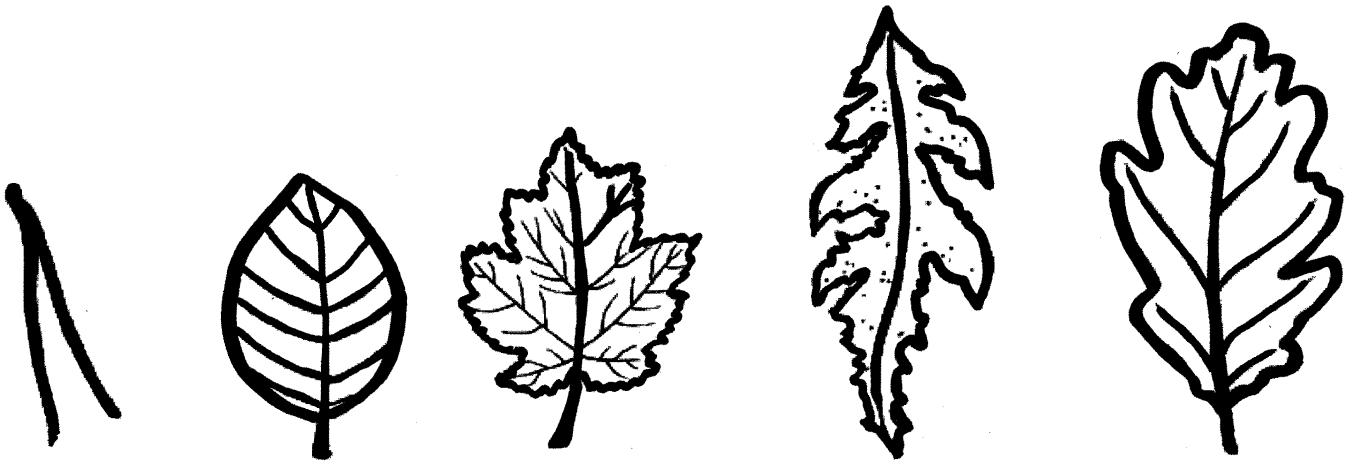

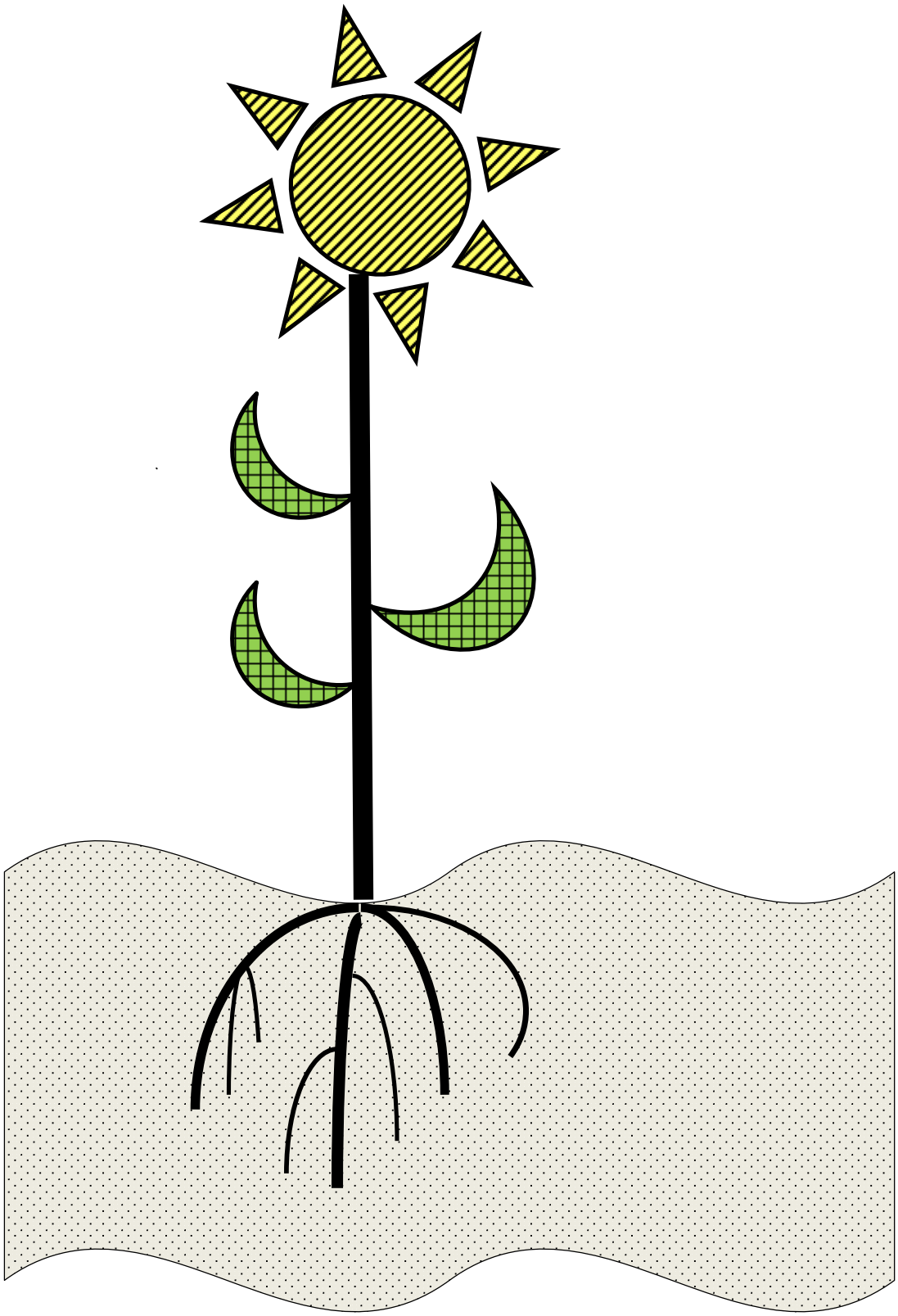

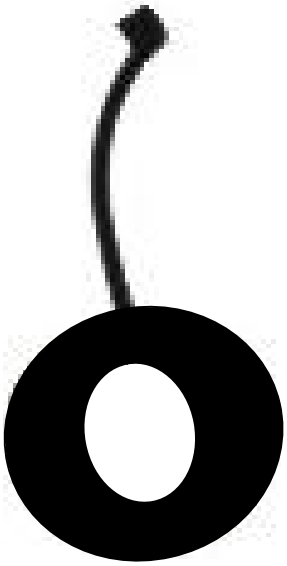

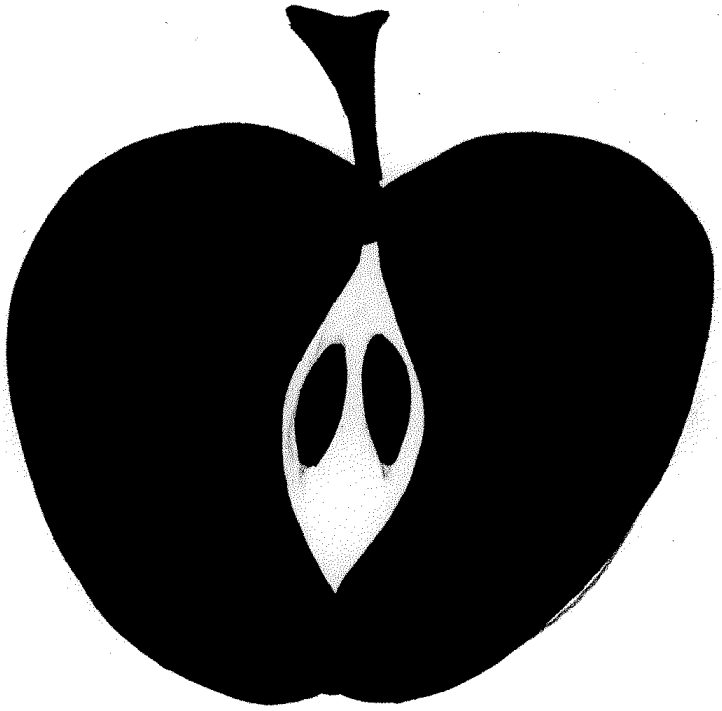

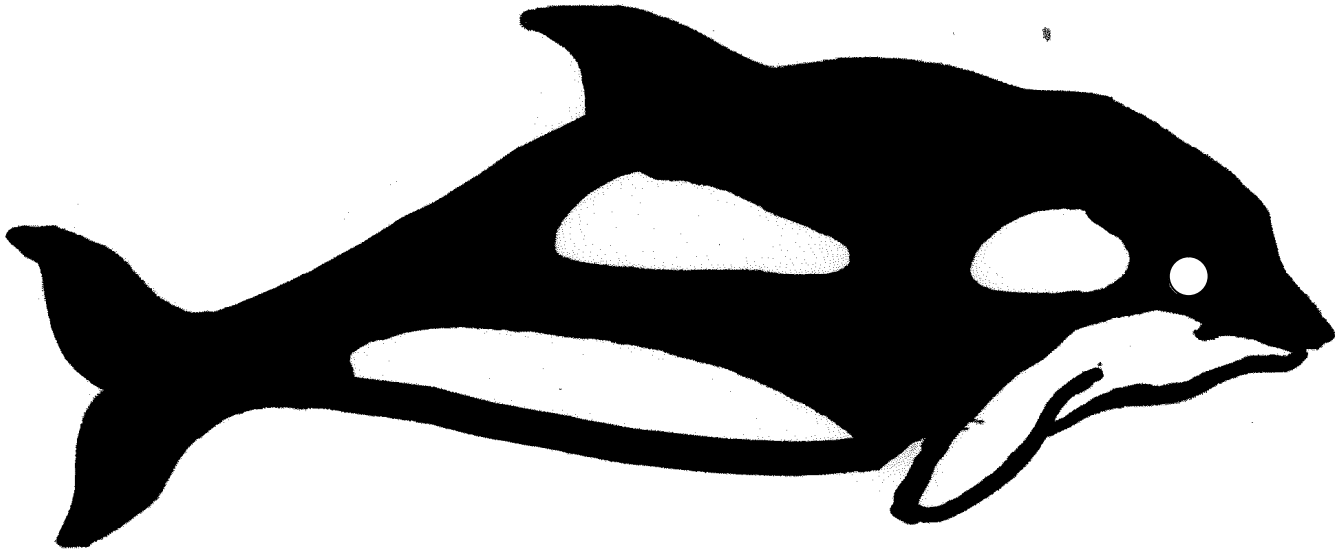

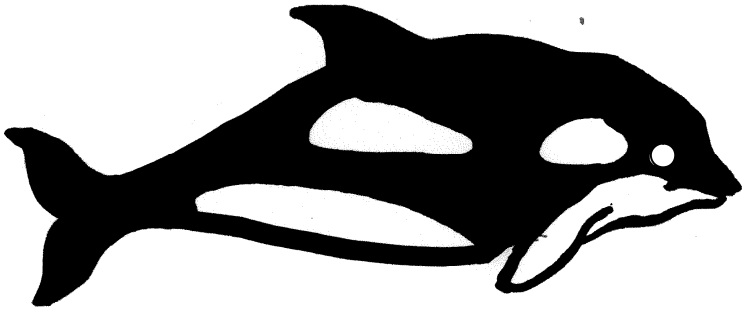

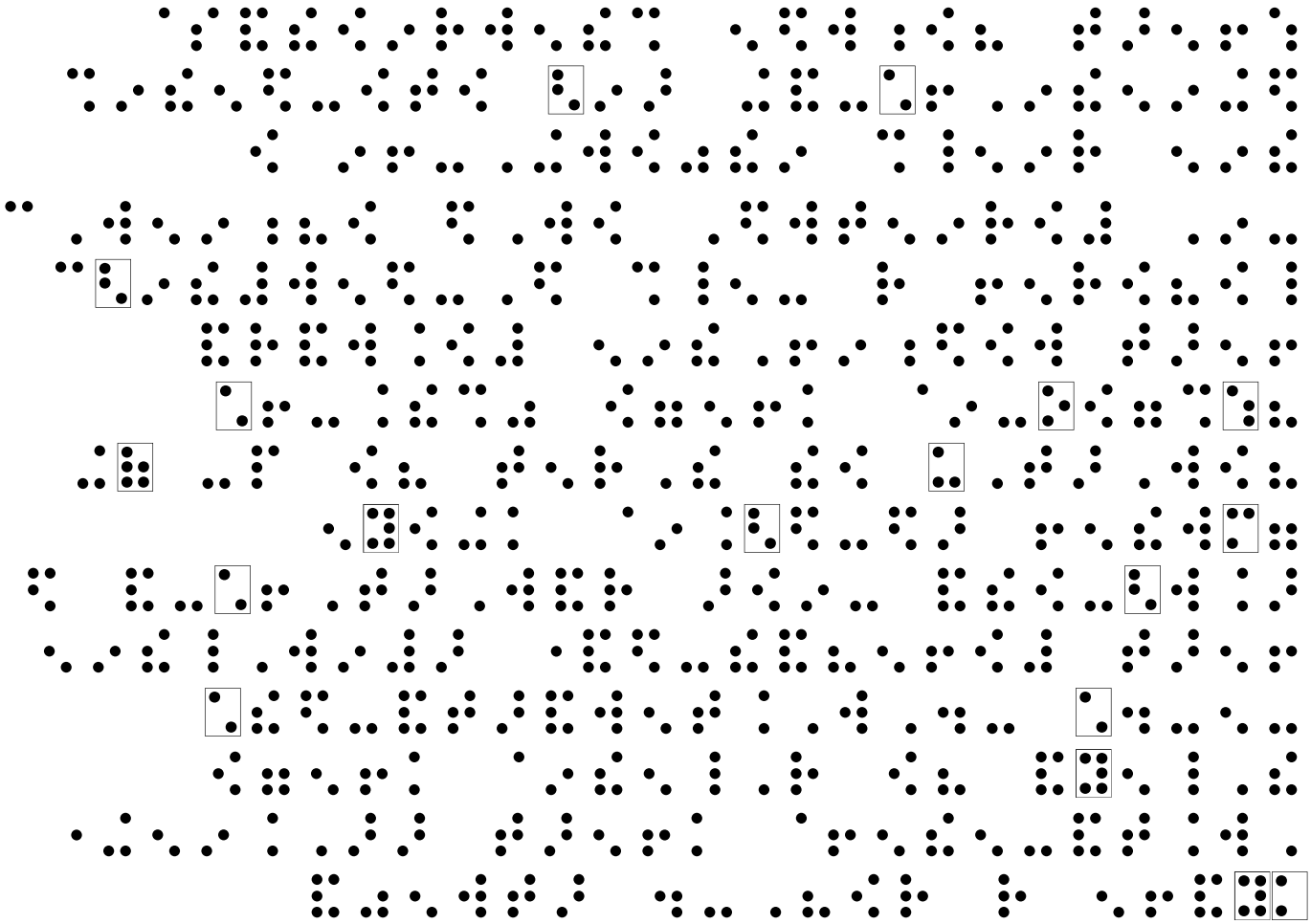

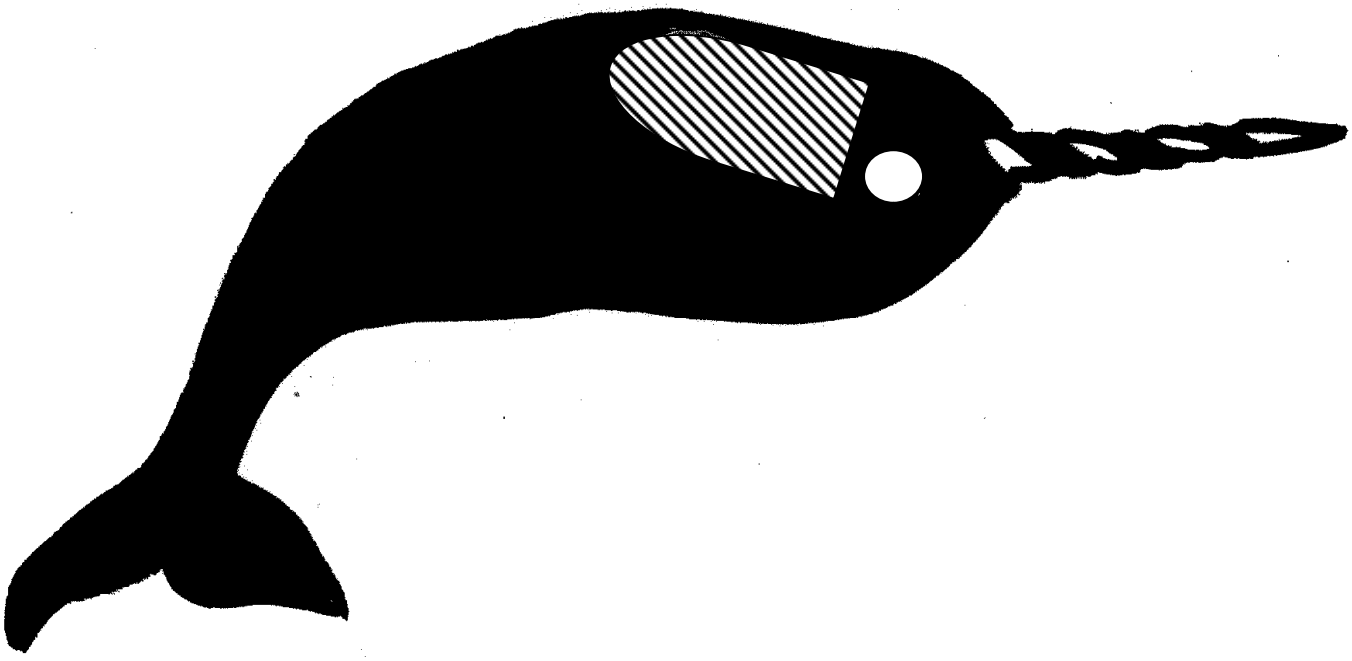

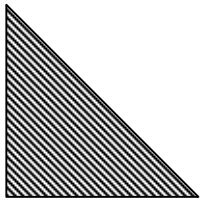

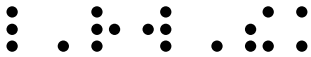

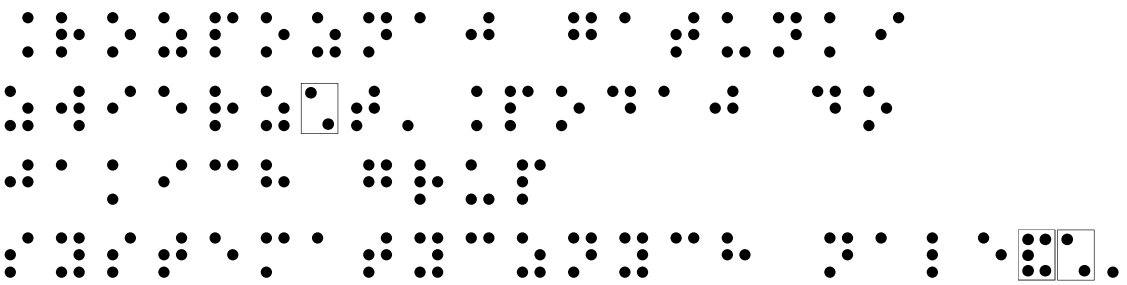

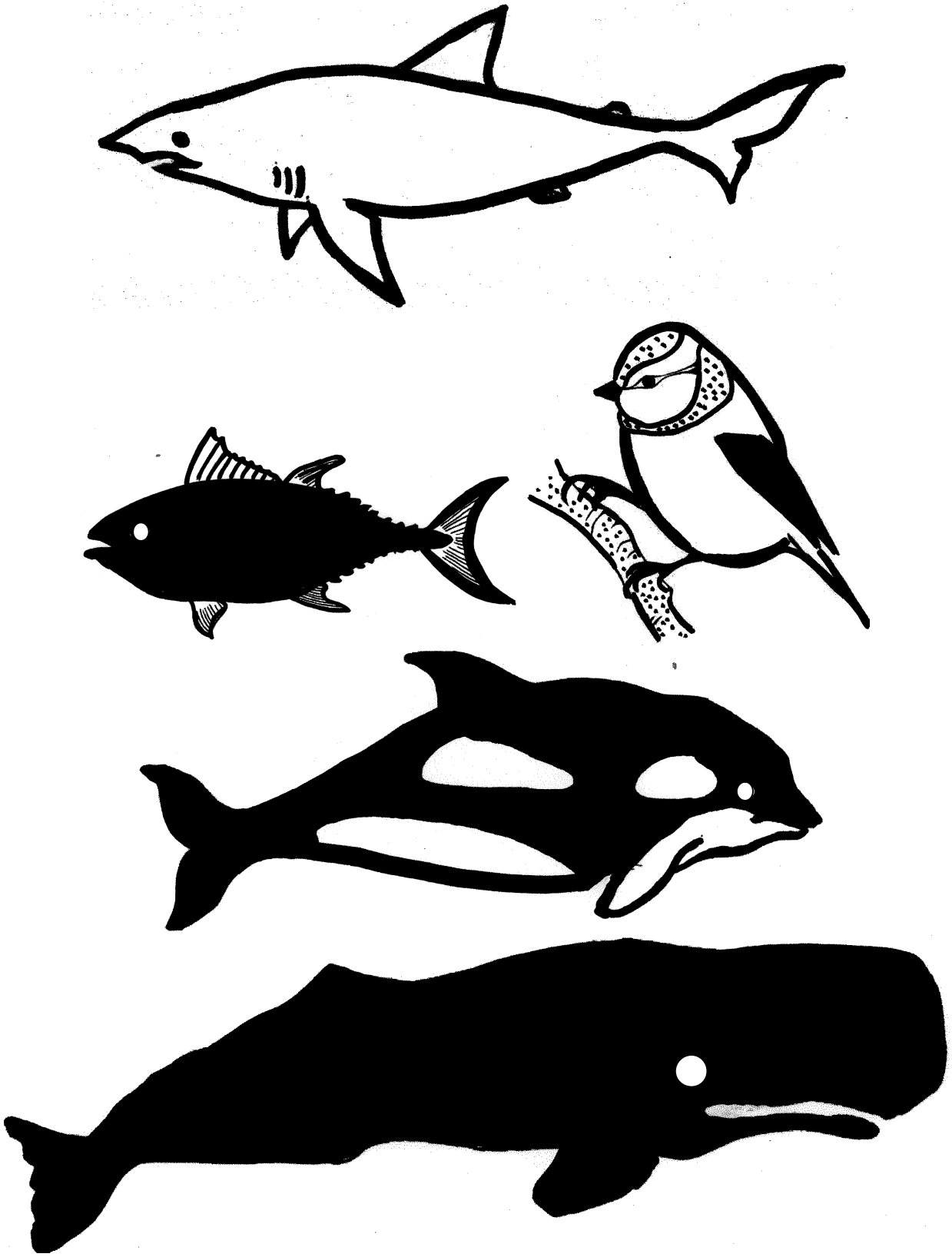

[illegible]

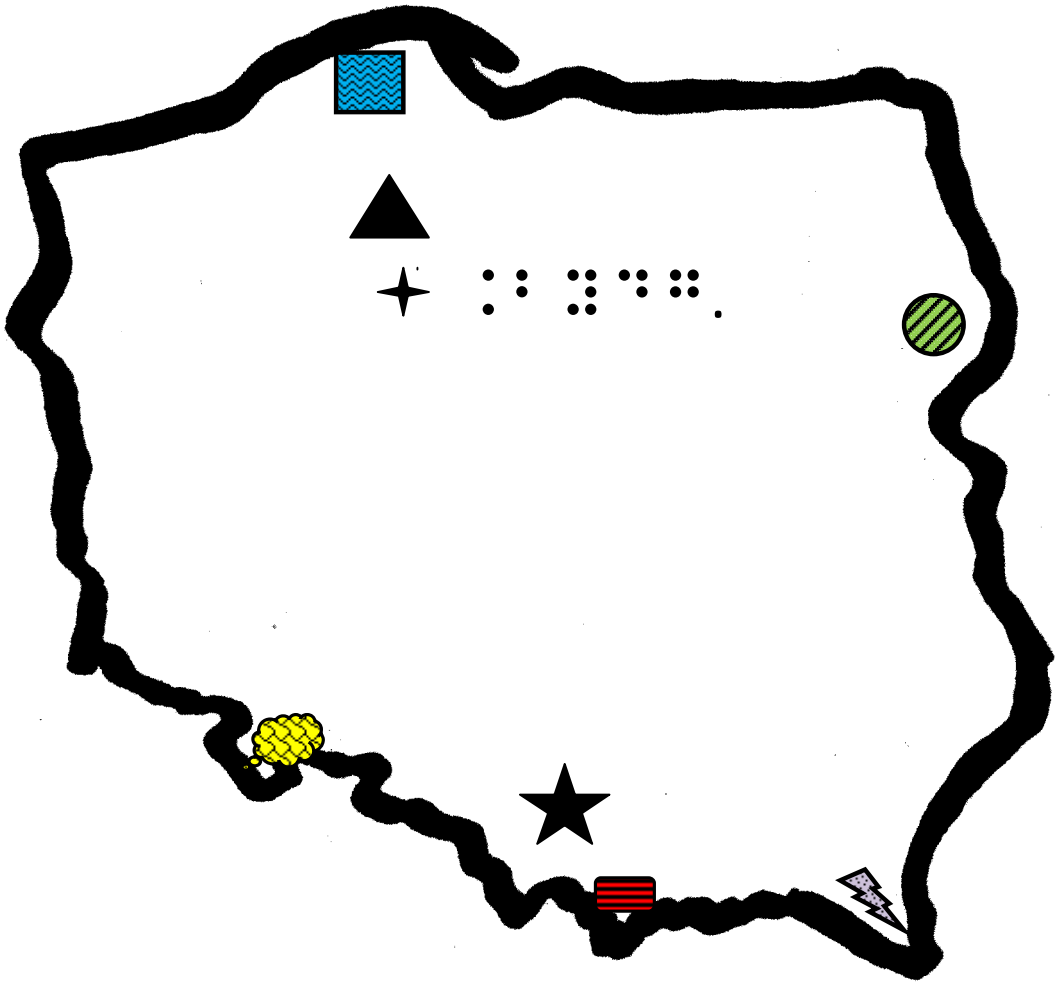

- [illegible]
- [illegible]
- [illegible]
- [illegible]
- [illegible]
- [illegible]
- [illegible]

Kształty komórek bakteryjnych

Kuleczki

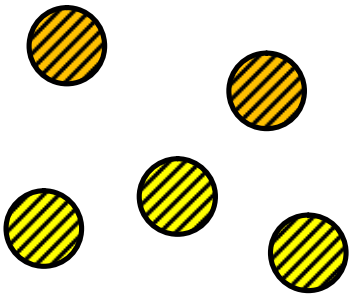

dwoinki

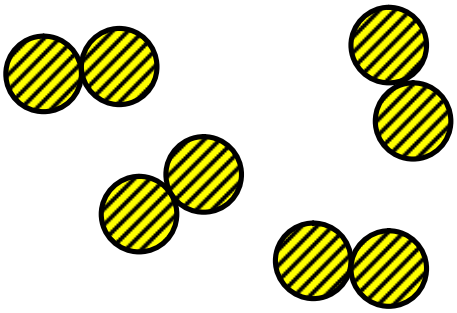

Paciorkowce

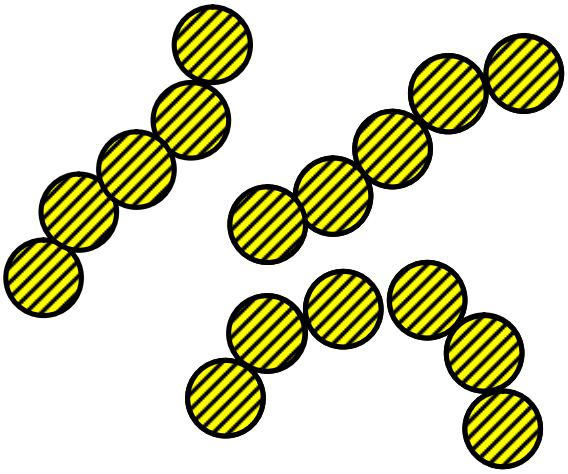

gronkowce

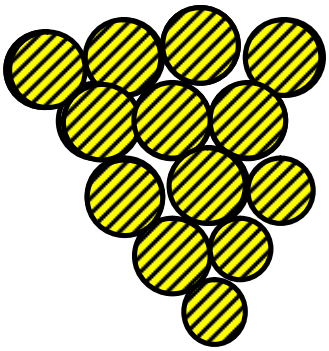

laseczki

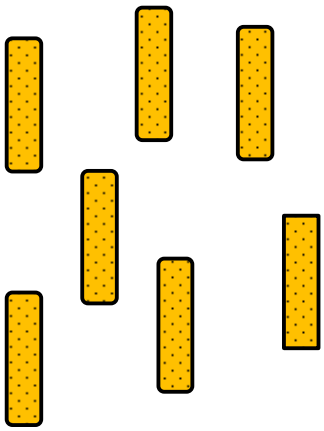

przecinkowce

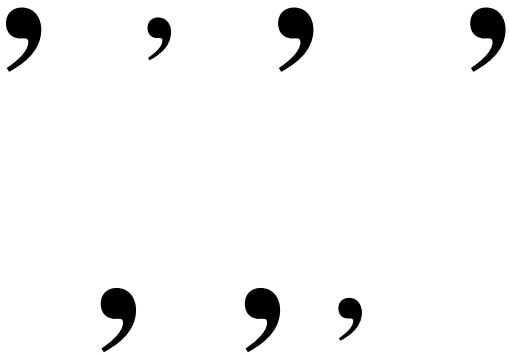

komórka zwierzęca

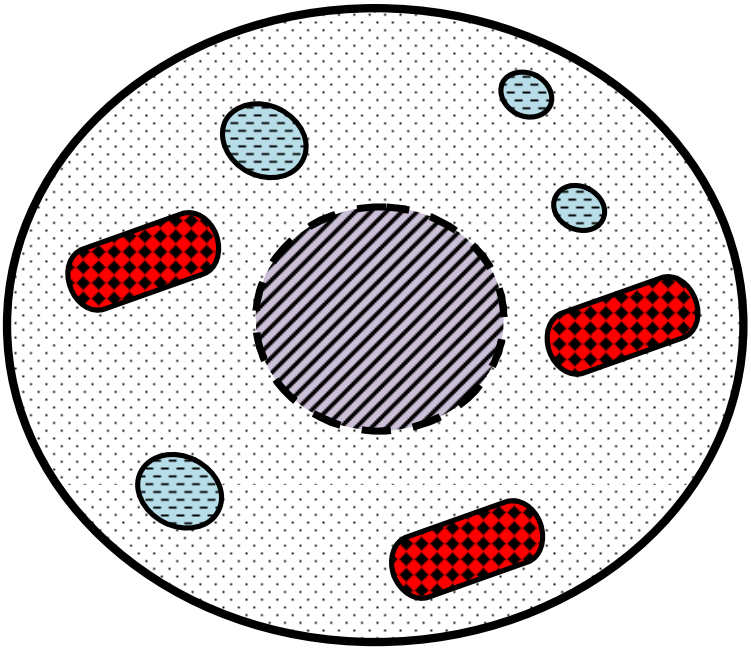

komórka roślinna

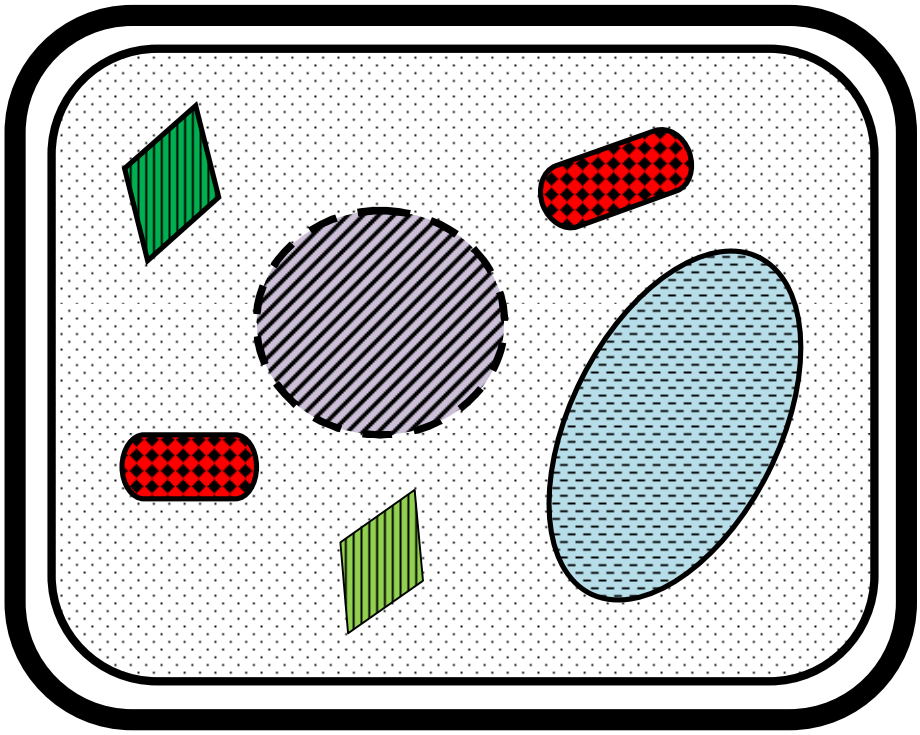

Królestwo: Rośliny
Podgromada: Okrytozalążkowe
Klasa: Jednoliścienne
Rząd: Liliowce
Rodzina: Konwaliowate
Rodzaj: Konwalia
Gatunek: ***Konwalia majowa***

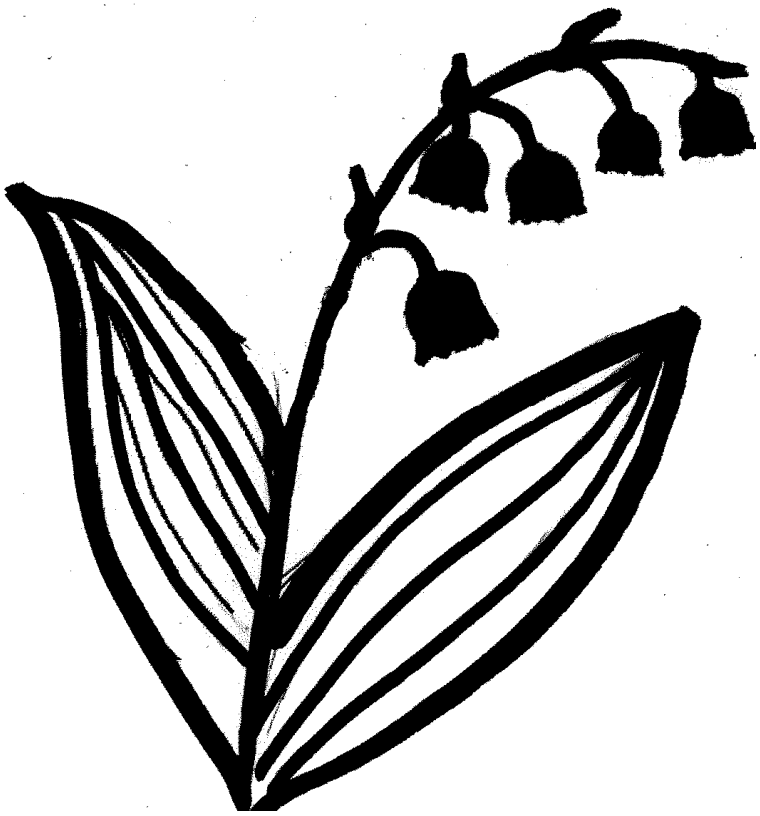

Według legendy konwalia powstała z łez Ewy wygnanej z raju. Jest narodowym kwiatem Finlandii. Stosuje się ją do leczenia chorób serca. Jest objęta częściową ochroną

Królestwo: Rośliny
Podgromada: Okrytozalążkowe
Klasa: dwuliścienne
Rząd: Makowce
Rodzina: Makowate
Rodaj: Mak
Gatunek: ***Mak polny***

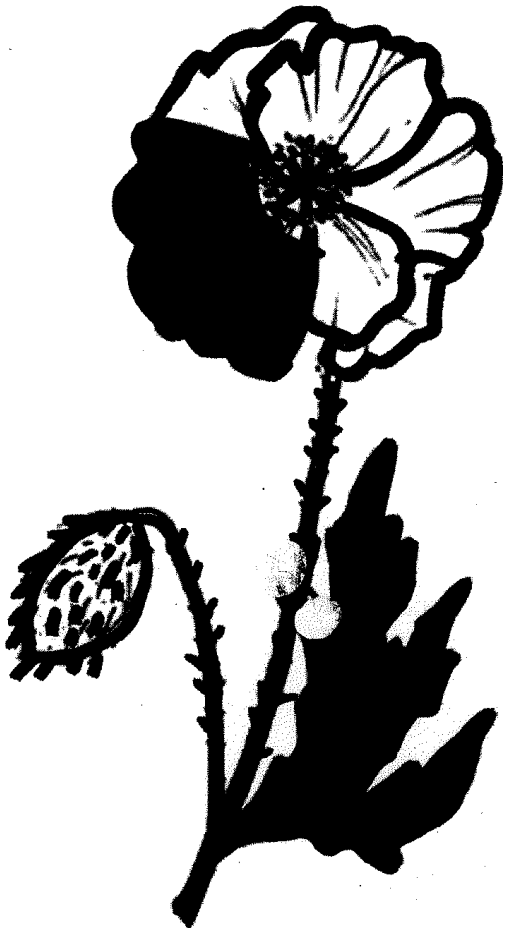

Liście pierzastodzielne, łodygi i liście owłosione. Najstarszy chwast polny, znany z epoki kamienia łupanego. Czerwone maki są symbolem krwi polskich żołnierzy poległych w bitwie pod Monte Cassino.

Szarotka alpejska

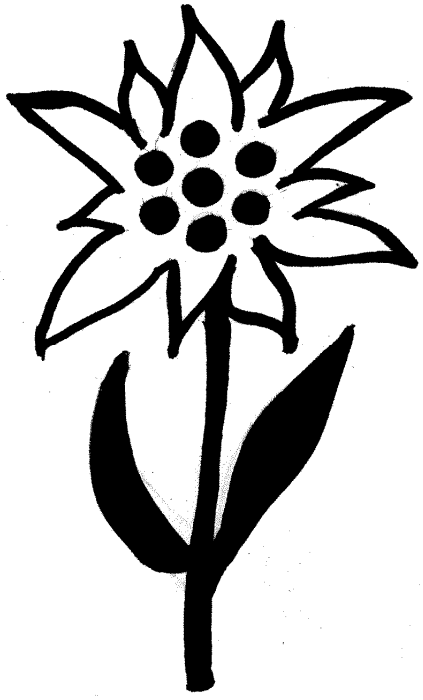

Występowanie szarotki w Polsce

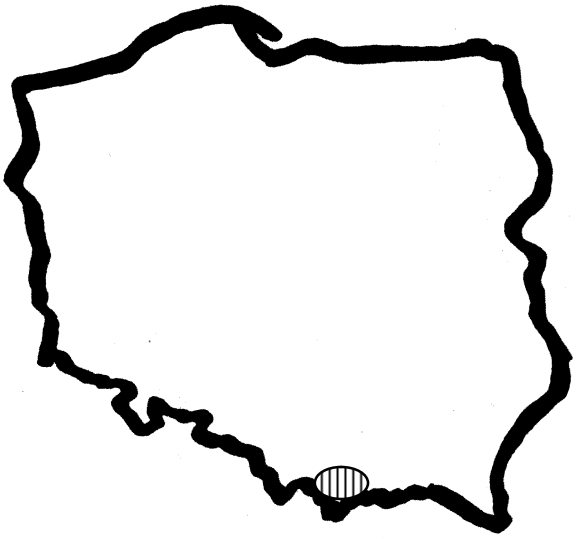

– w Tatrach

W Polsce pod ochroną.
Nazywana przez górali: kocie łapki. Kwiat narodowy Szwajcarii.

Kształty blaszek liściowych i unerwienie (cz.1):

1.

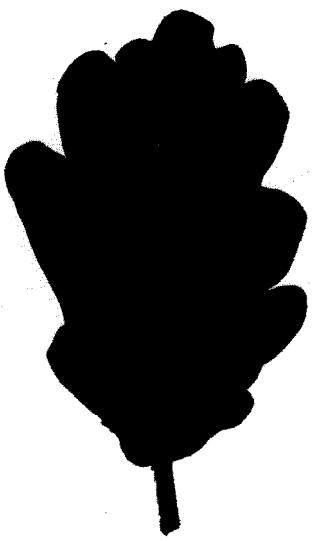

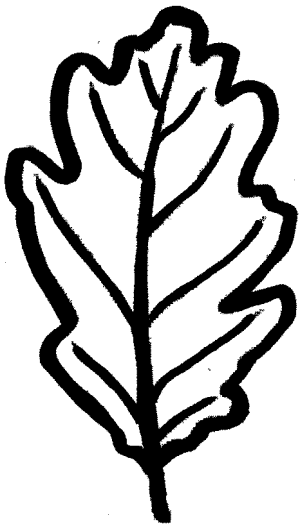

Dąb bezszypułkowy

2.

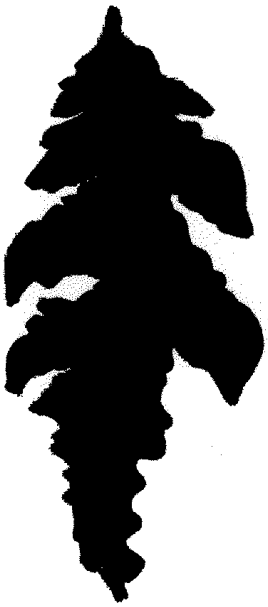

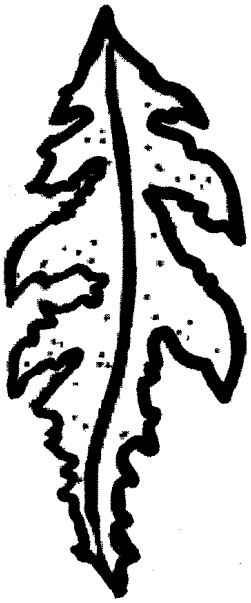

Mniszek lekarski

Kształty blaszek liściowych i unerwienie (cz.1):

1.

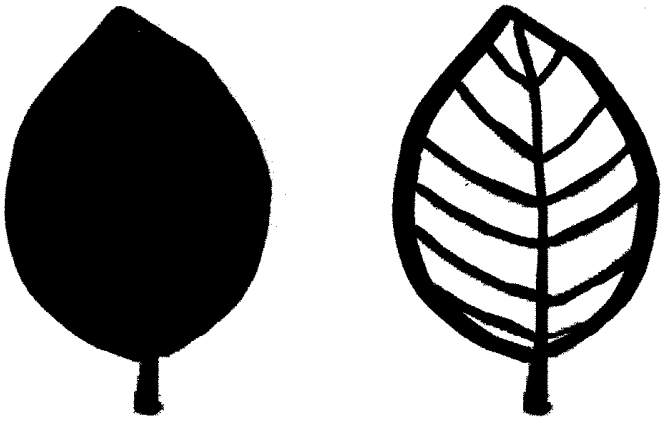

Buk pospolity

2.

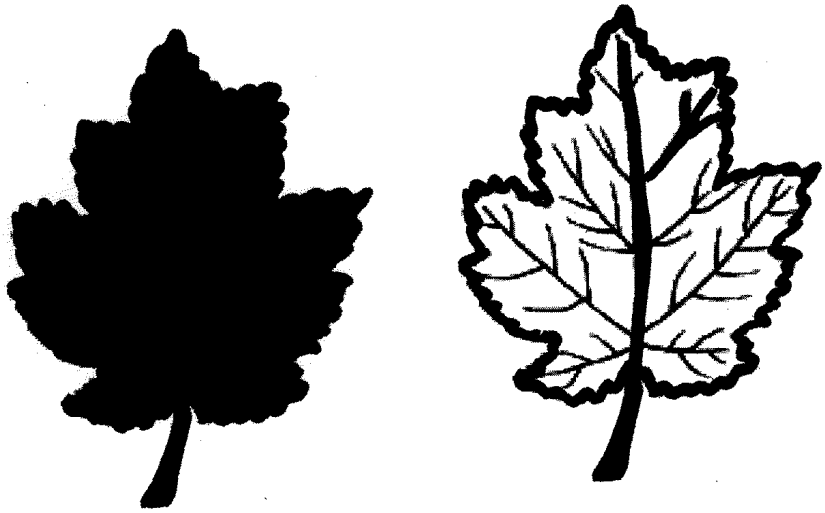

Porzeczka

3.

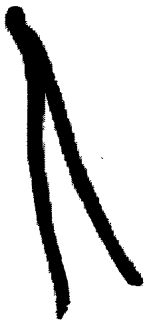

Sosna zwyczajna

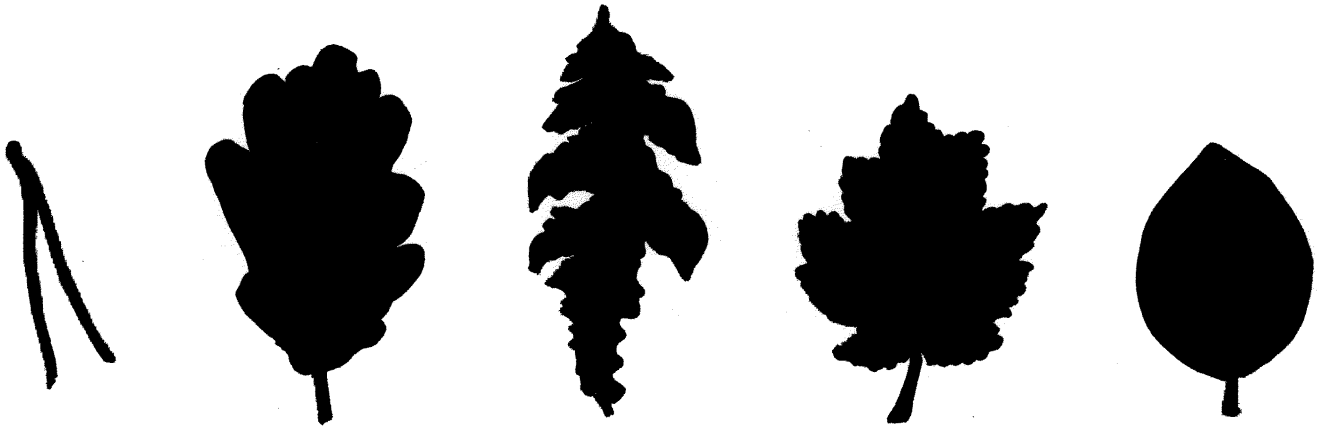

Rozpoznaj na podstawie kształtu blaszek i unerwienia gatunki roślin, z których pochodzą liście.
Dobierz parami liście należące do tego samego gatunku.

1 **2** **3** **4** **5**

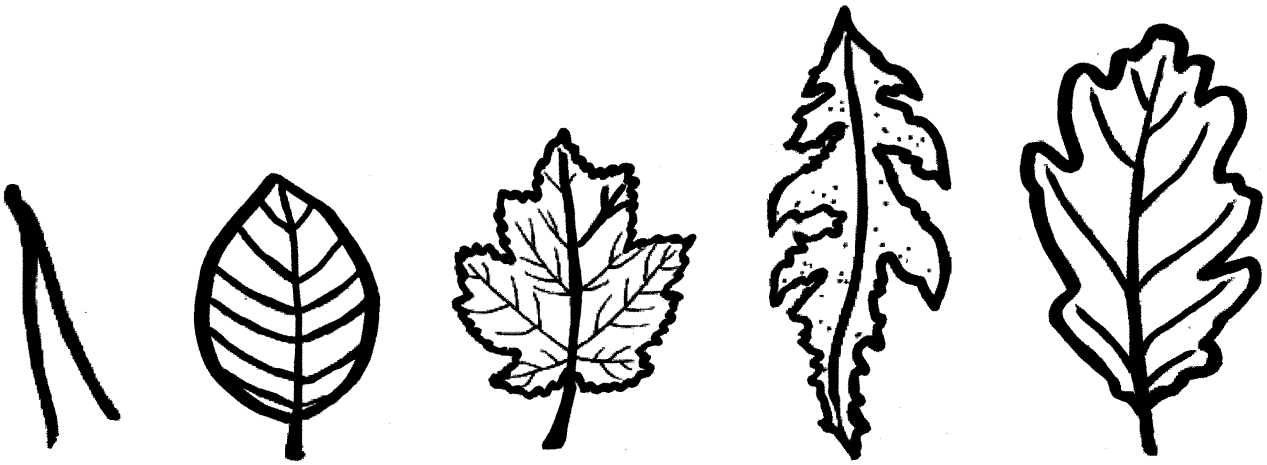

A **B** **C** **D** **E**

Budowa rośliny okrytonasiennej.

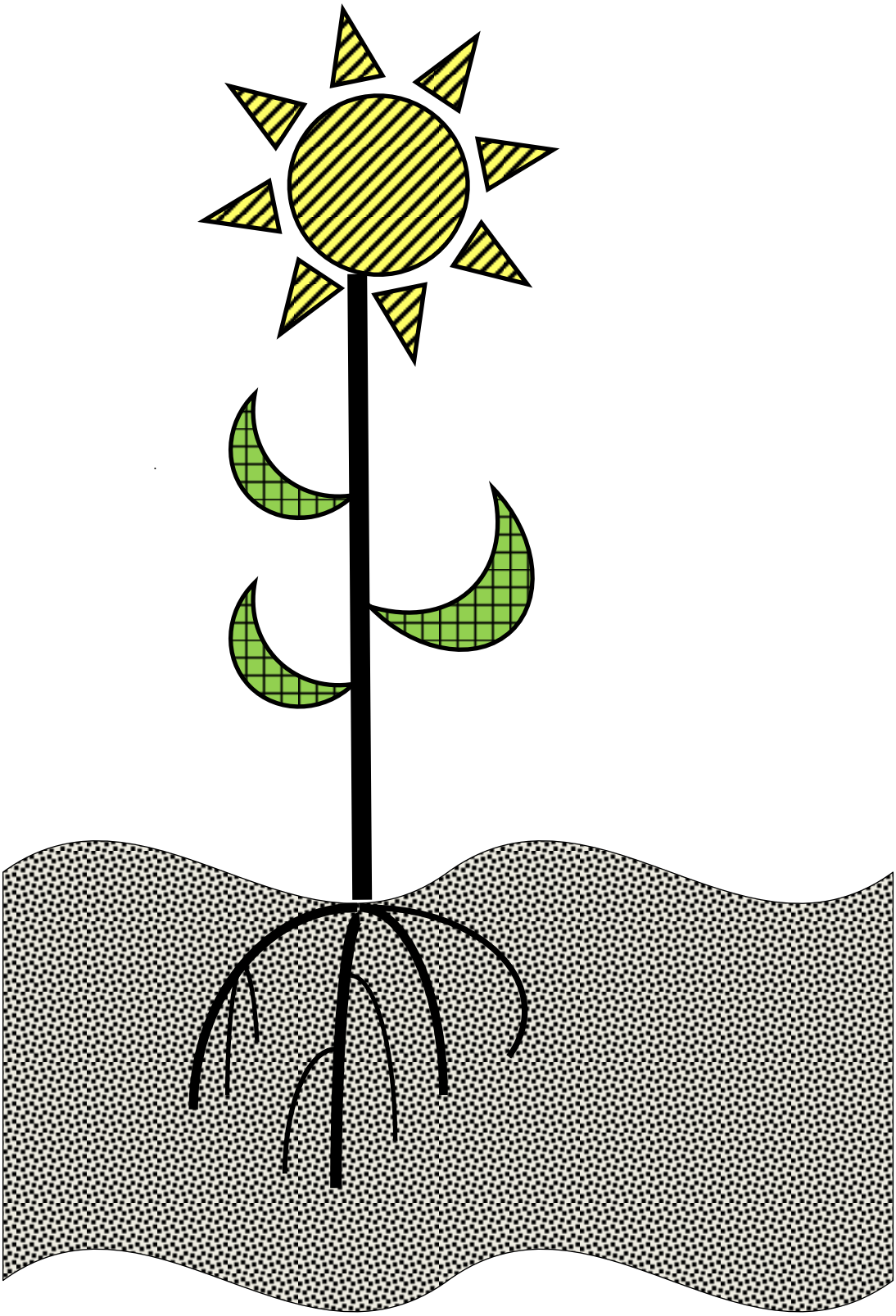

Wskaż i nazwij organy nadziemne i podziemne rośliny.

Budowa rośliny okrytonasiennej.

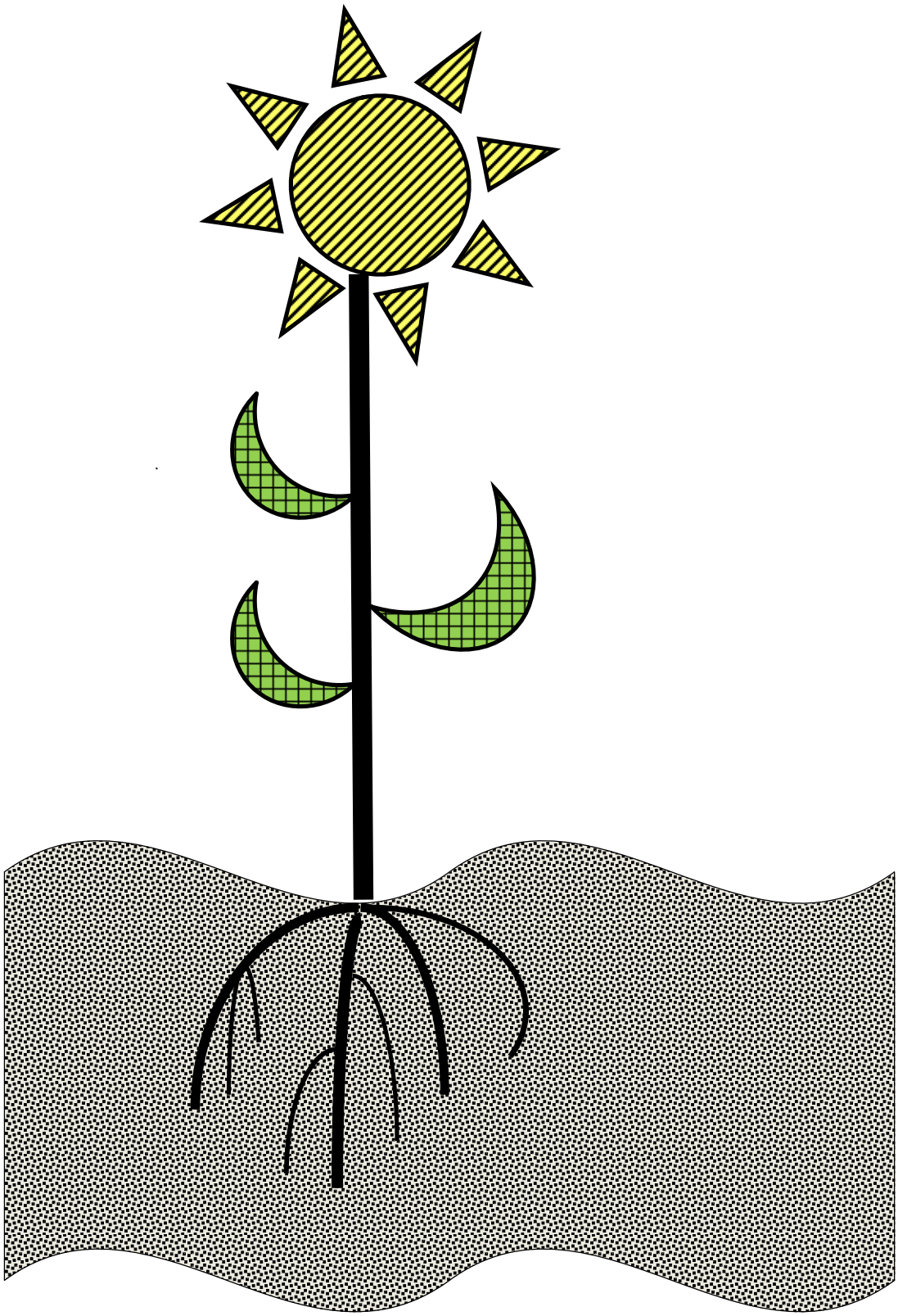

Wskaż i nazwij organy nadziemne i podziemne rośliny.

Budowa ryby

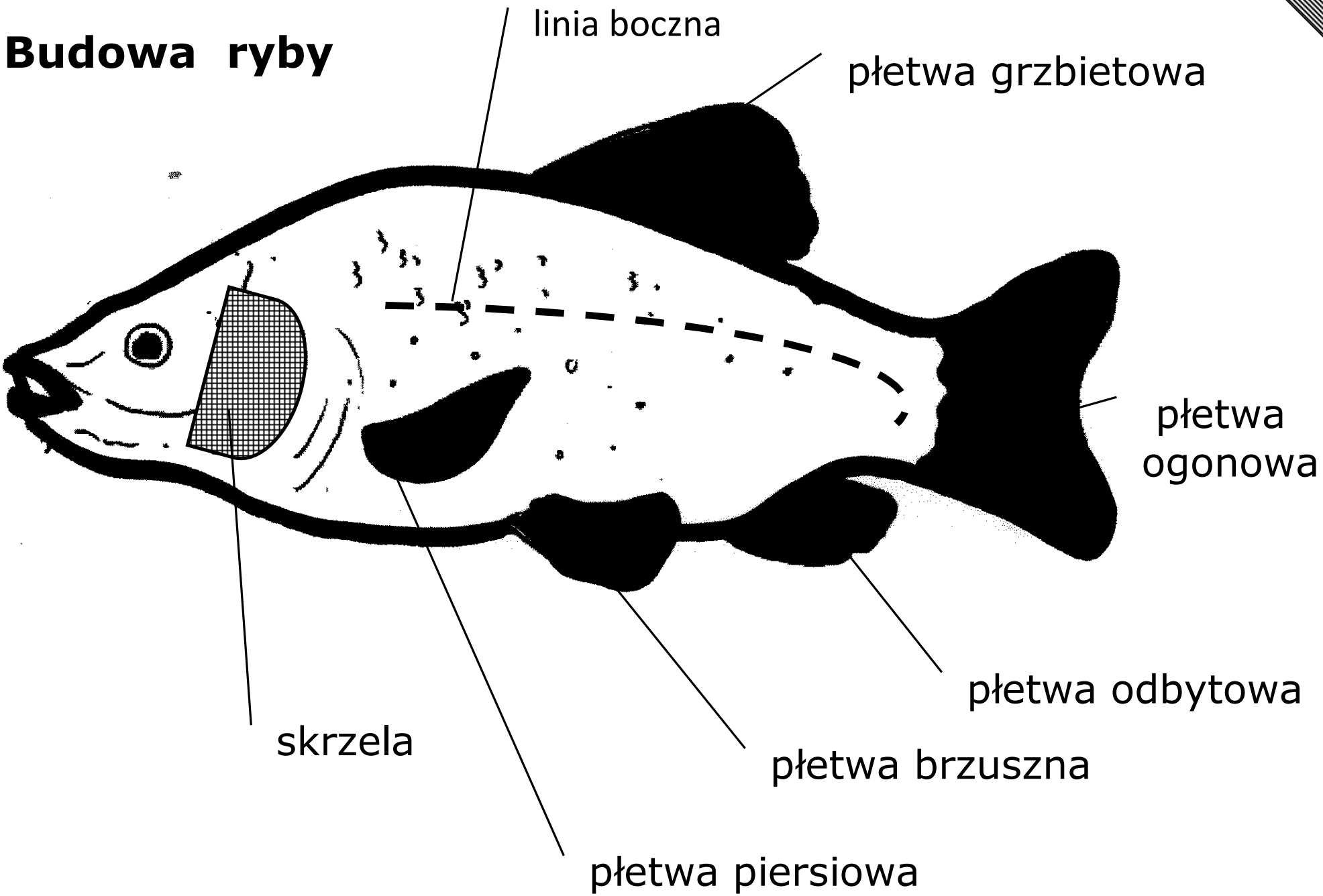
linia boczna
płetwa grzbietowa
płetwa ogonowa
płetwa odbytowa
płetwa brzuszna
płetwa piersiowa
skrzela

Ryby słodkowodne w Polsce

Szczupak

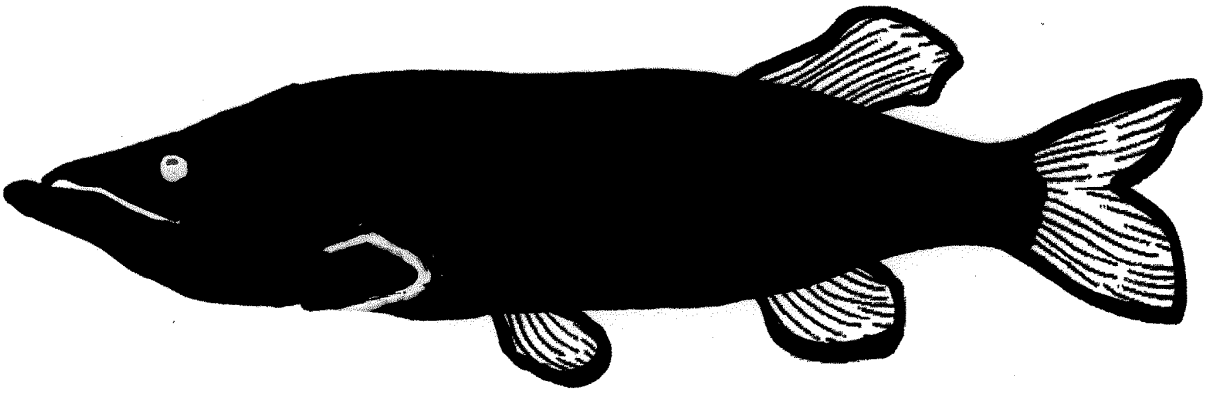

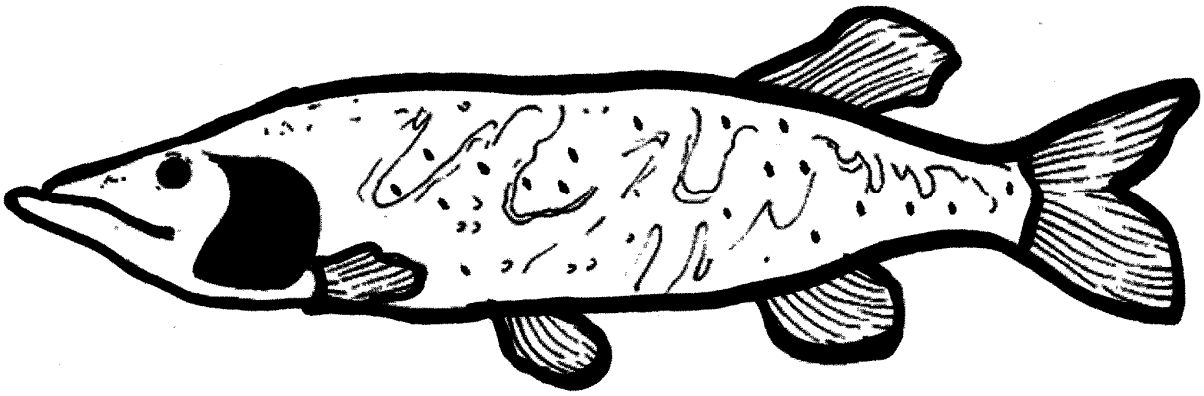

Lin

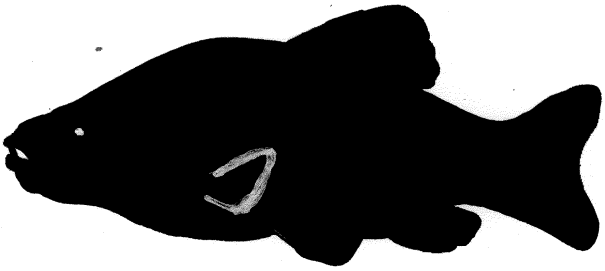

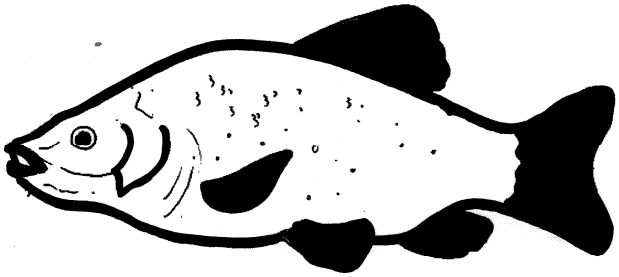

Ryby morskie

Tuńczyk

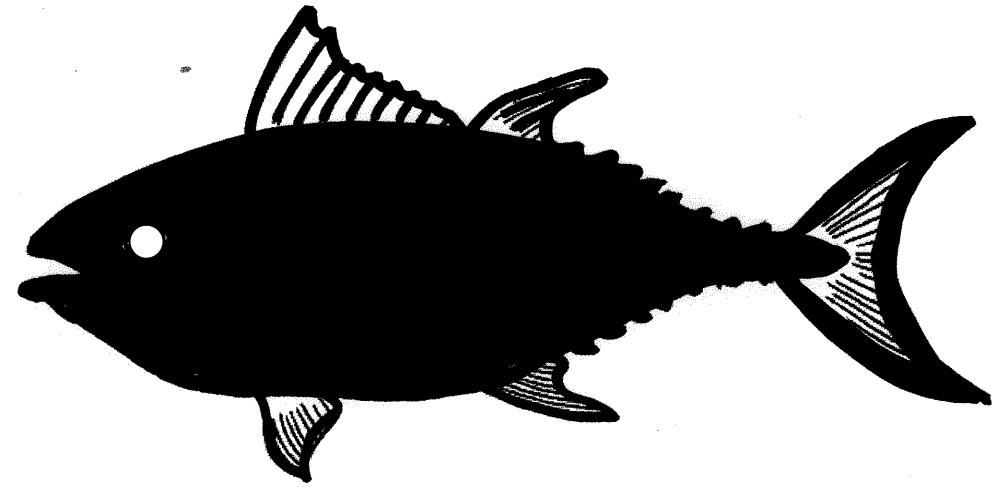

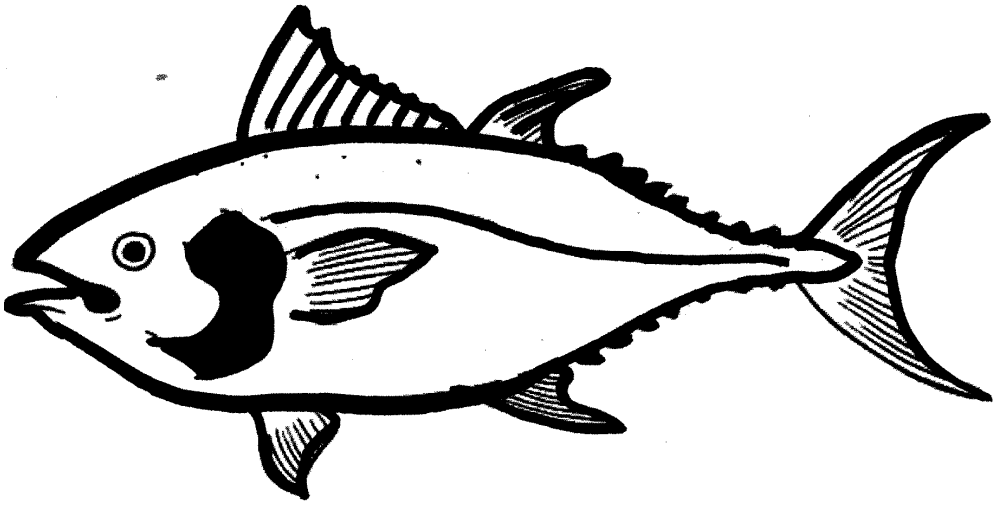

Sardynka

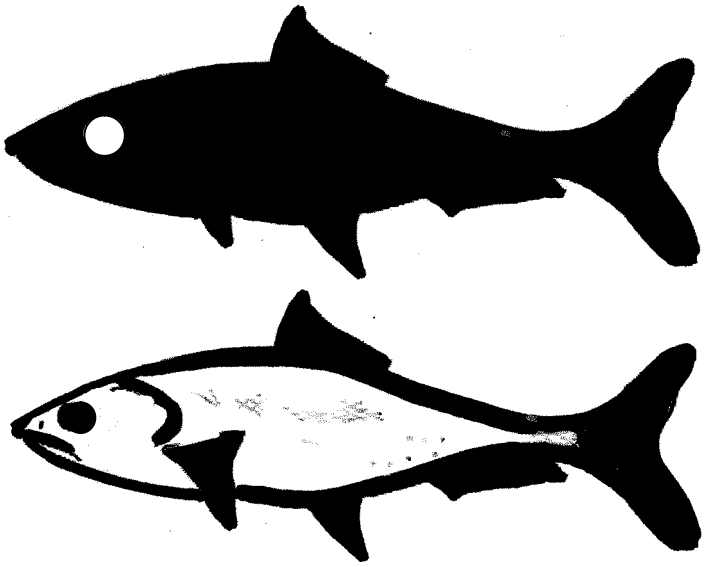

Rekin – ryba chrzęstnoszkieletowa, morska, drapieżna

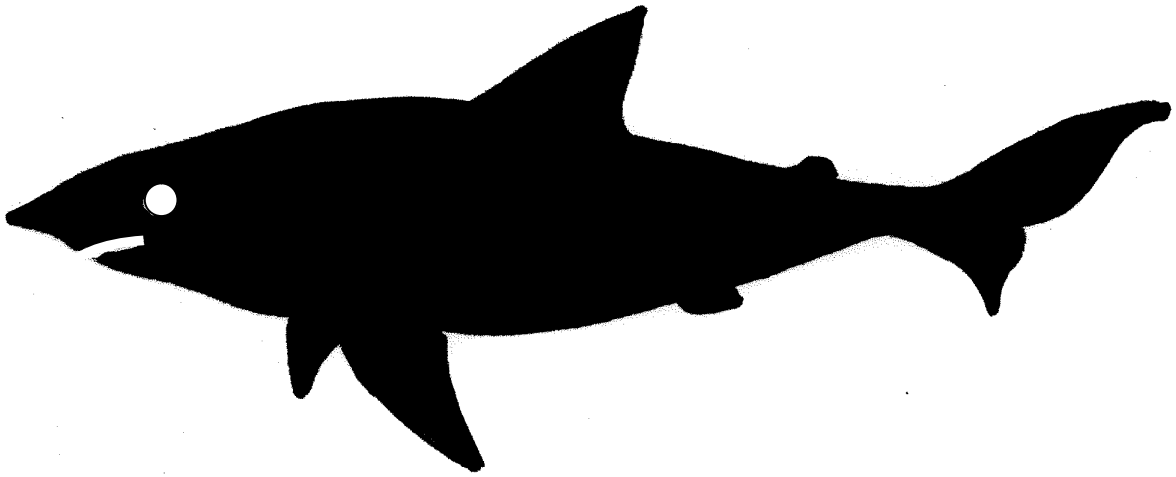

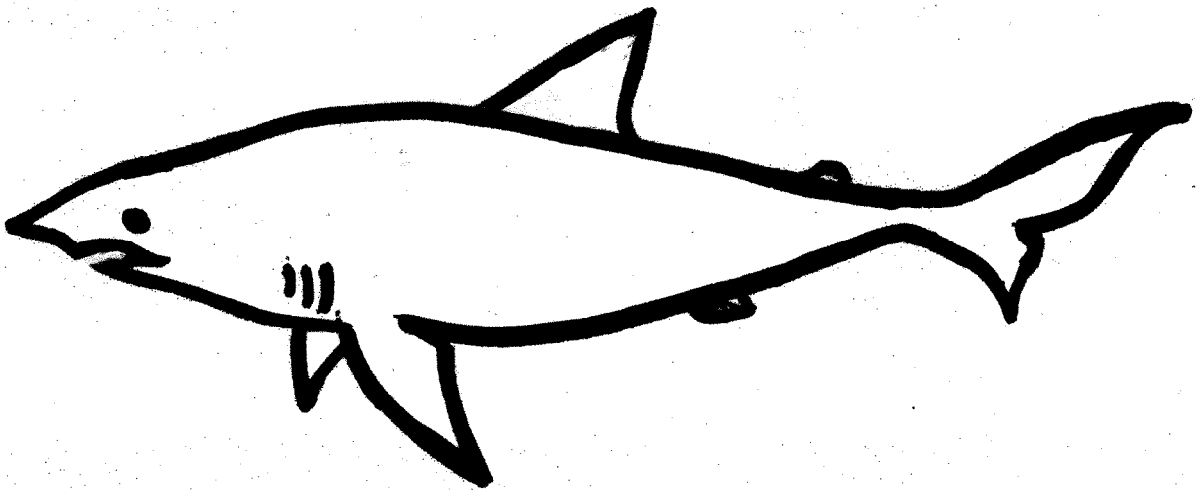

Kaszalot – największy ssak na świecie

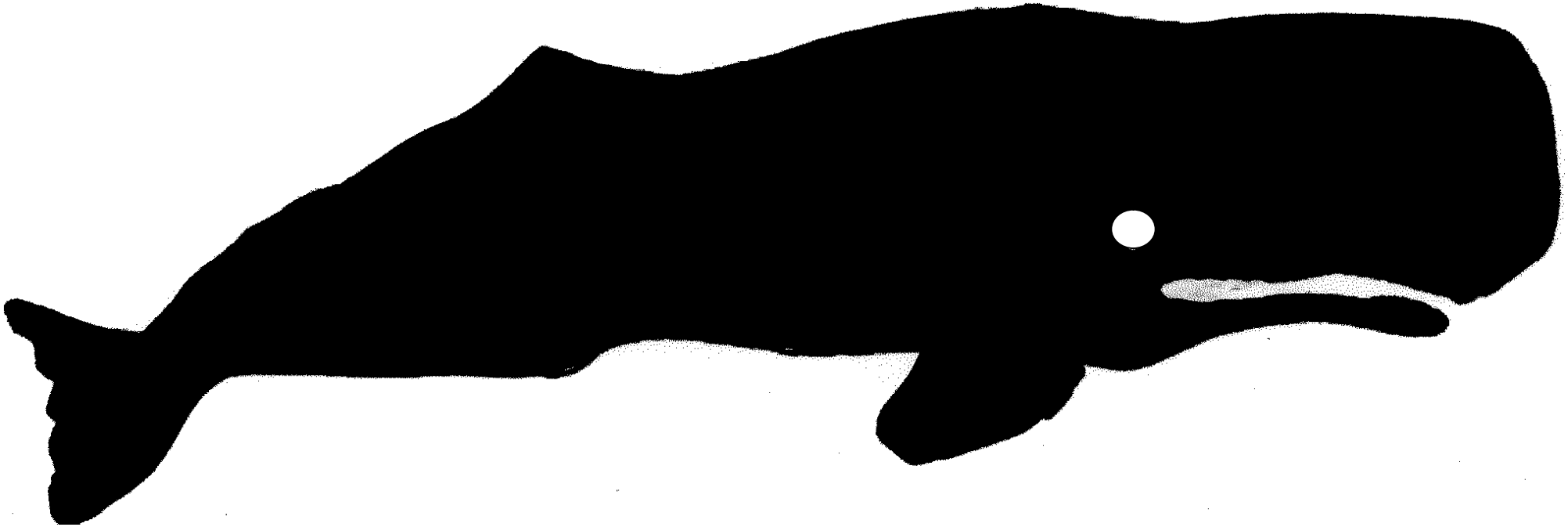

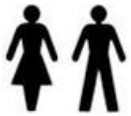

Orki

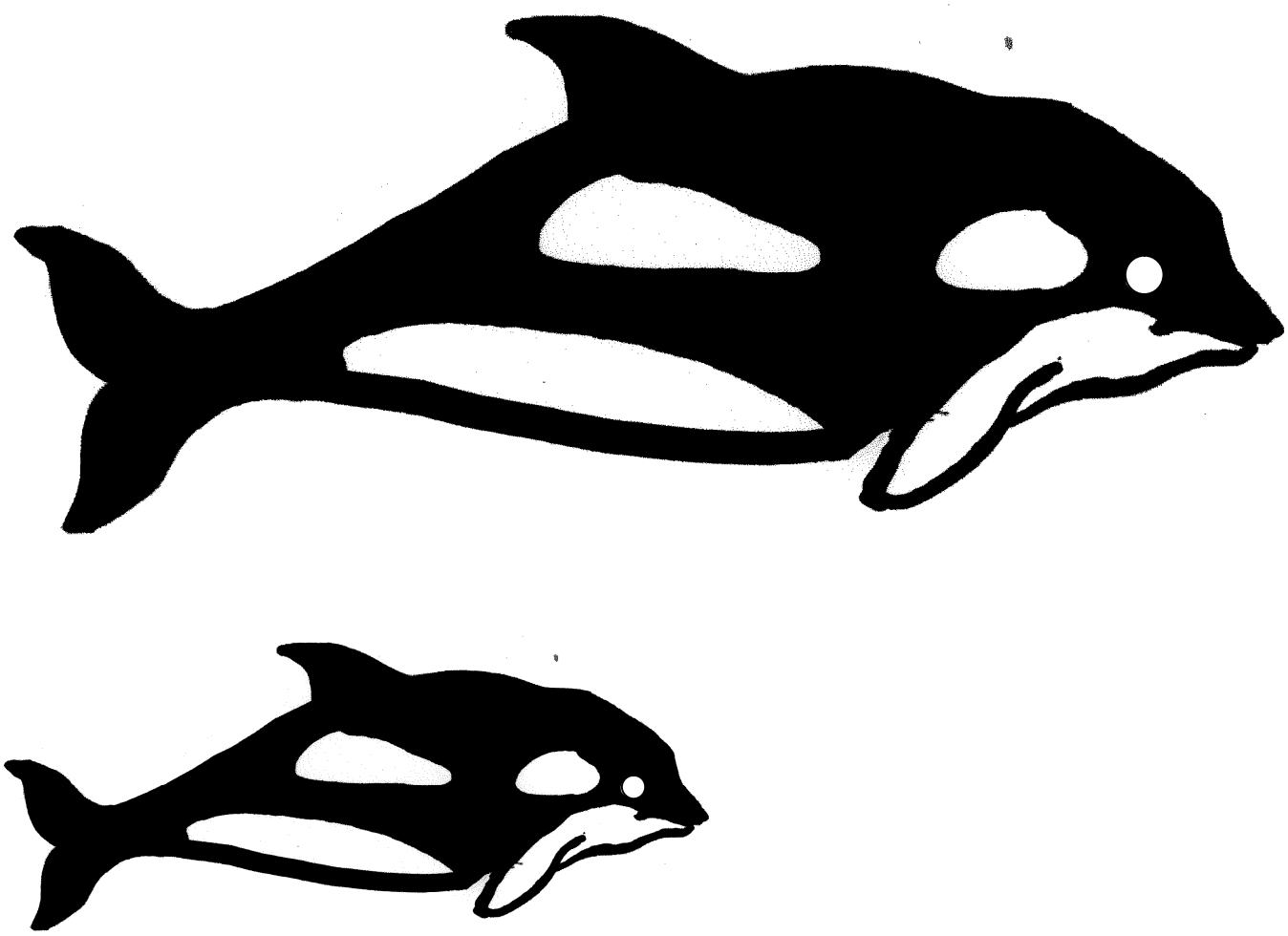

Największe **ssaki** z rodziny **delfinowatych.** Żyją w grupach 5-50 osobników, przewodzi najstarsza samica.

Orki mają 7 m długości, ciąża trwa rok, noworodek ma 2 m długości i może ważyć nawet tonę. Orki żyją 50 do 90 lat. Poruszają się z prędkością 60 km na godzinę.

Narwal

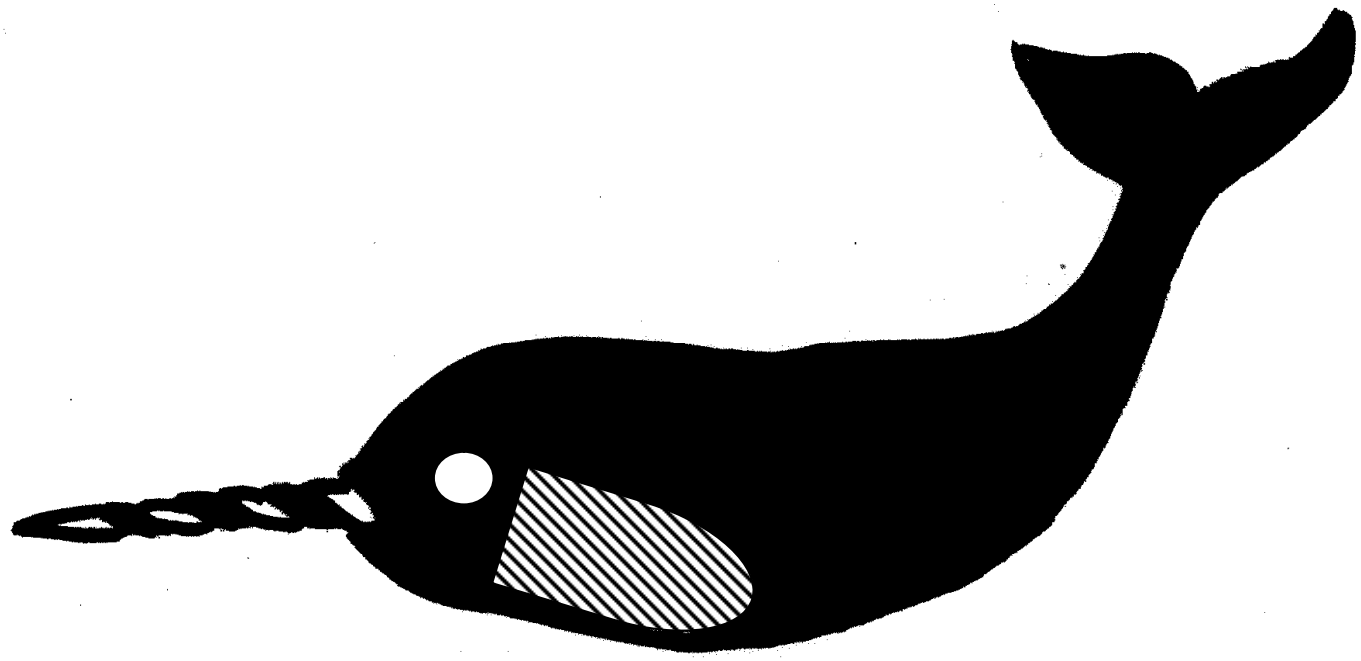

Żyje w wodach strefy arktycznej. Jest ssakiem, należy do waleni. Jego cechą charakterystyczną jest pojedynczy, spiralnie skręcony cios wyrastający z górnej szczęki. Może dorastać on nawet do 3 m długości. Jego funkcją jest rozbijanie pokrywy lodowej w celu zaczerpnięcia powietrza oraz odbieranie wielu informacji o zmieniającym się otoczeniu (jest dobrze unerwiony).

Budowa jaja

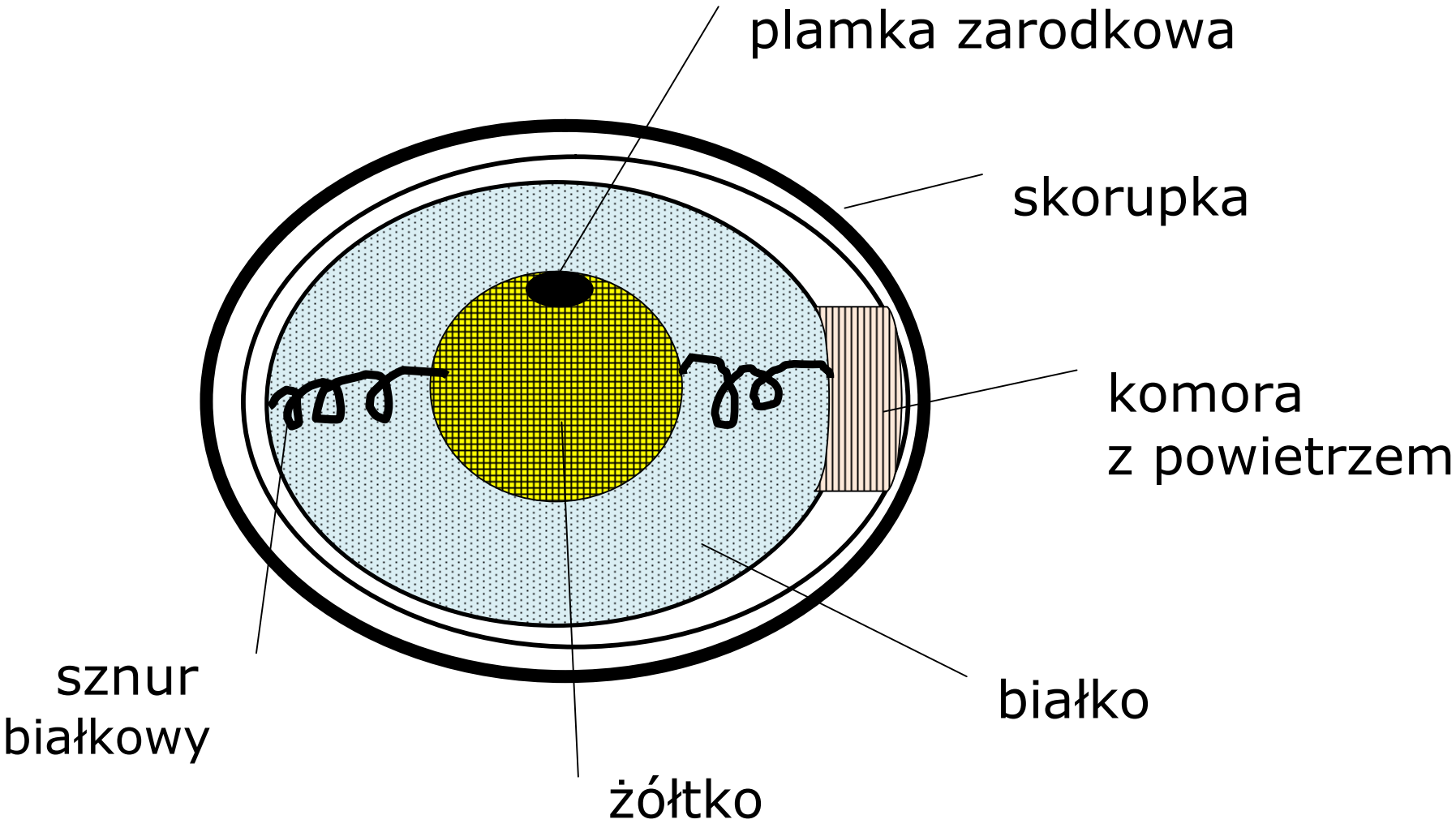

Z plamki zarodkowej rozwinie się całe ciało młodego ptaka

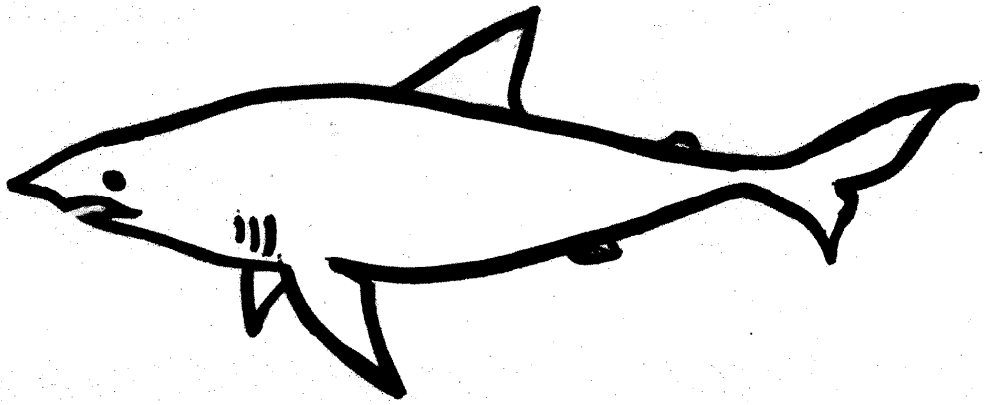

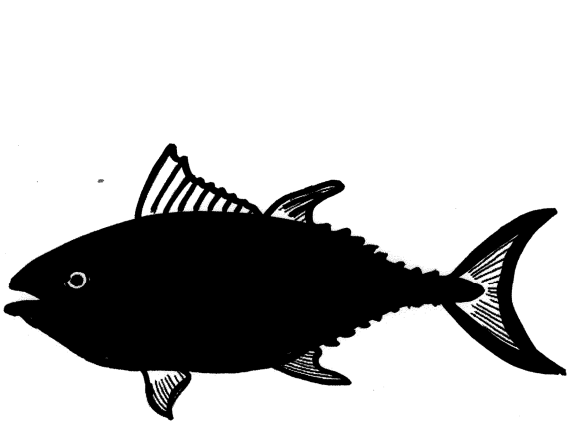

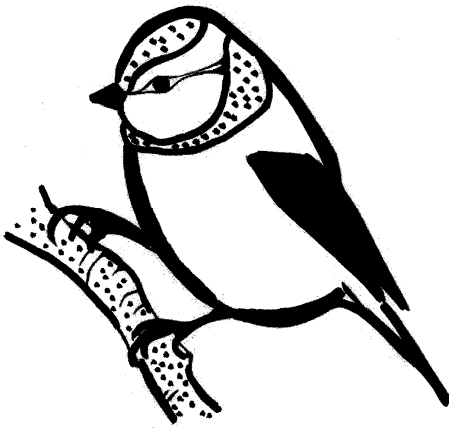

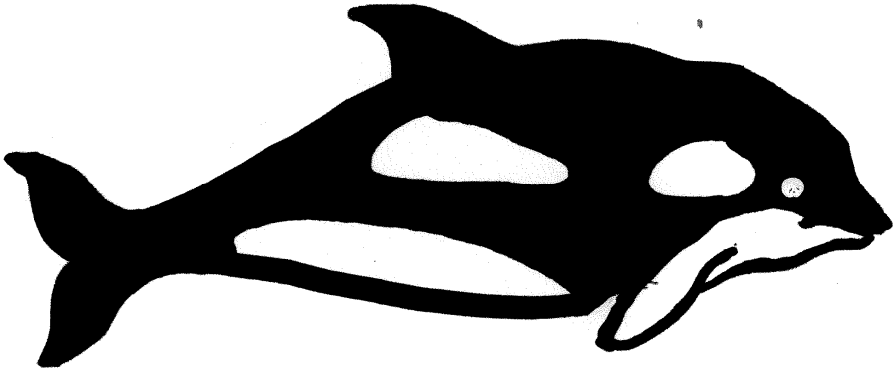

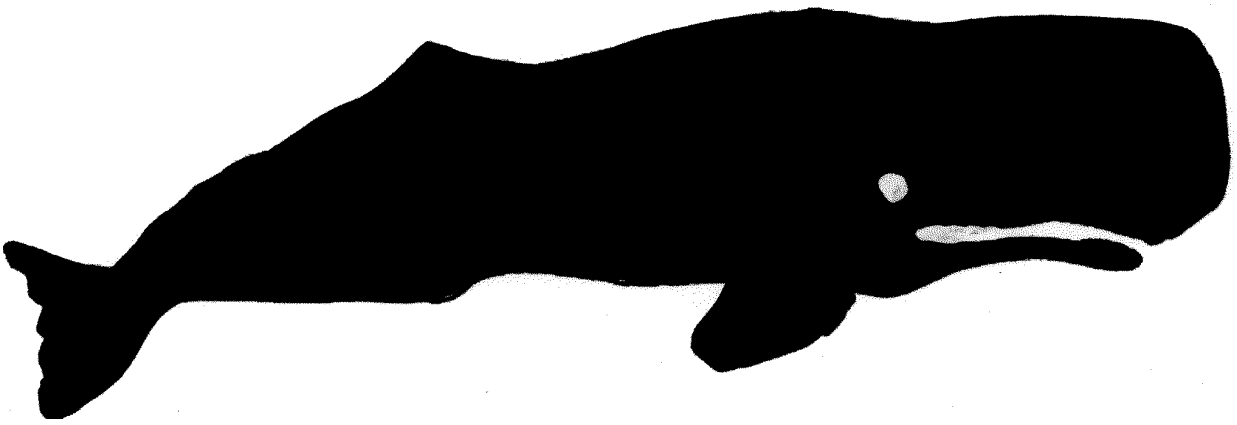

Rozpoznaj gatunki zwierząt. Podaj do jakich grup systematycznych należą.

Parki Narodowe w Polsce

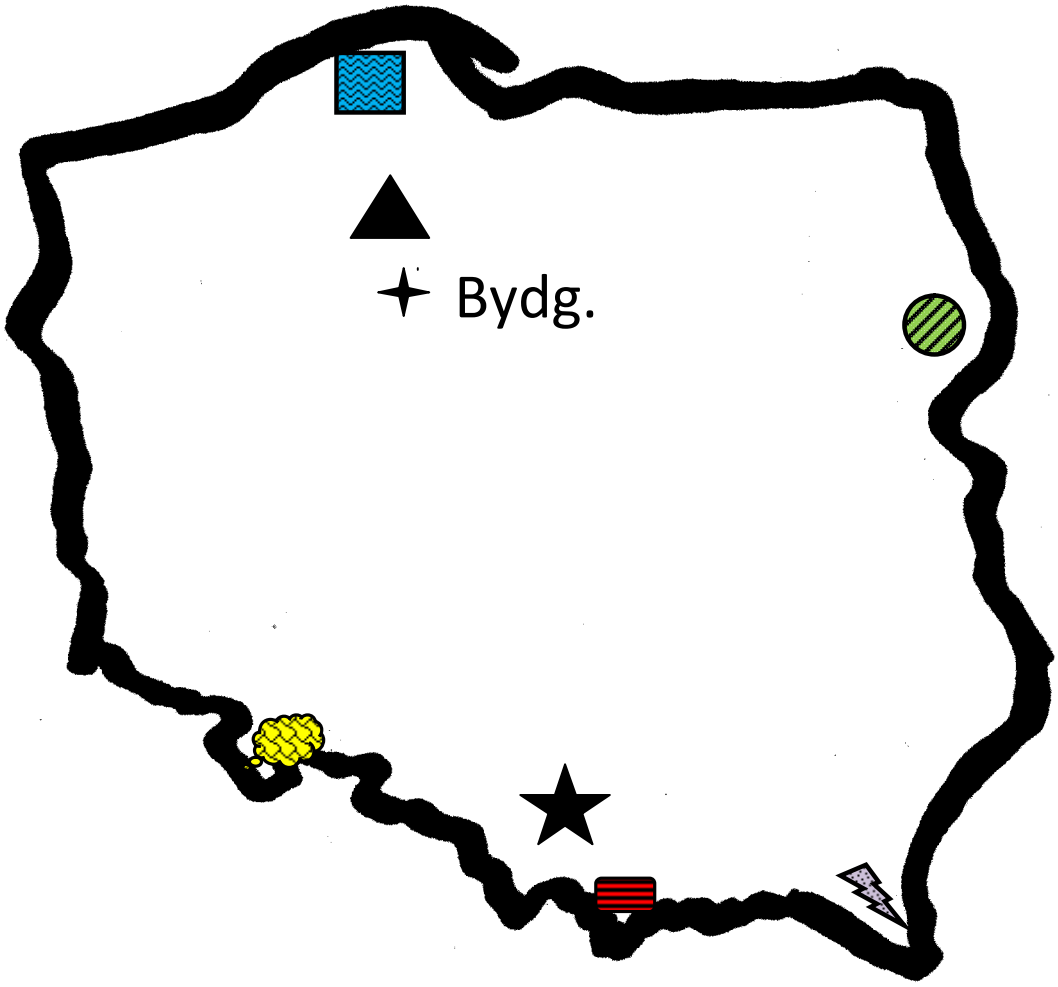

- Park Narodowy Bory Tucholskie
- Słowiński Park Narodowy
- Białowieski Park Narodowy
- Tatrzański Park Narodowy
- Bieszczadzki Park Narodowy
- Babiogórski Park Narodowy
- Karkonoski park Narodowy

Chemia

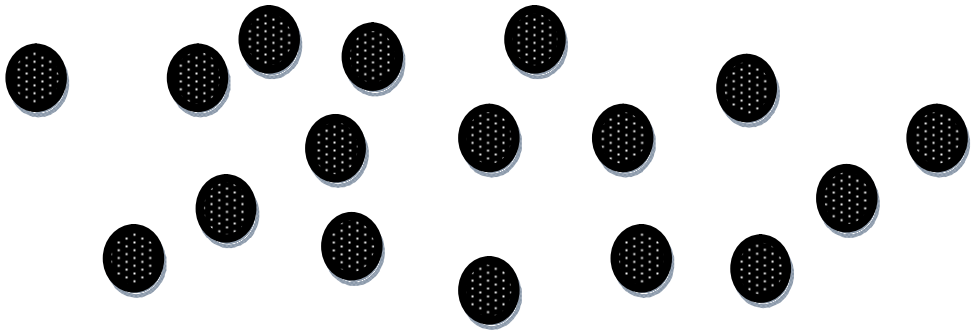

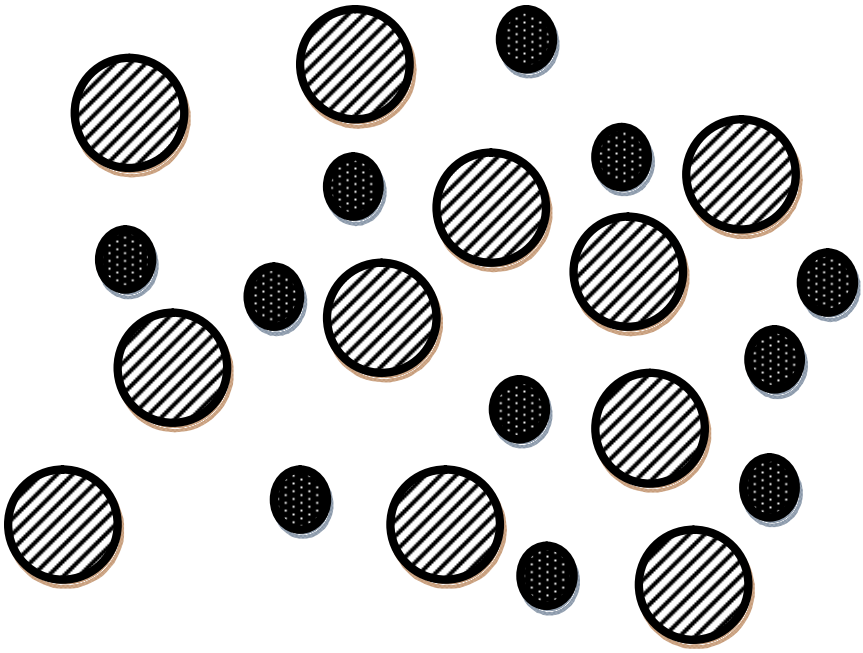

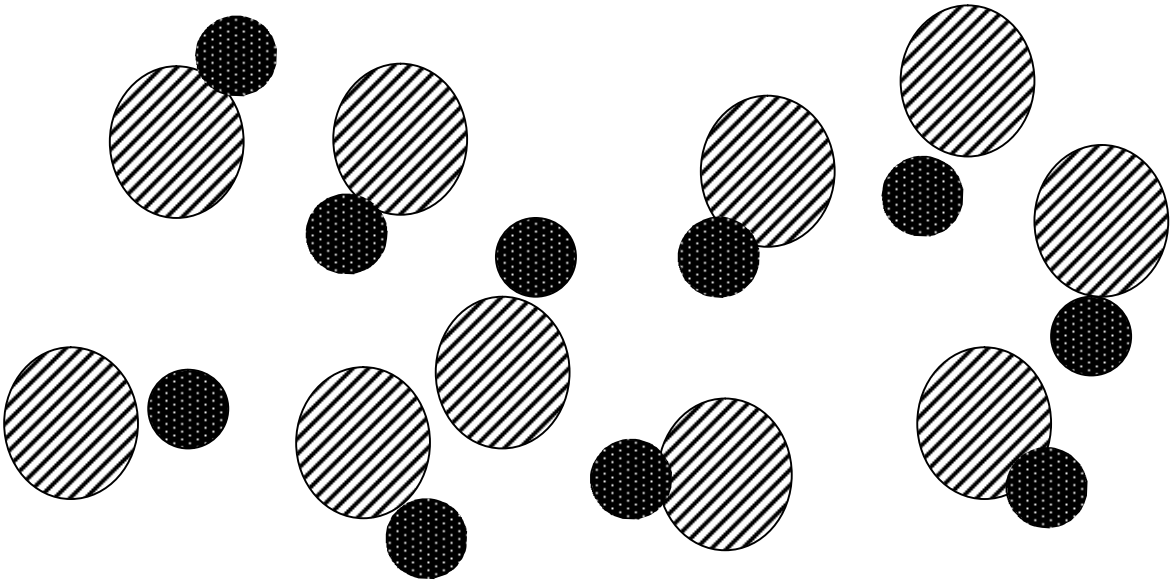

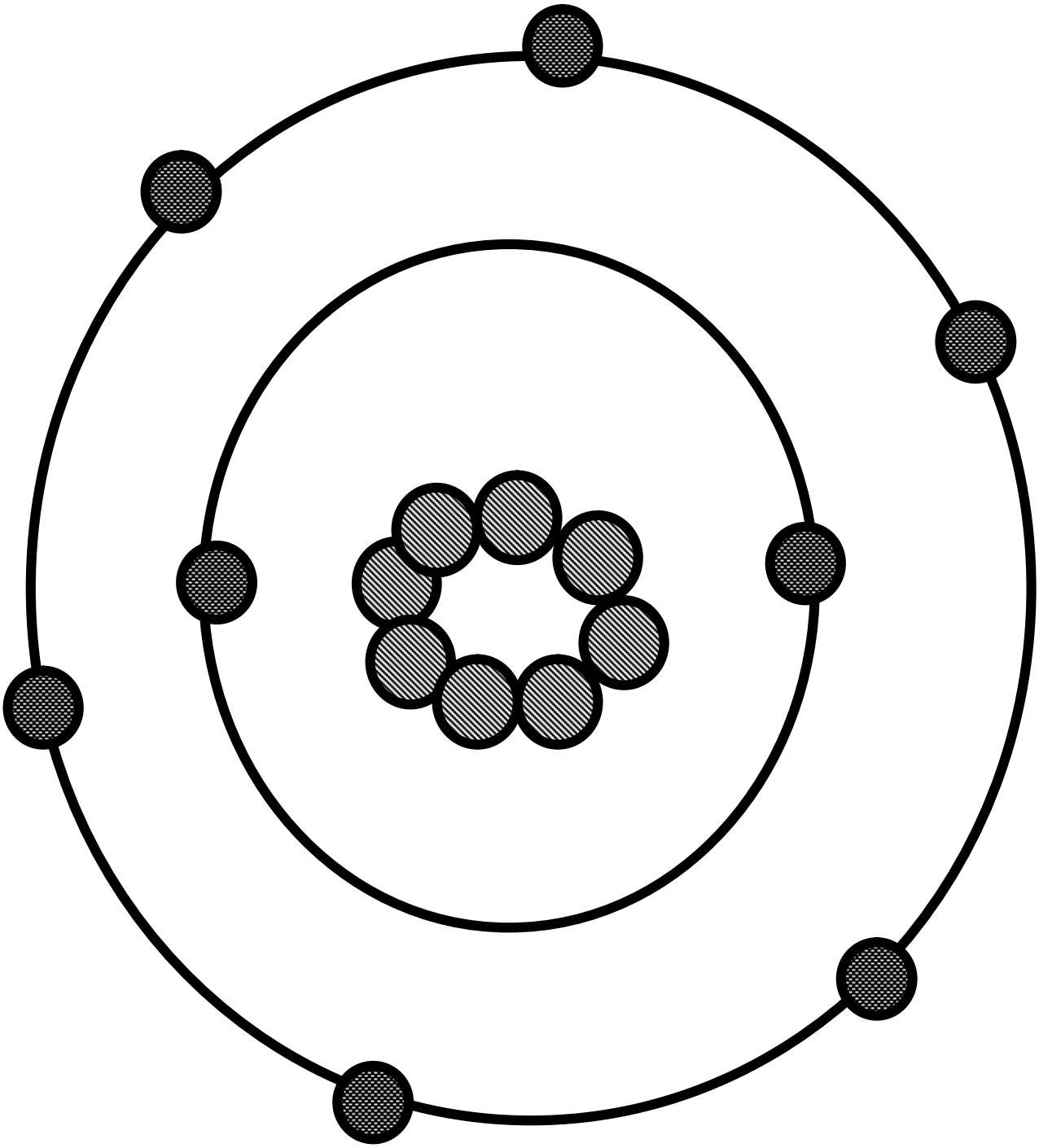

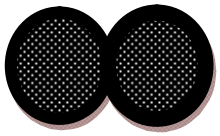

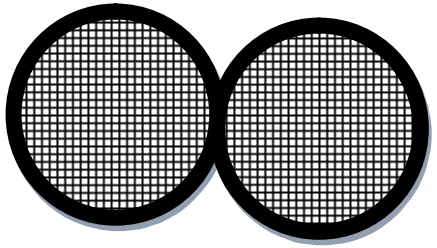

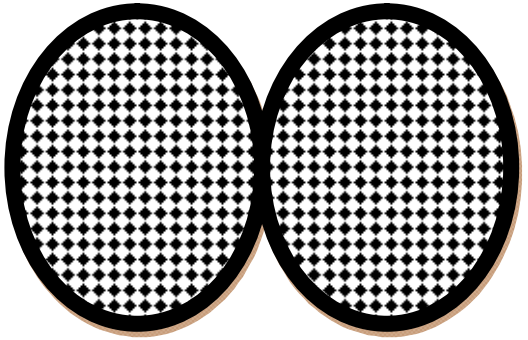

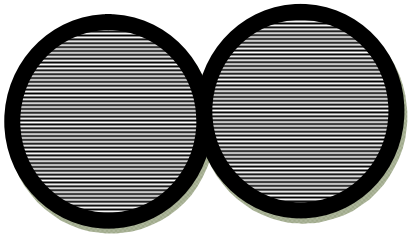

[illegible]

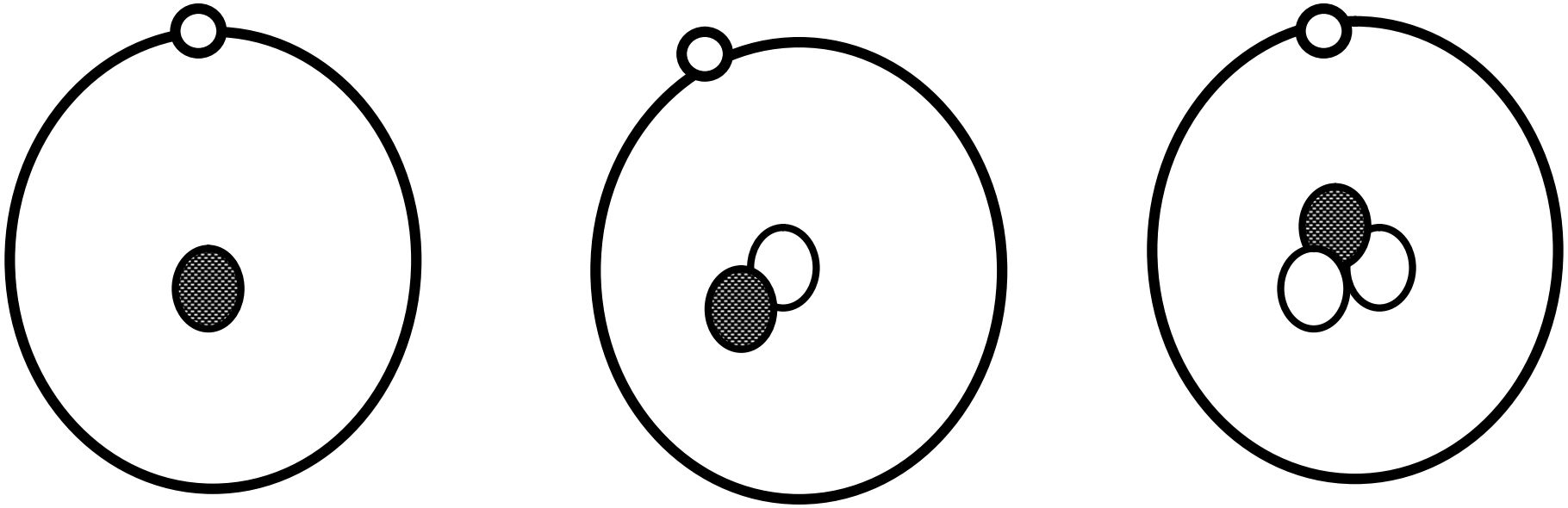

[illegible] [illegible] [illegible]

⠁⠝⠕⠞⠓⠑⠗ ⠍⠁⠞⠑⠗⠊⠁⠇

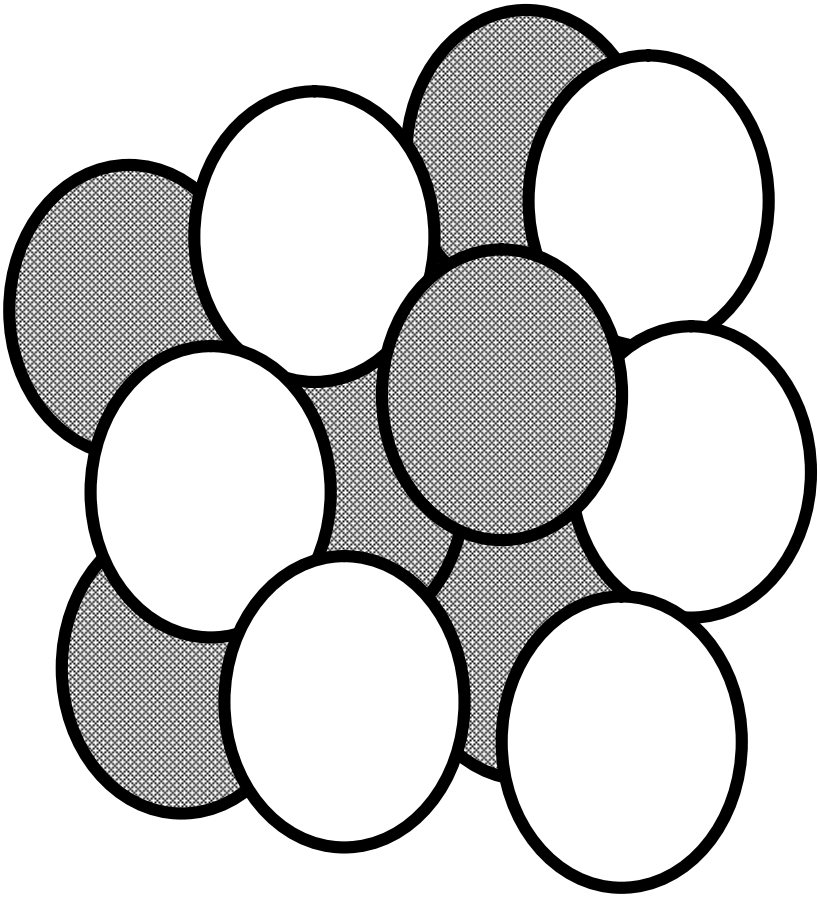

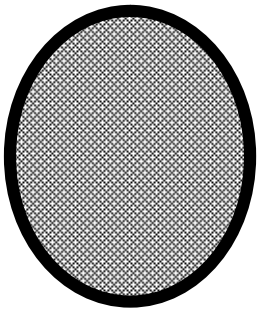

⠓⠑⠁⠗⠞⠎

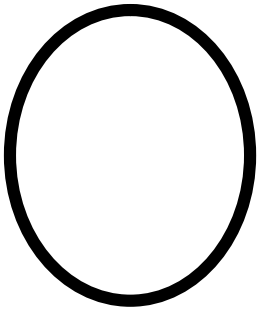

⠎⠞⠕⠍⠁⠉⠓⠎

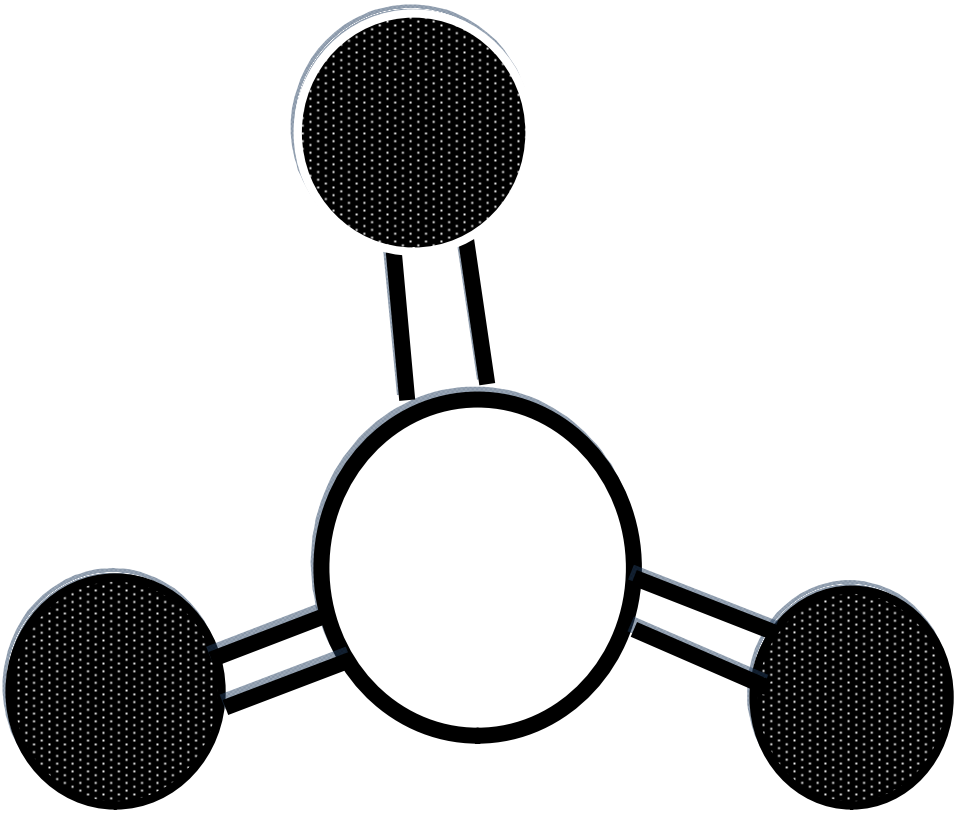

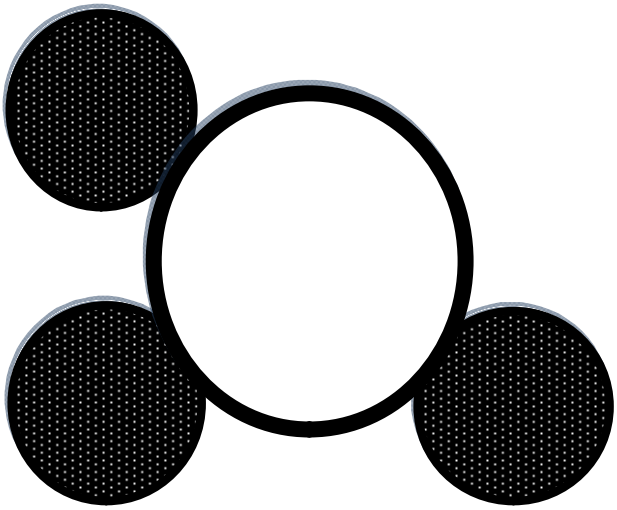

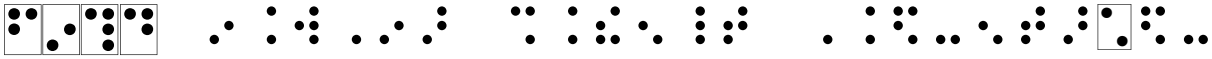

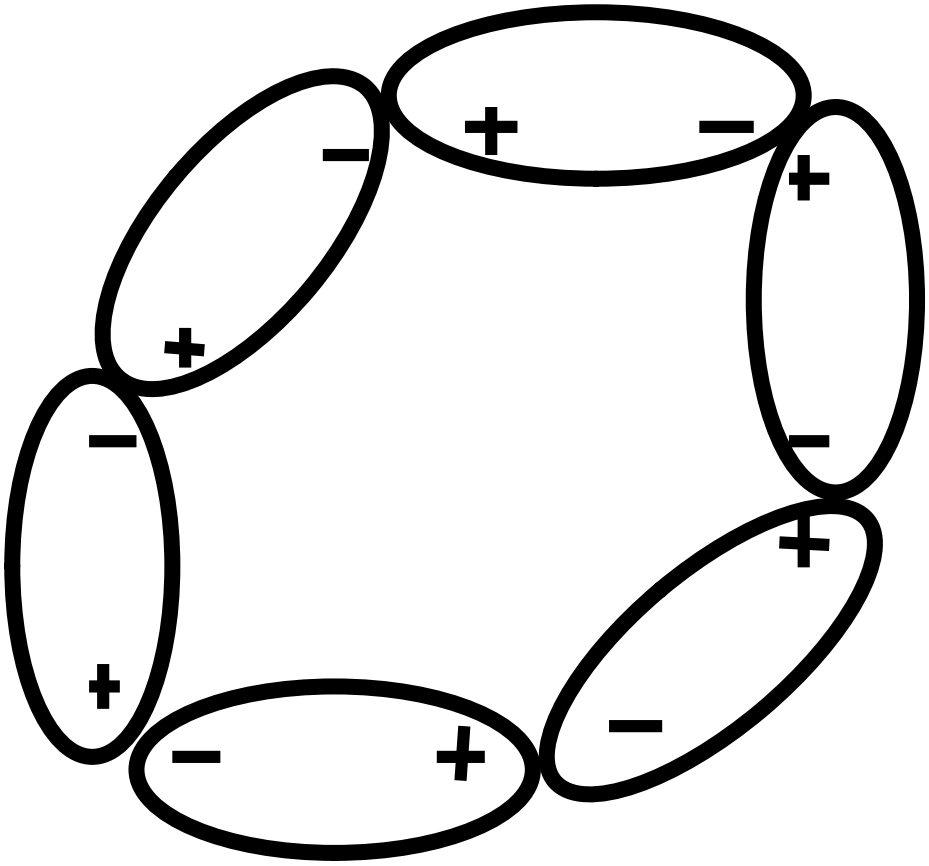

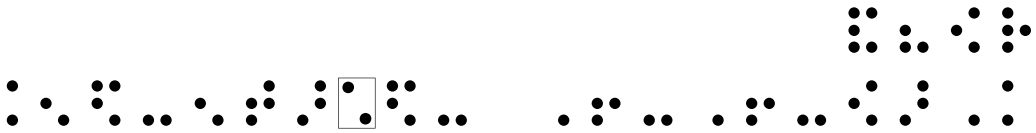

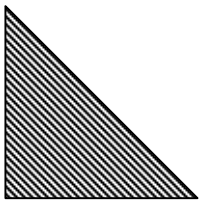

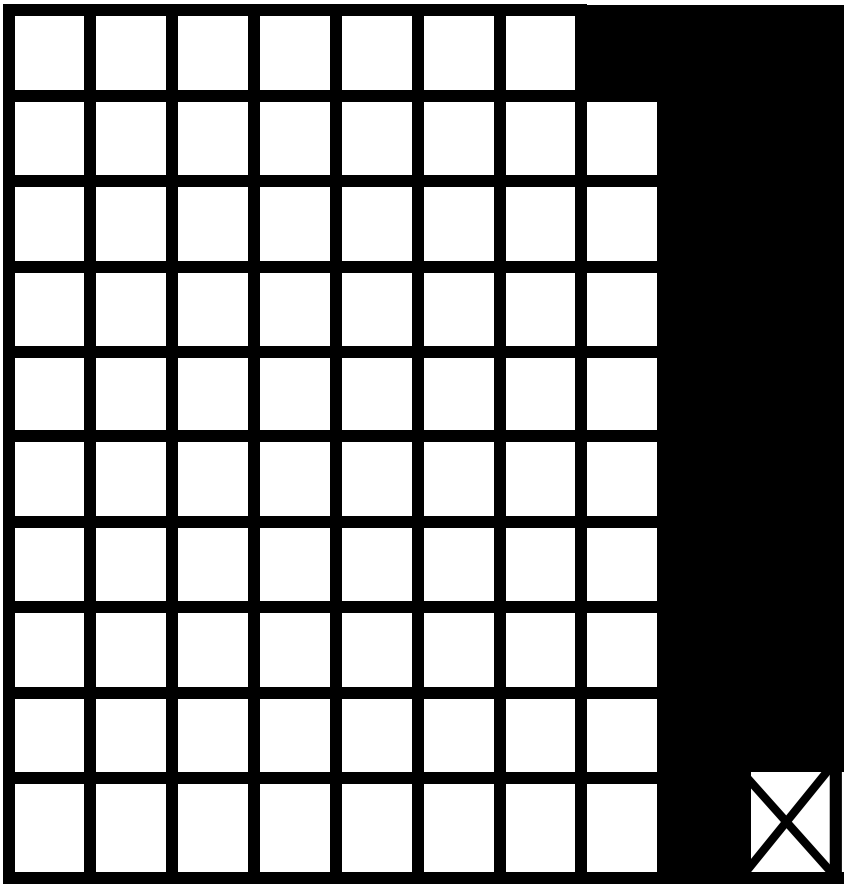

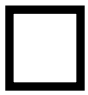

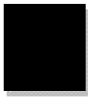

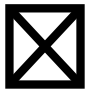

⠠⠁⠗⠞⠊⠉⠇⠑ ⠠⠞⠺⠕

⠠⠁⠗⠞⠊⠉⠇⠑ ⠠⠞⠺⠕ ⠠⠞⠺⠕ ⠠⠞⠺⠕

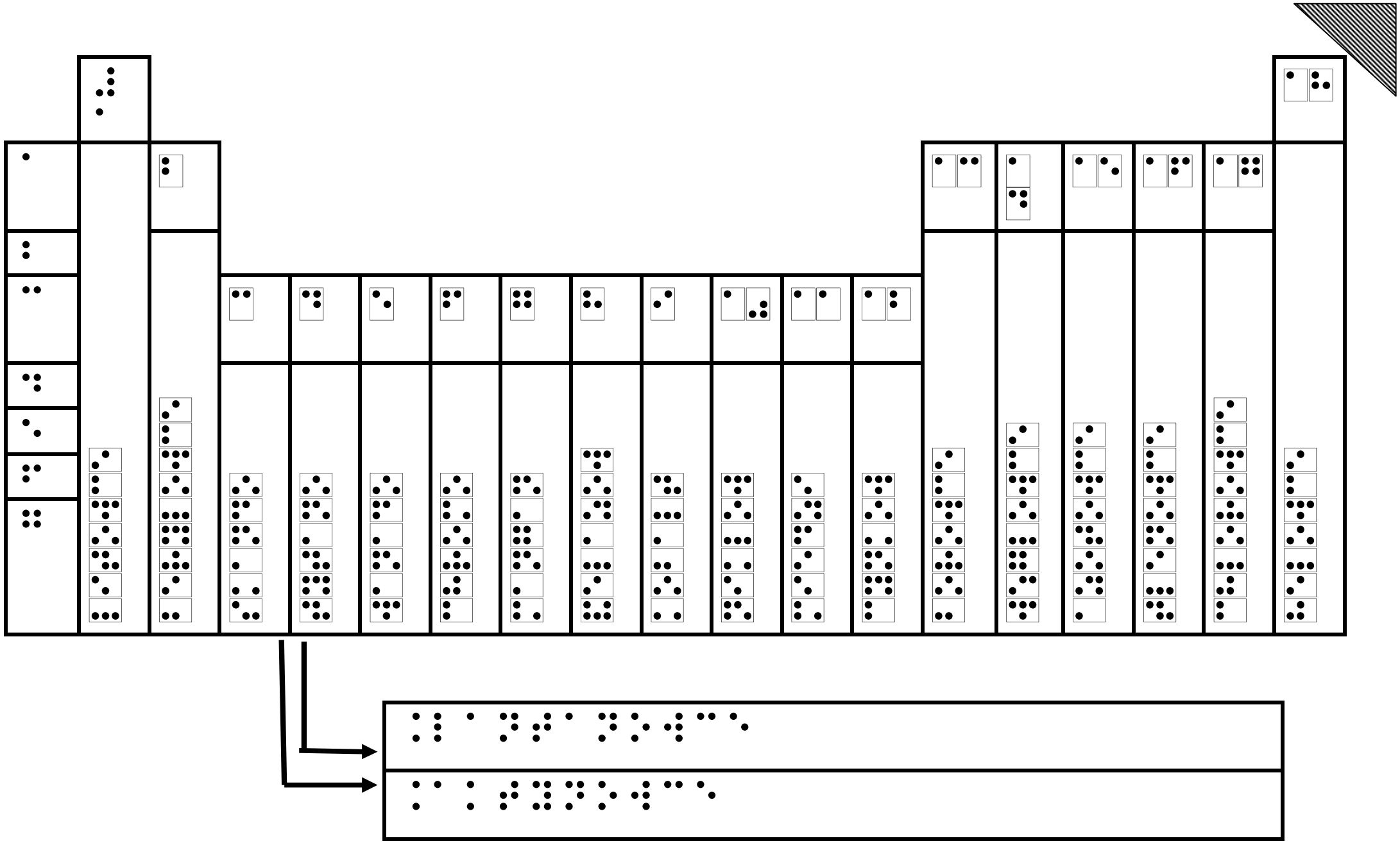

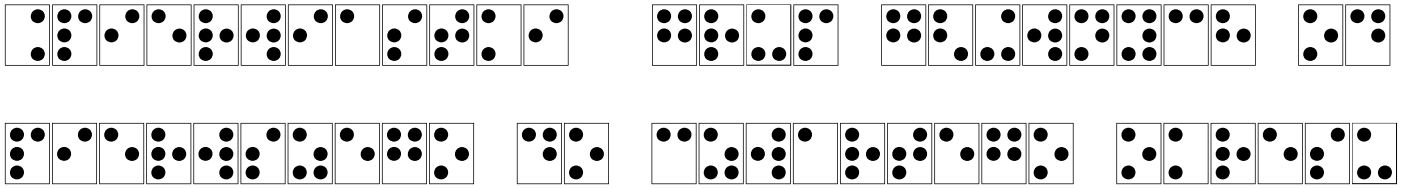

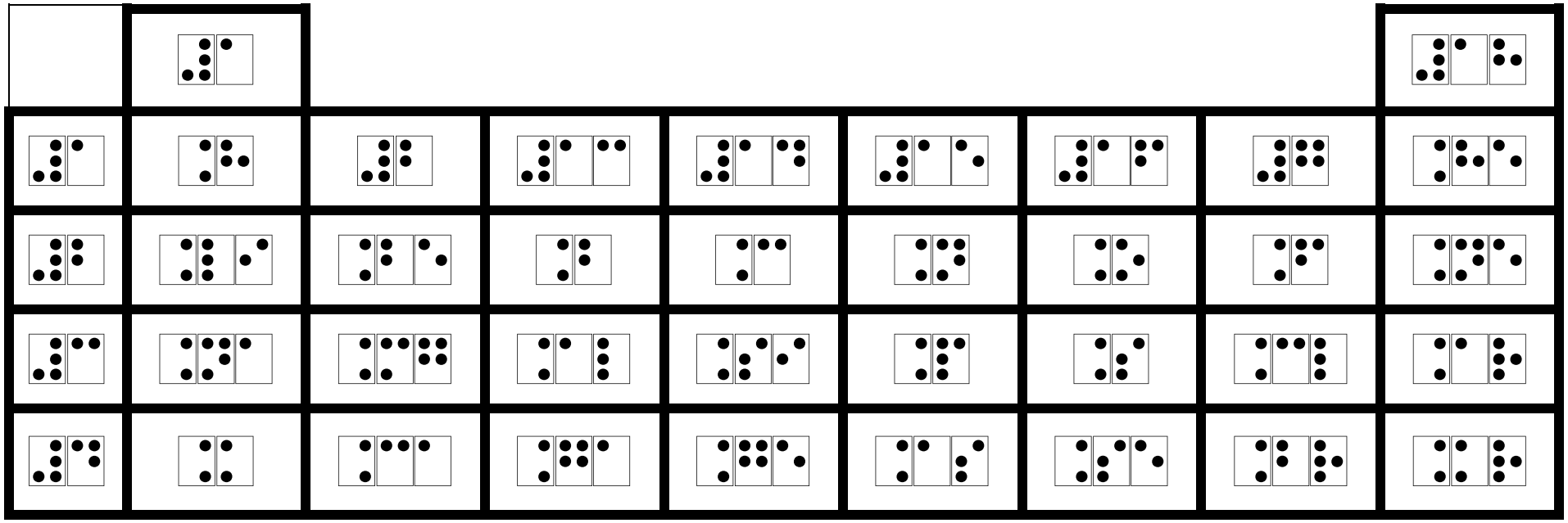

⠠⠓⠕ ⠷⠕⠗ ⠠⠓⠁⠙ ⠞⠕⠗⠕⠗⠕⠗
⠠⠕⠗⠕⠷⠕⠗⠕⠗ ⠠⠕⠗ ⠷⠷

☉ ☽ ☿

⠠⠓⠁⠙⠕⠗⠕⠗ ⠠⠕⠗⠕⠷⠕⠗ ⠷⠕⠗⠕

♀ ♂ ♄

⠠⠕⠗⠕⠗⠕⠷ ⠷⠕⠗⠕ ⠠⠕⠗ ⠠⠕⠷⠕⠷

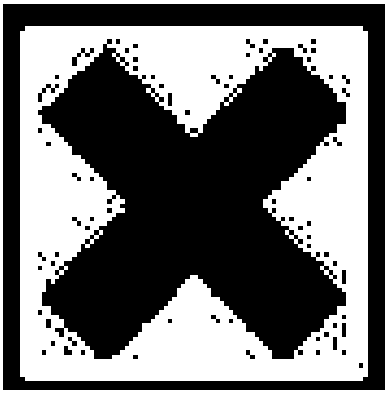

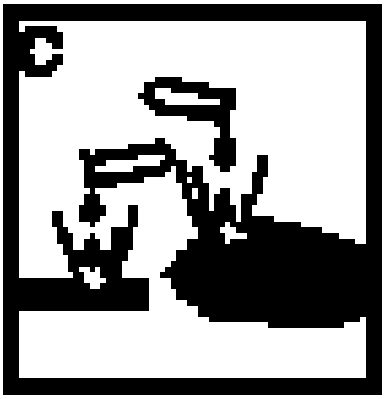
C

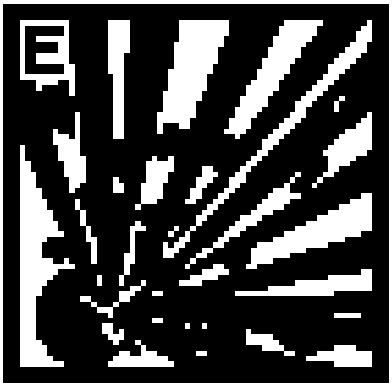
E

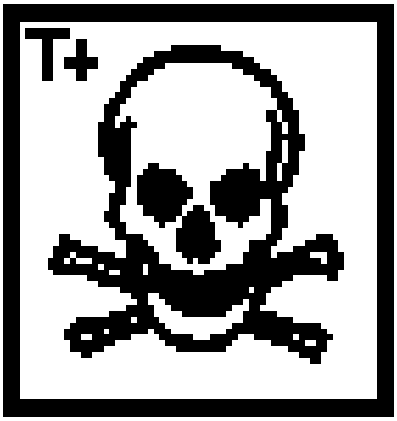
T+

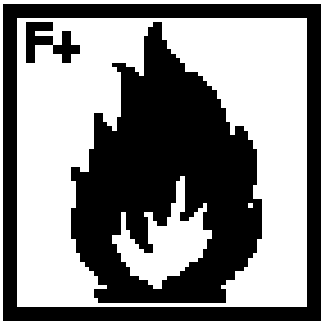
F+

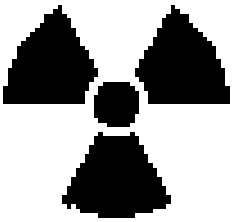

Atomy i cząsteczki

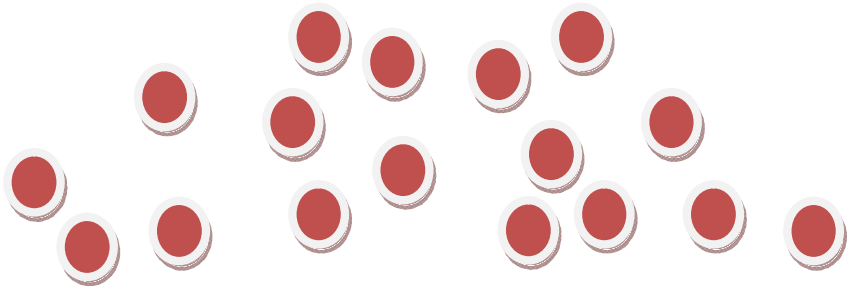

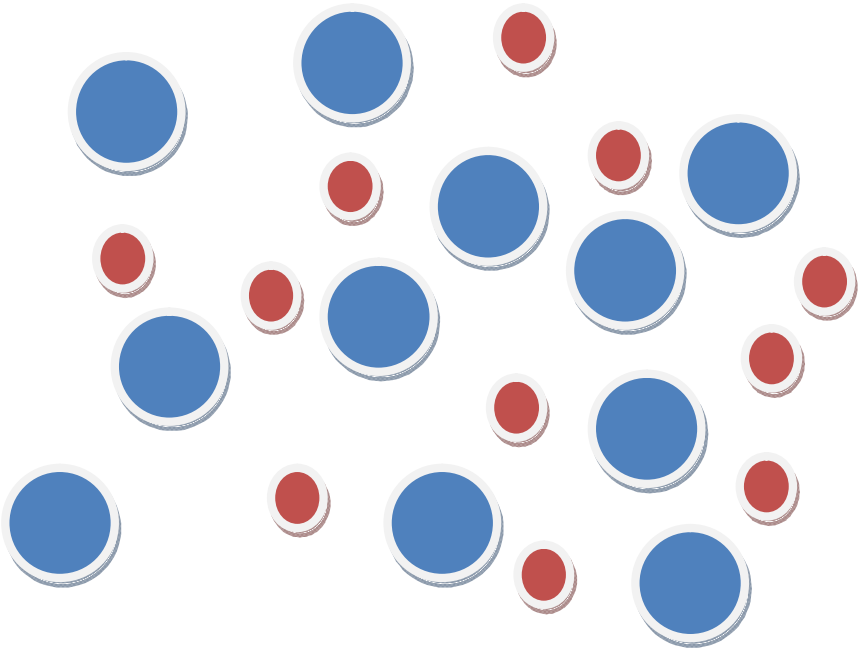

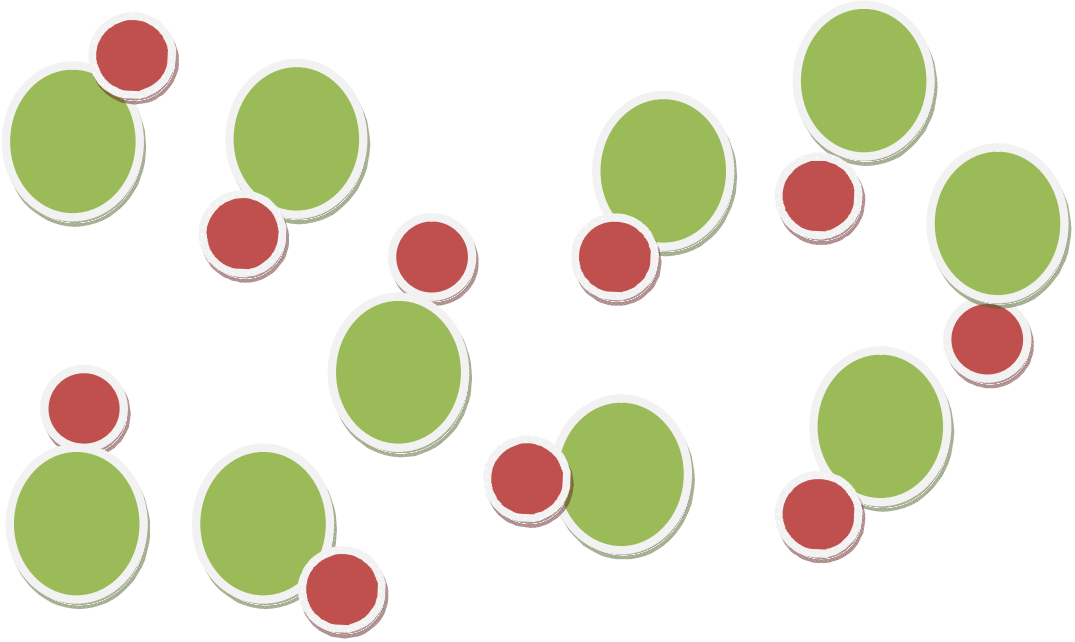

Modele atomów ró nych pierwiastków

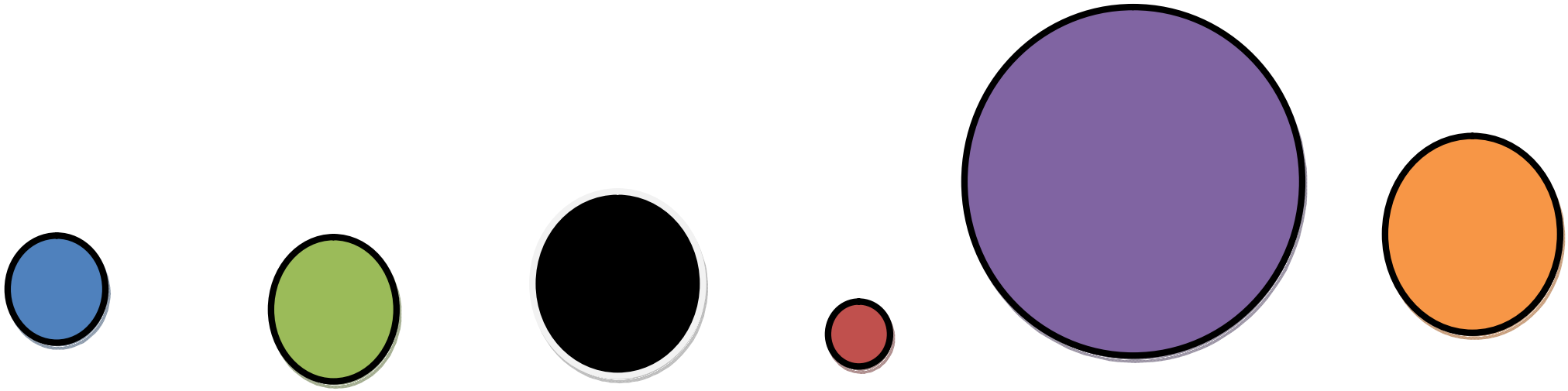

tlen	**azot**	**w giel**	**wodór**	**sód**	**siarka**

Model atomu tlenu

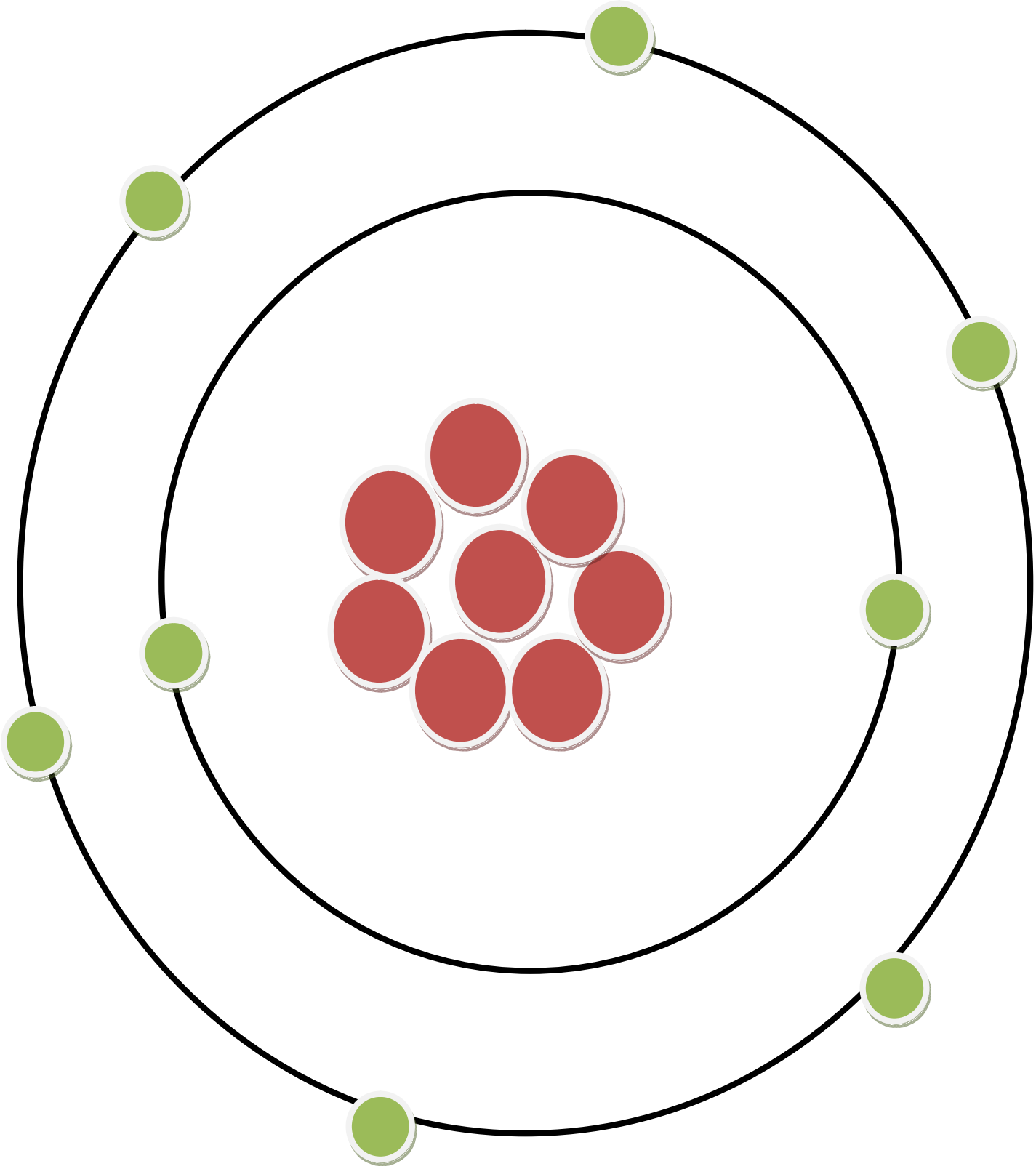

Cząsteczki dwuatomowe gazów

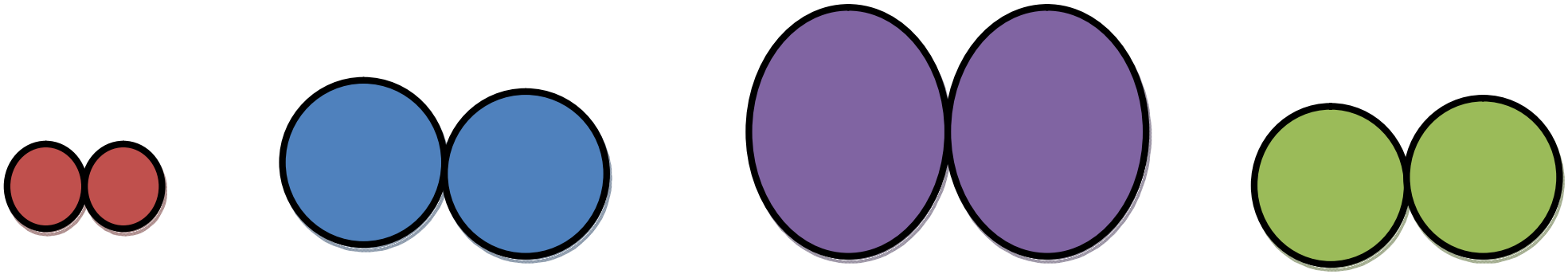

H_2 O_2 N_2 Cl_2

Izotopy wodoru

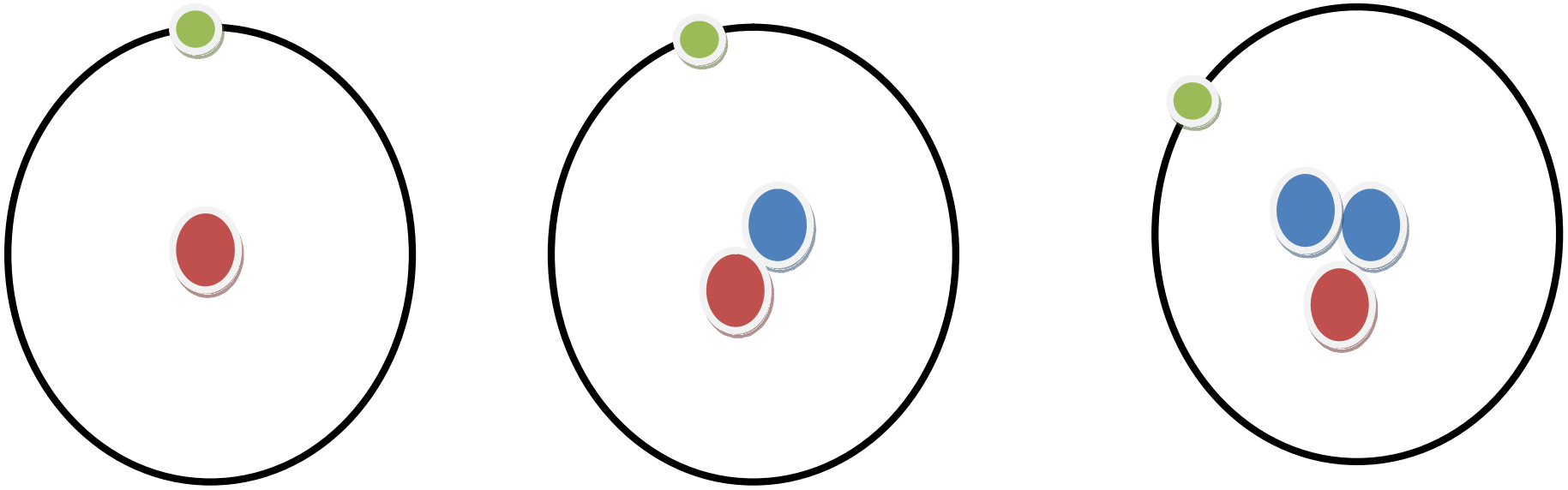

Prot deuter tryt

J dro atomowe

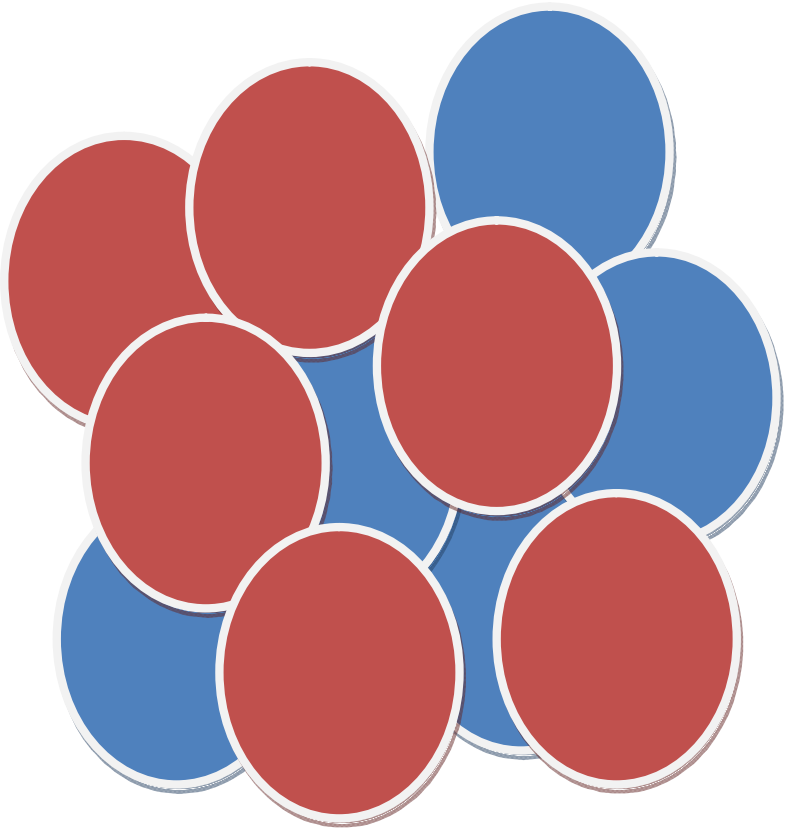

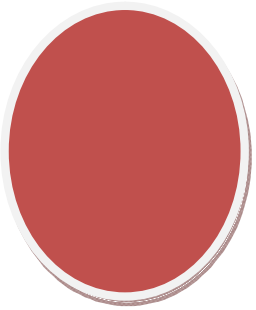

proton

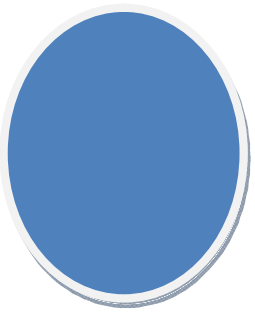

neutron

Cząsteczka wody

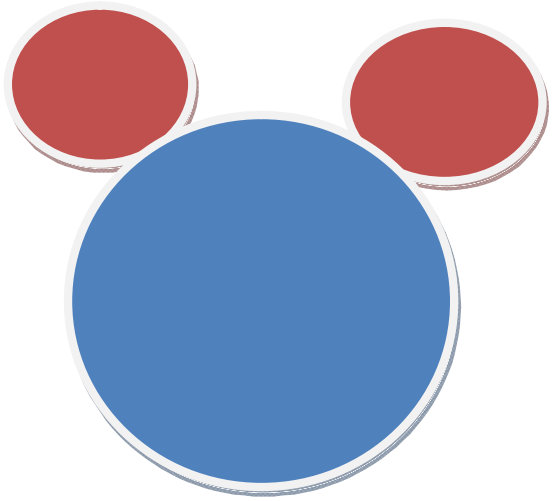

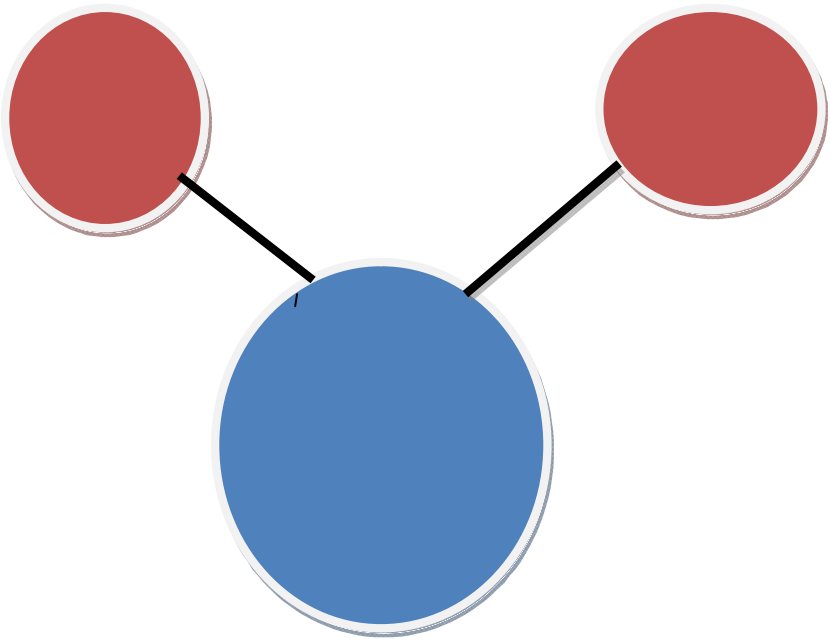

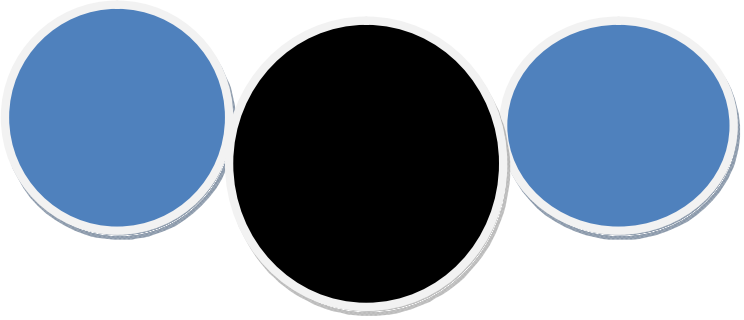

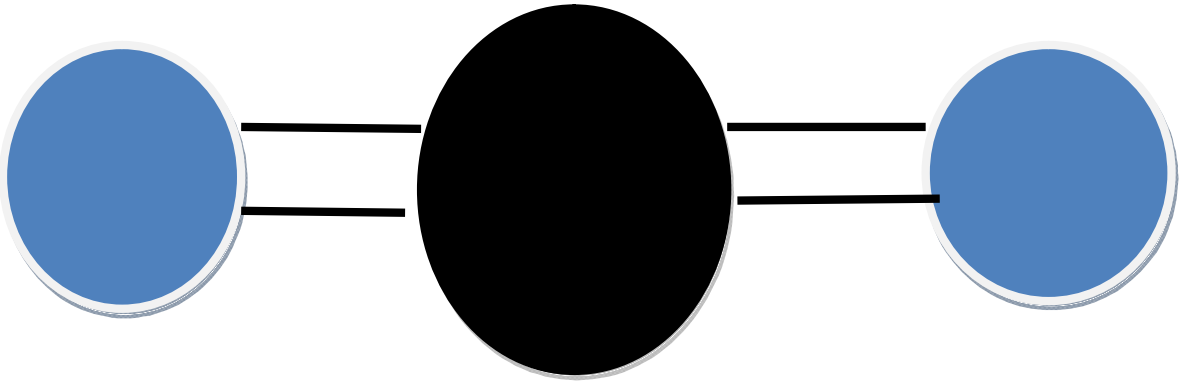

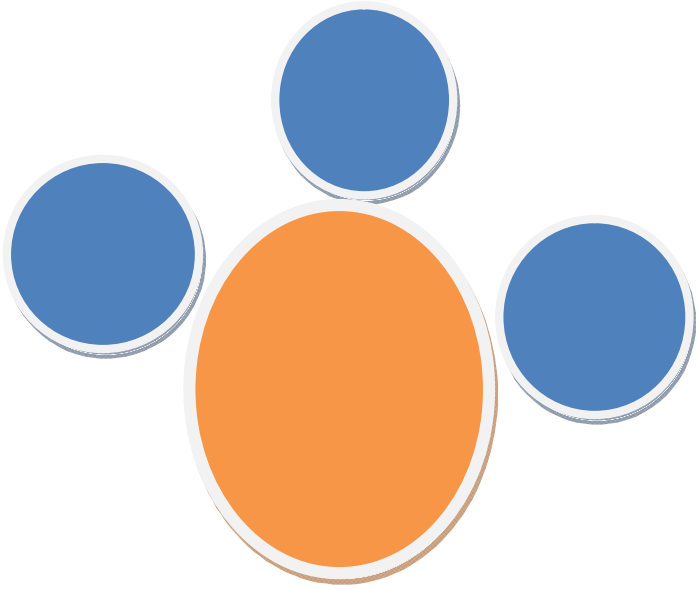

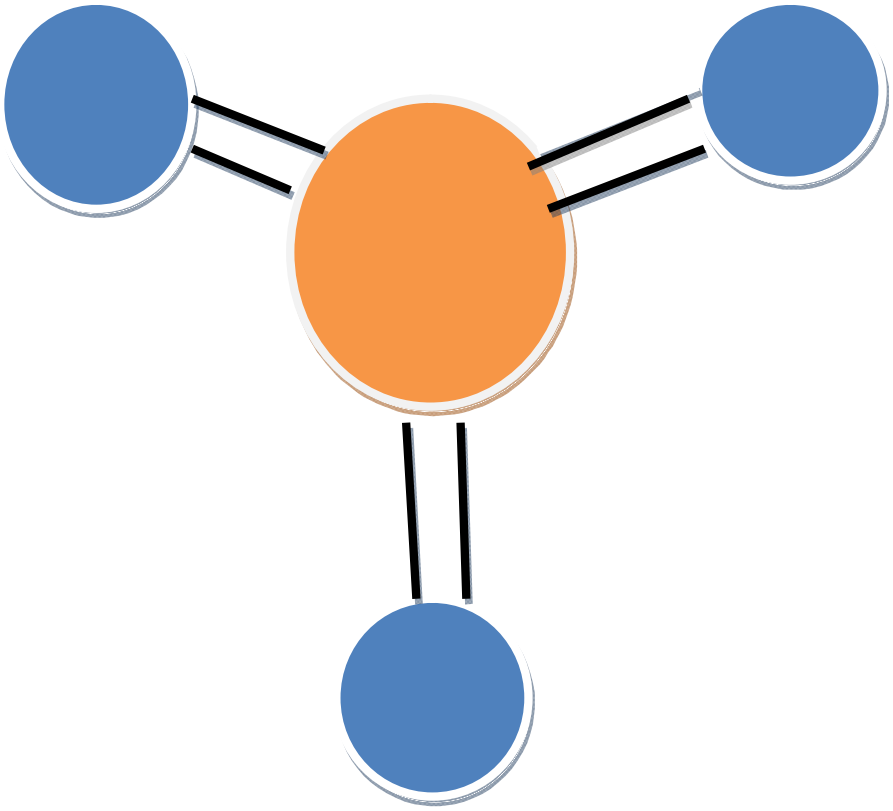

Tlenek węgla(IV)

Tlenek siarki(VI)

Dawne oznaczenia pierwiastków

☉	☽	☿
złoto	srebro	rtęć
♀	♂	♄
Miedź	żelazo	ołów

Asocjacja cząsteczek wody

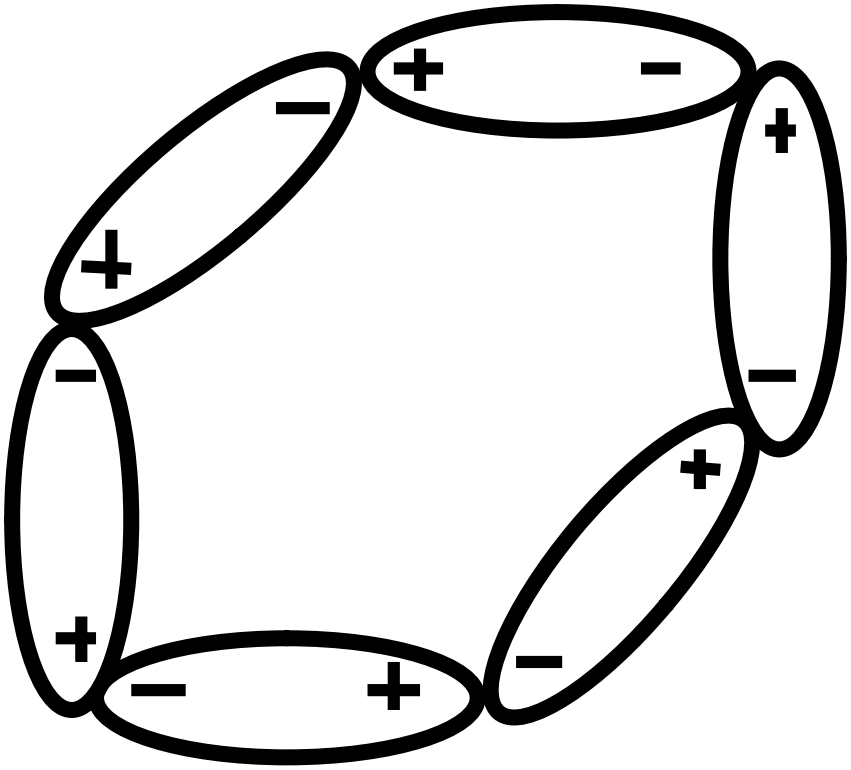

Gęstość gazów

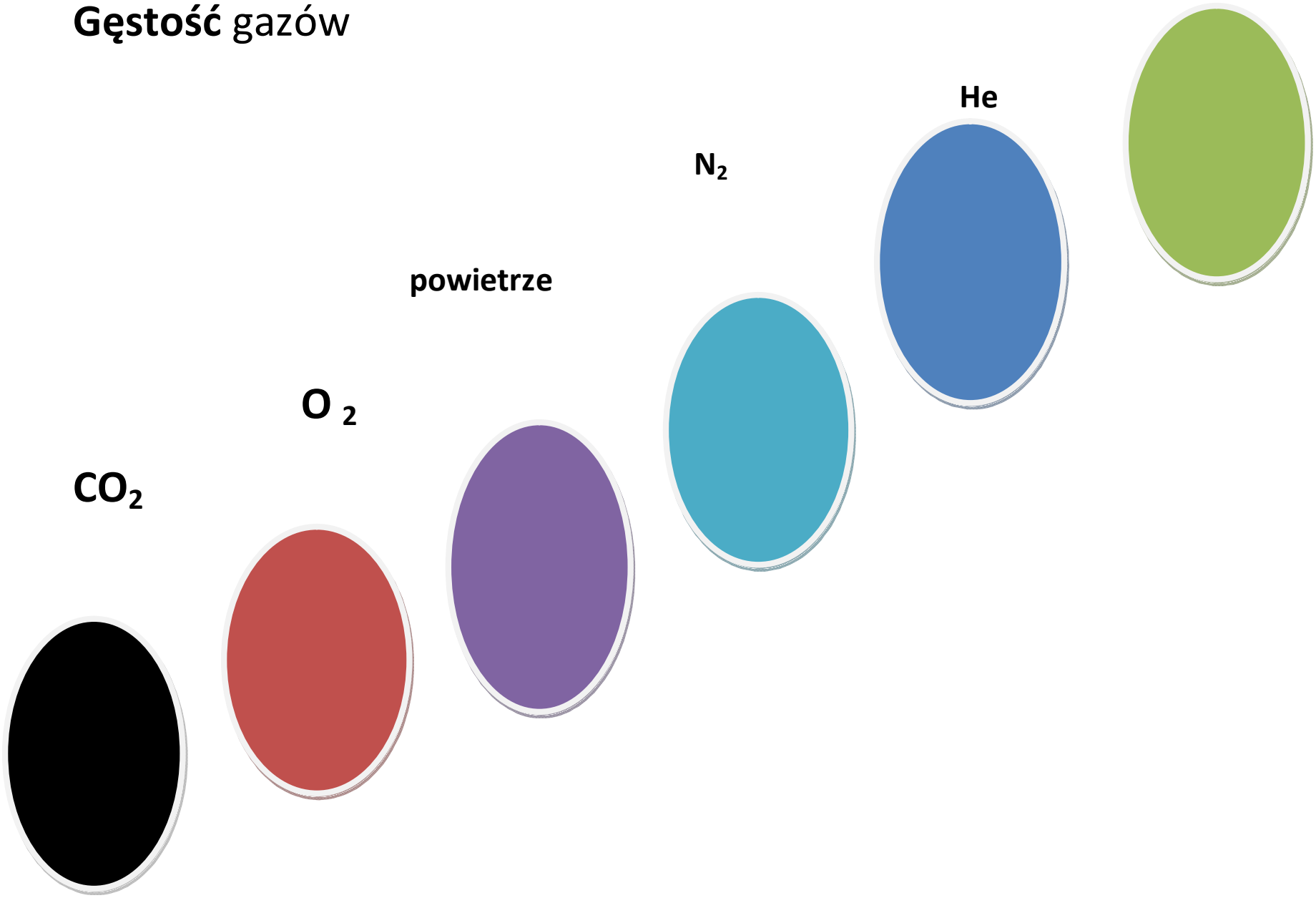

Liczba masowa

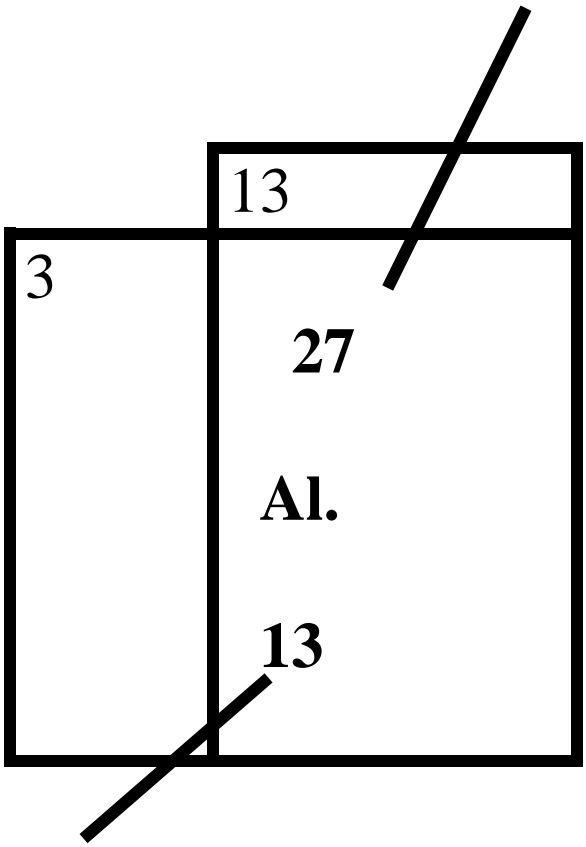

Liczba atomowa

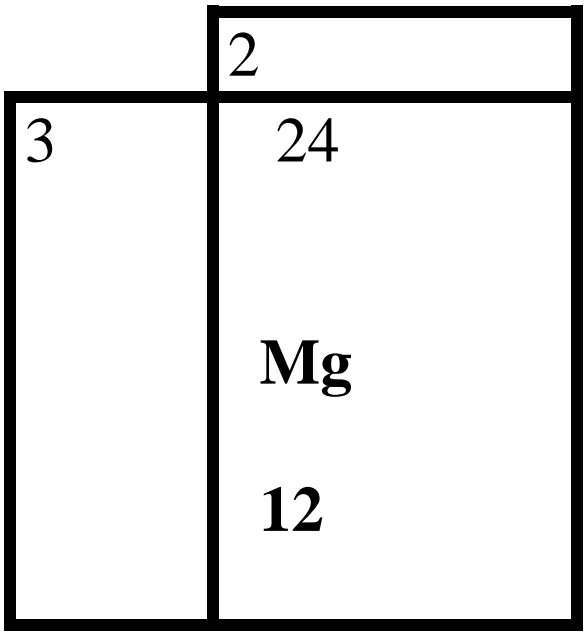

Skład procentowy powietrza

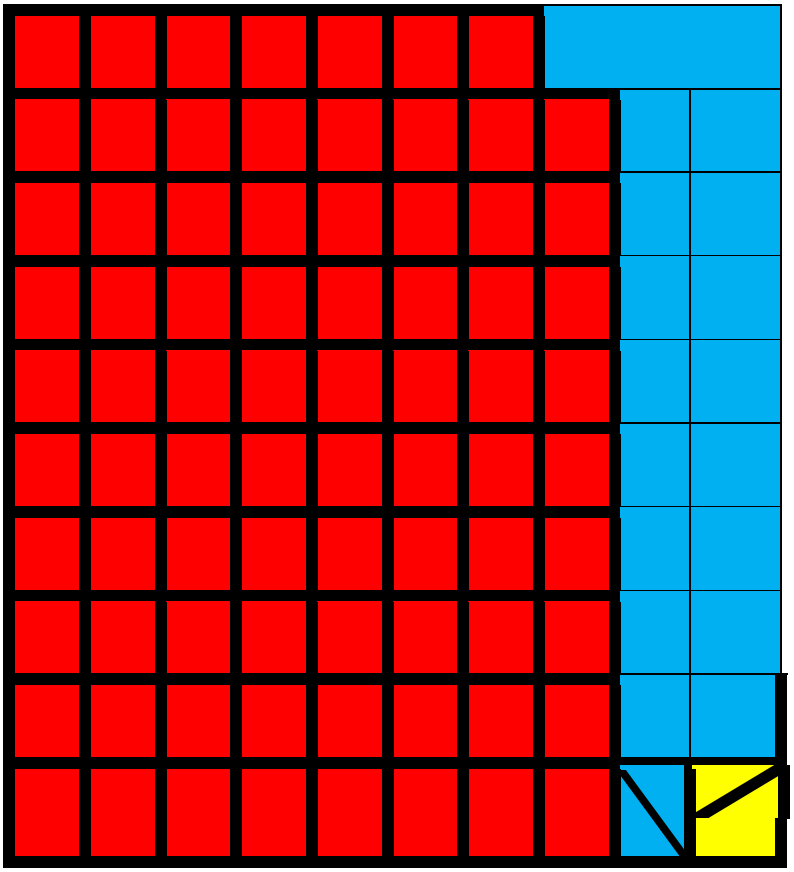

azot

tlen

inne gazy

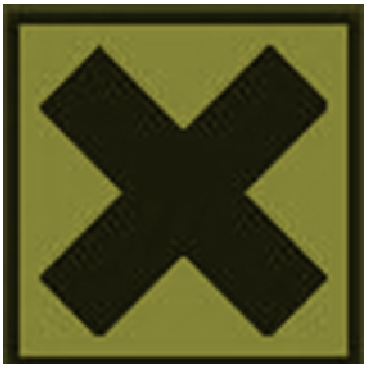

substancja szkodliwa

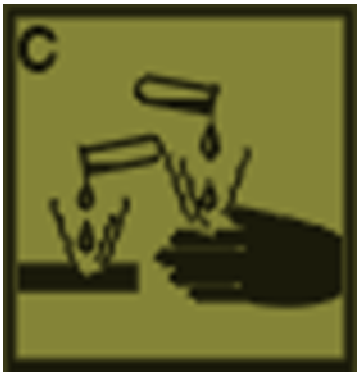

substancja r ca

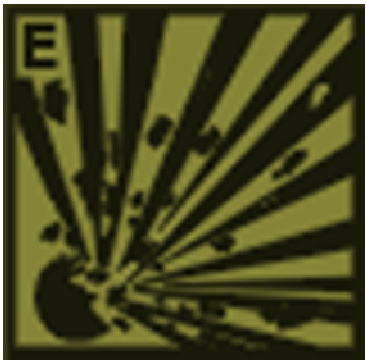

substancja wybuchowa

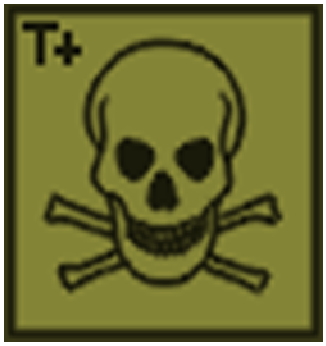

substancja trujaca

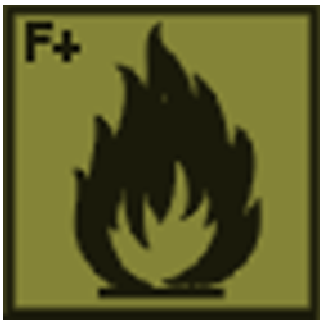

substancja palna

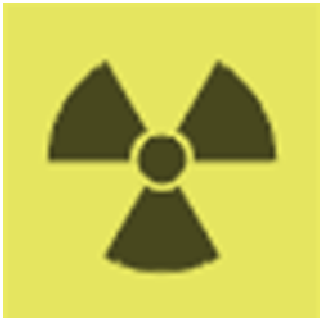

substancja promieniotwórcza

	1																	18
1	Litowce	2											13	14	15	16	17	Helowce
2		Berylowce											Borowce	Węglowce	Azotowce	Tlenowce	Fluorowce	
3			3	4	5	6	7	8	9	10	11	12						
4			Skandowce	Tytanowce	Wanadowce	Chromowce	Manganowce	Żelazowce	Kobaltowce	Niklowce	Miedziowce	Cynkowce						
5																		
6																		
7																		

Lantanowce

Aktynowce

	1																18
1		2											13	14	15	16	17	
2																		
3			3	4	5	6	7	8	9	10	11	12						
4																		
5																		
6																		
7																		

Lantanowce
Aktynowce

Pierwiastki grup głównych od pierwszego do czwartego okresu

	1							18
1	H	2	13	14	15	16	17	He
2	Li	Be	B	C	N	O	F	Ne
3	Na	Mg	Al	Si	P	S	Cl	Ar
4	K	Ca					Br	

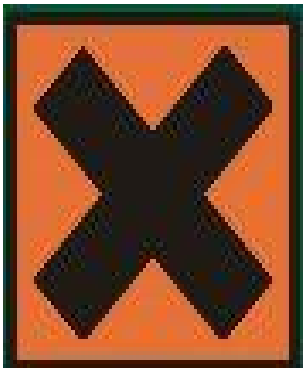

Substancja szkodliwa

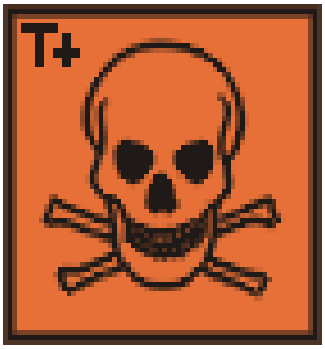

substancja trująca

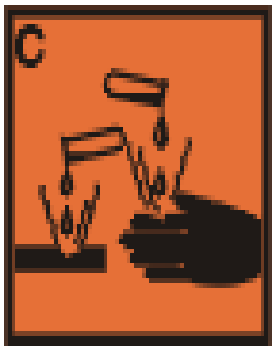

Substancja żrąca

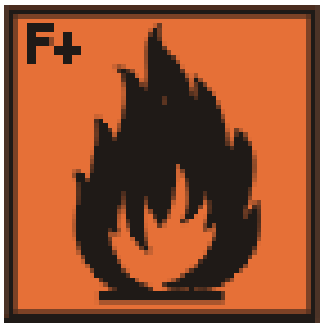

substancja palna

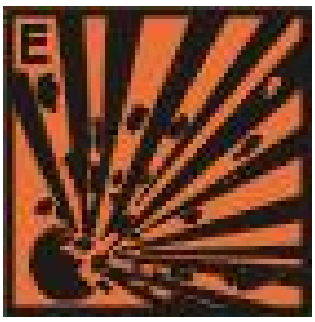

Substancja wybuchowa

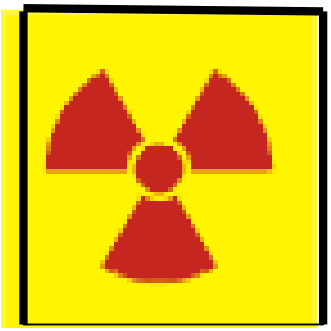

substancja promieniotwórcza

Termometr lekarski

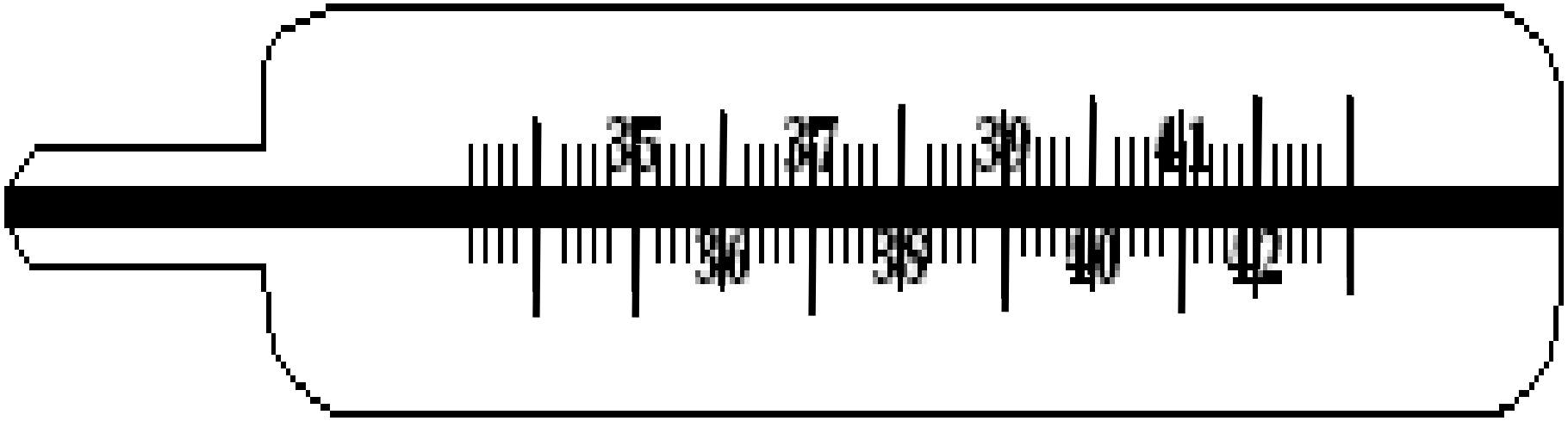

Fizyka

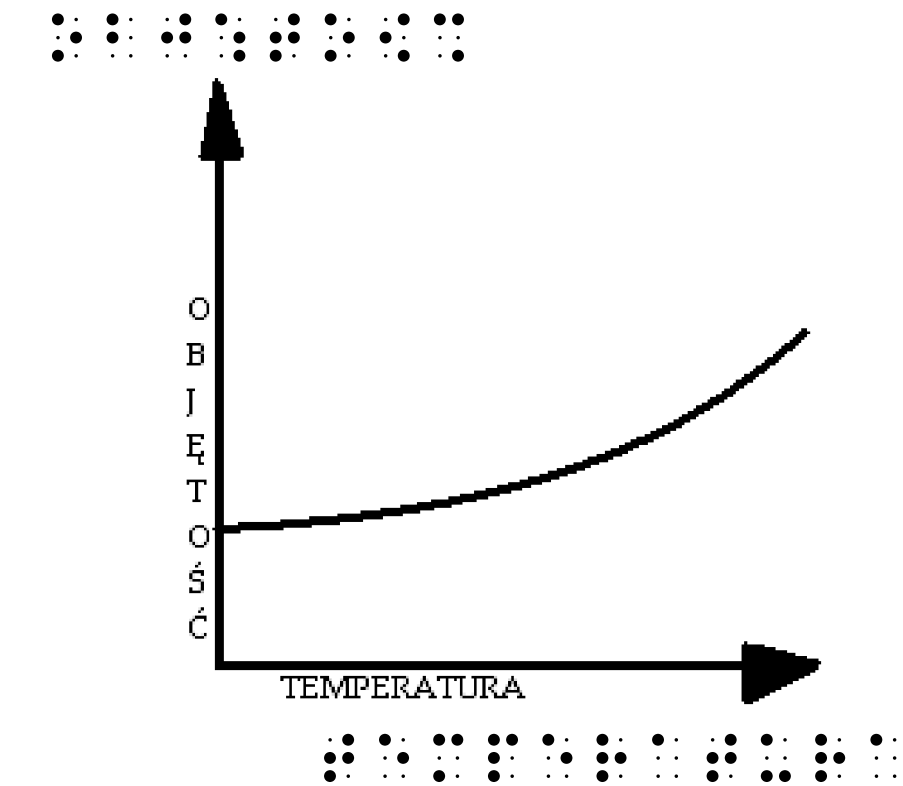
OBJĘTOŚĆ
TEMPERATURA

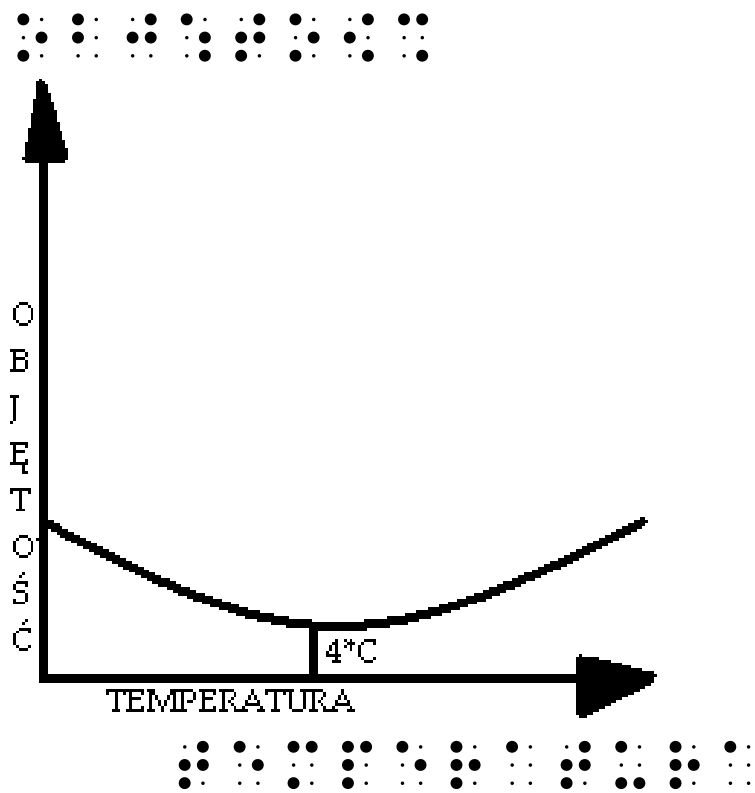
OBJĘTOŚĆ
4*C
TEMPERATURA

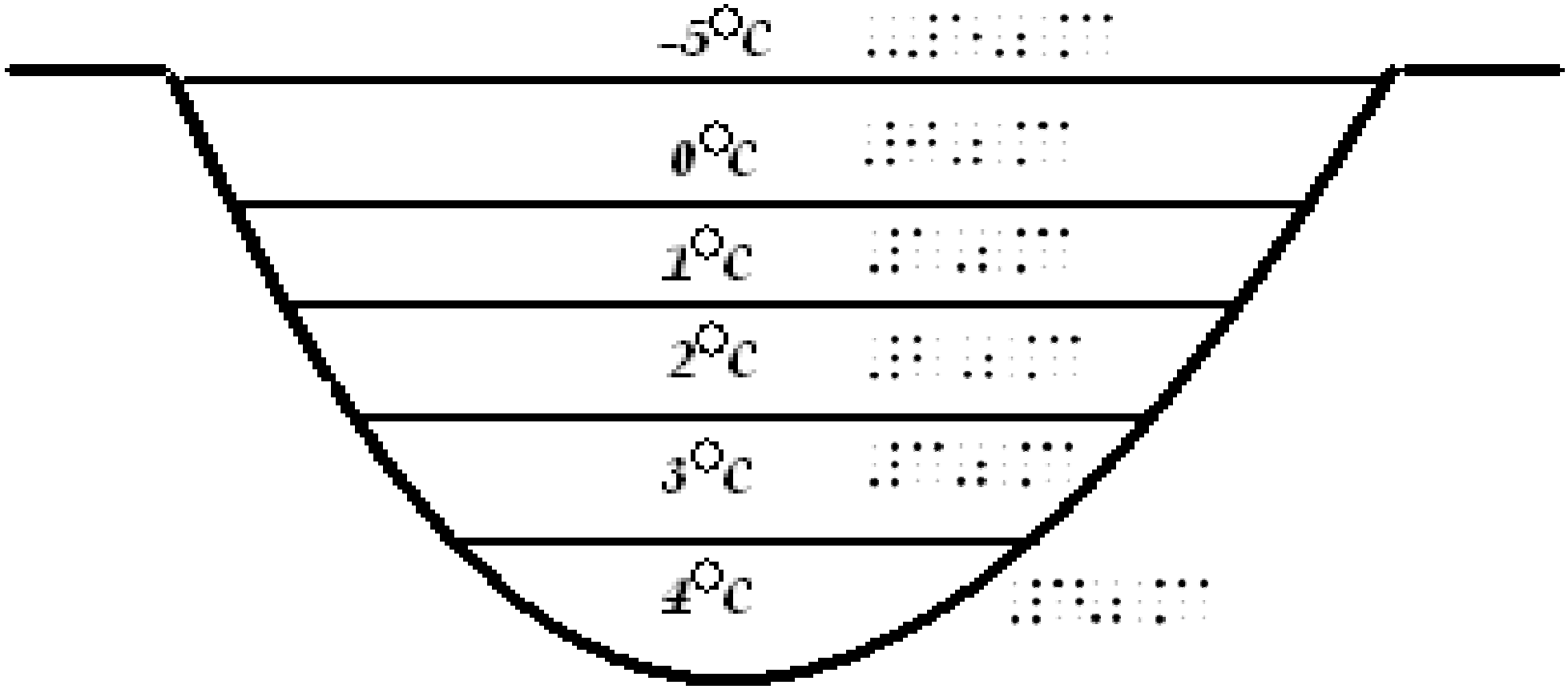
-5°C
0°C
1°C
2°C
3°C
4°C

⠊⠝⠞⠑⠗⠝⠁⠇ ⠓⠑⠁⠇⠞⠓ ⠊⠝⠋⠕⠗⠍⠁⠞⠊⠕⠝ ⠊⠎ ⠞⠕ ⠃⠑ ⠓⠑⠁⠙

⠓⠑⠁⠙ ⠕⠋ ⠁ ⠓⠕⠥⠎⠑⠓⠕⠇⠙

⠊⠝⠋⠕⠗⠍⠁⠞⠊⠕⠝ ⠁⠃⠕⠥⠞ ⠁ ⠓⠕⠥⠎⠑⠓⠕⠇⠙

⠊⠎ ⠁⠎⠅⠑⠙ ⠞⠕ ⠃⠑ ⠉⠕⠝⠎⠊⠙⠑⠗⠑⠙

⠁⠞ ⠁ ⠞⠊⠍⠑ ⠁⠝⠙ ⠁⠞ ⠁

⠏⠗⠊⠧⠁⠞⠑ ⠍⠕⠍⠑⠝⠞.

⠊⠝⠞⠑⠗⠝⠁⠇ ⠓⠑⠁⠇⠞⠓ ⠊⠝⠋⠕⠗⠍⠁⠞⠊⠕⠝ ⠊⠎ ⠞⠕ ⠃⠑ ⠏⠗⠕⠧⠊⠙⠑⠙ ⠁⠞ ⠞⠓⠑ ⠏⠕⠊⠝⠞ ⠕⠋ ⠉⠁⠗⠑ ⠁⠝⠙ ⠞⠗⠑⠁⠞⠍⠑⠝⠞ ⠕⠋ ⠊⠝⠙⠊⠧⠊⠙⠥⠁⠇⠎ ⠺⠊⠞⠓ ⠁ ⠓⠊⠎⠞⠕⠗⠽ ⠕⠋ ⠓⠑⠁⠗⠞ ⠙⠊⠎⠑⠁⠎⠑ ⠁⠝⠙ ⠎⠞⠗⠕⠅⠑ ⠁⠞ ⠁ ⠉⠕⠍⠏⠑⠞⠑⠝⠞ ⠏⠗⠕⠋⠑⠎⠎⠊⠕⠝⠁⠇ ⠍⠑⠙⠊⠉⠁⠇ ⠋⠁⠉⠊⠇⠊⠞⠽ ⠊⠝

Skale temperatur

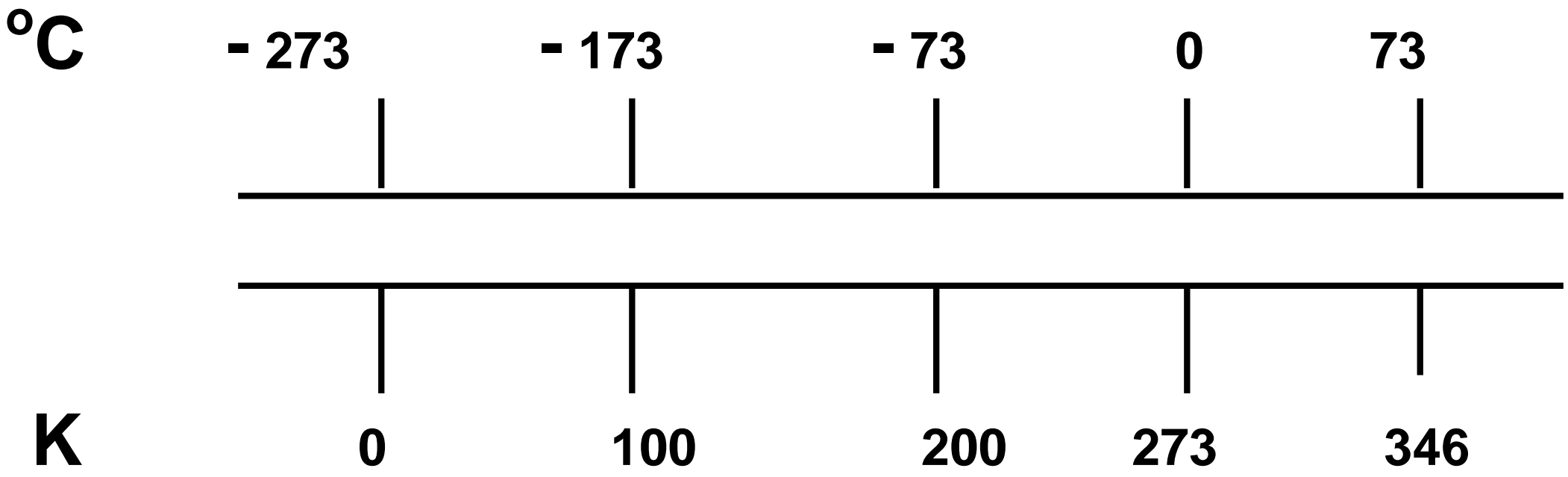

Termometr lekarski

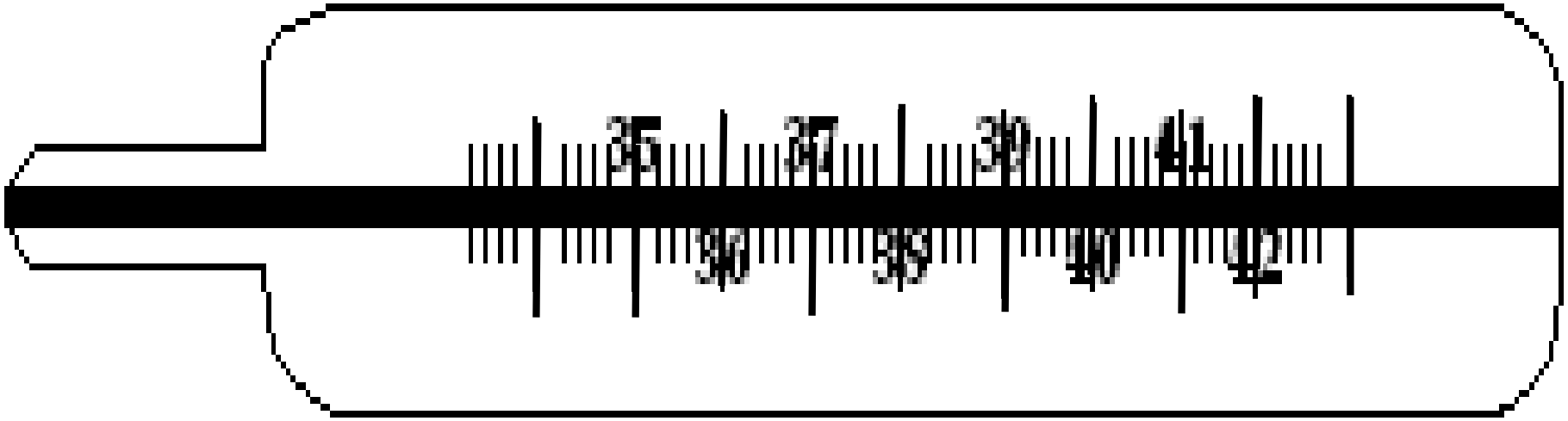

Anomalna rozszerzalno cieplna wody

typowa ciecz

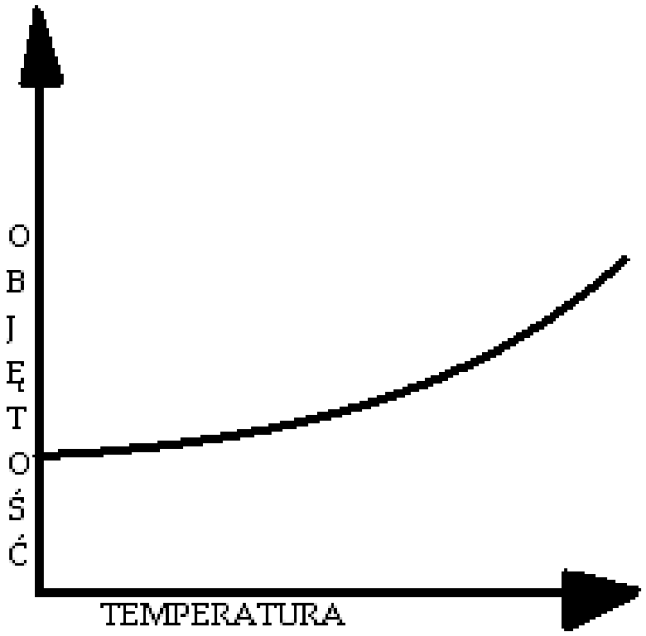

woda

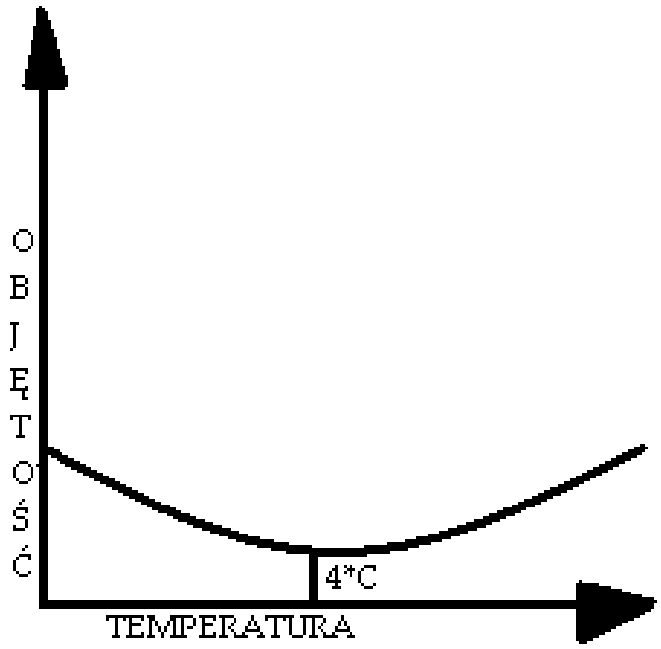

Znaczenie anomalnej rozszerzalności wody w przyrodzie

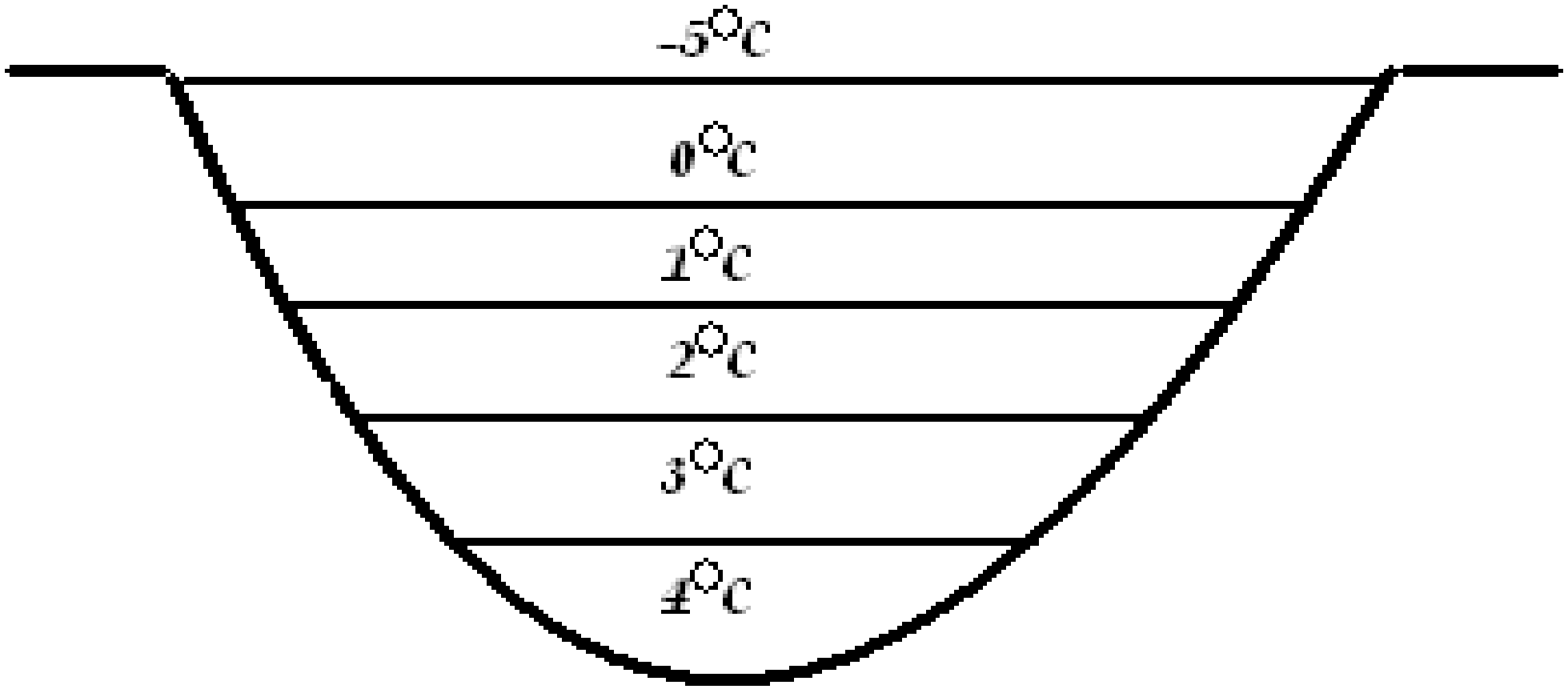

Zjawisko rozszerzalności zamarzniętej wody

Woda w stanie

ciekłym w temperaturze

pokojowej

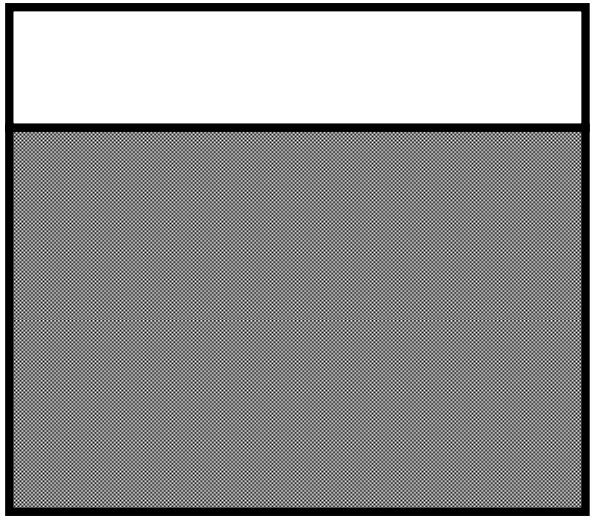

Zjawisko rozszerzalności zamarzniętej wody

Woda w trakcie

zamarzania,

w temperaturze

poniżej 0° C

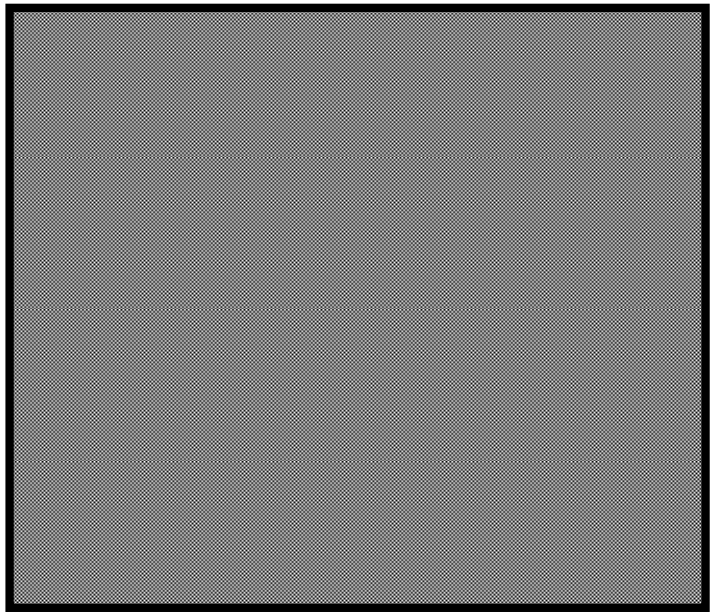

Linie energetyczne podczas lata wiszą luźno.

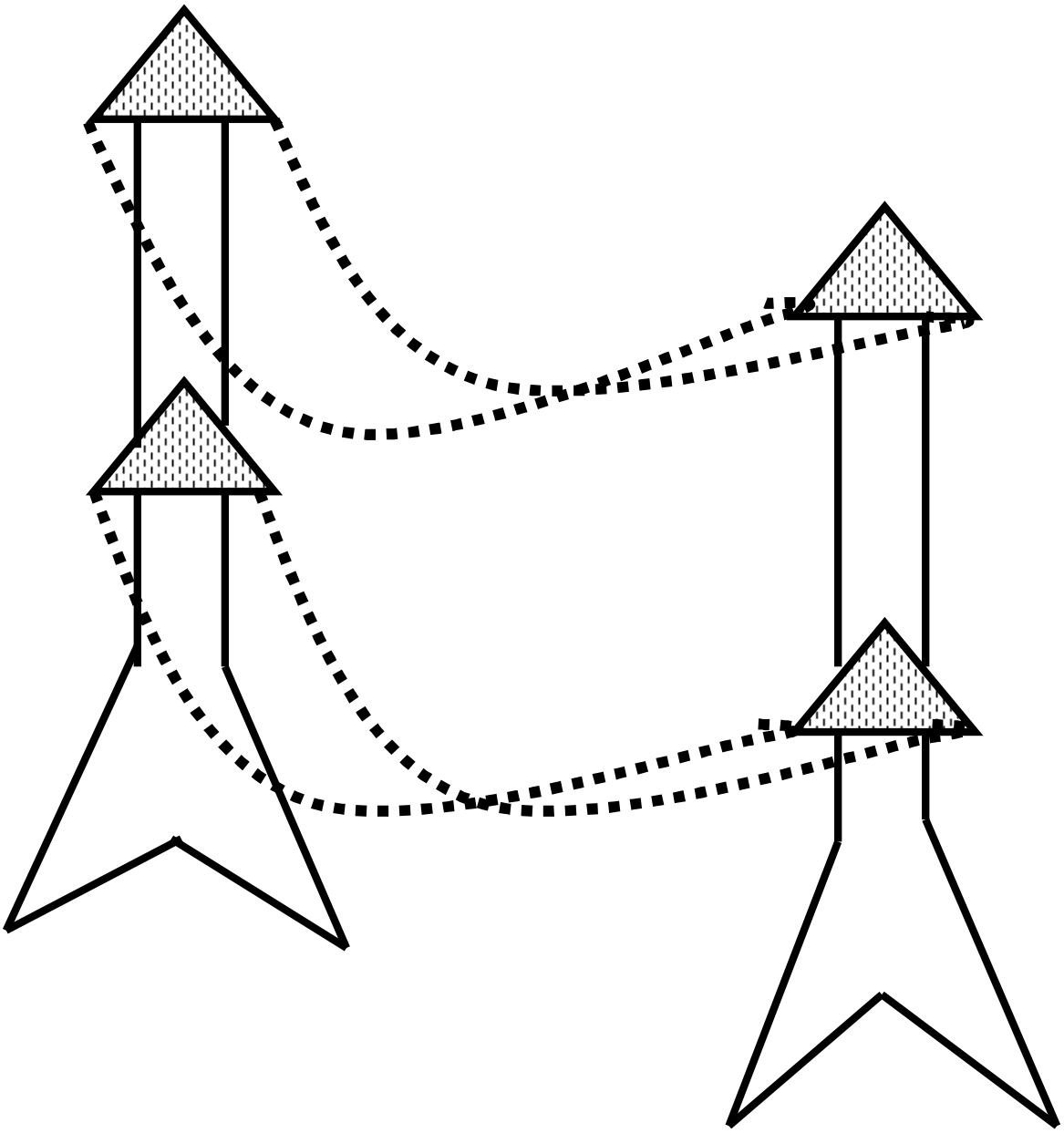

Linie energetyczne

podczas zimy są naprężone

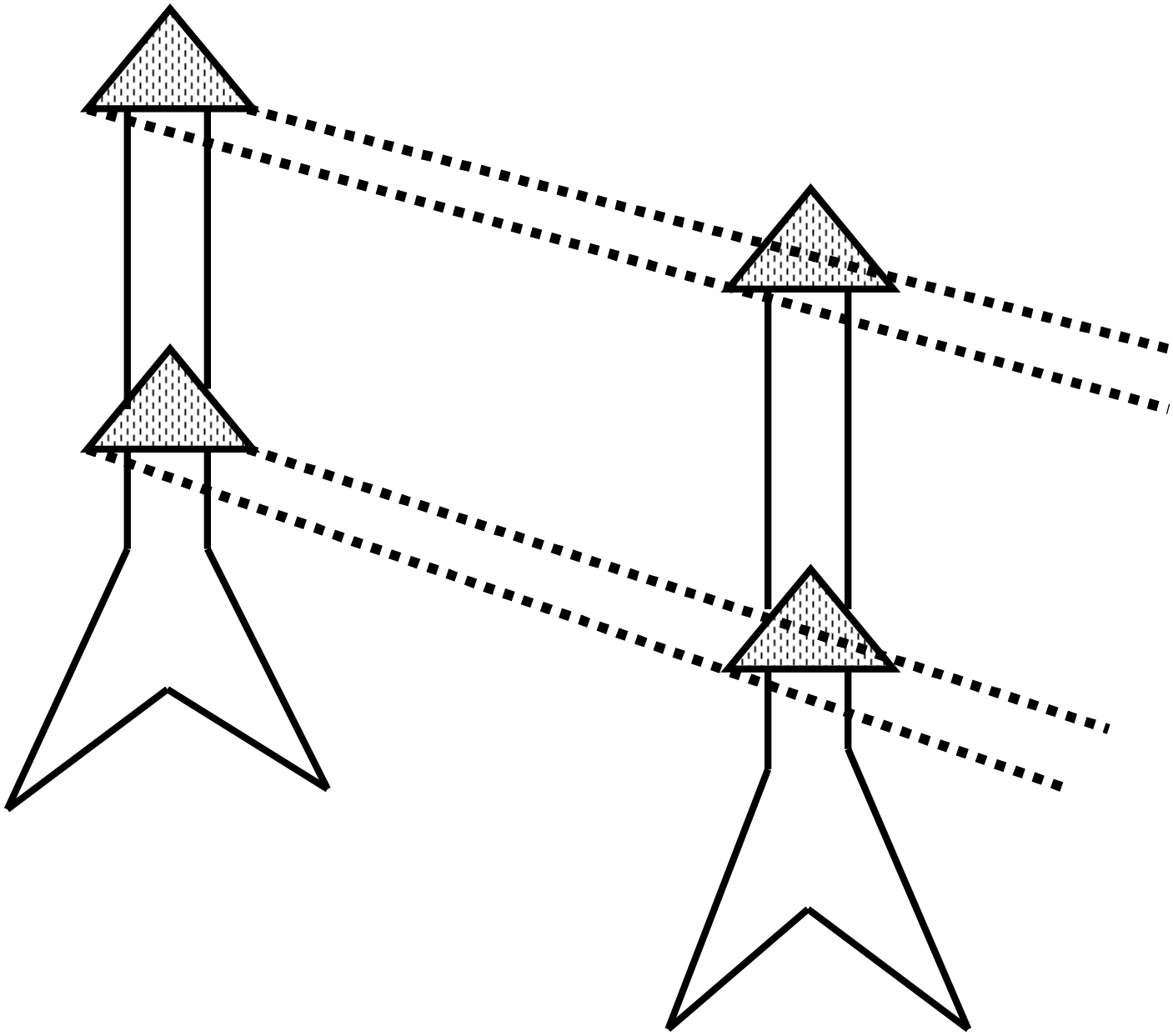

Bimetal

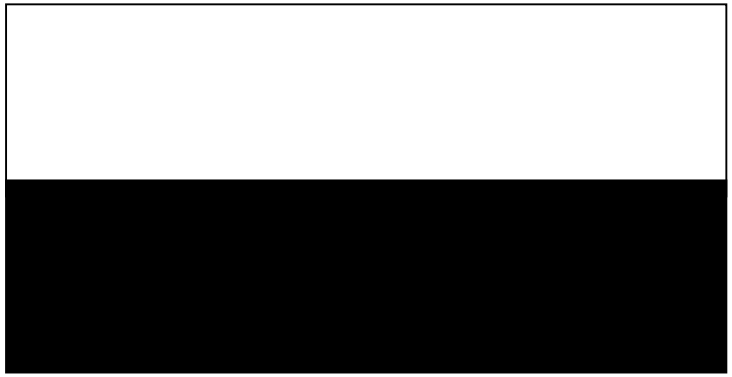

metal o mniejszej rozszerzalności

metal o większej rozszerzalności

CIAŁO STAŁE

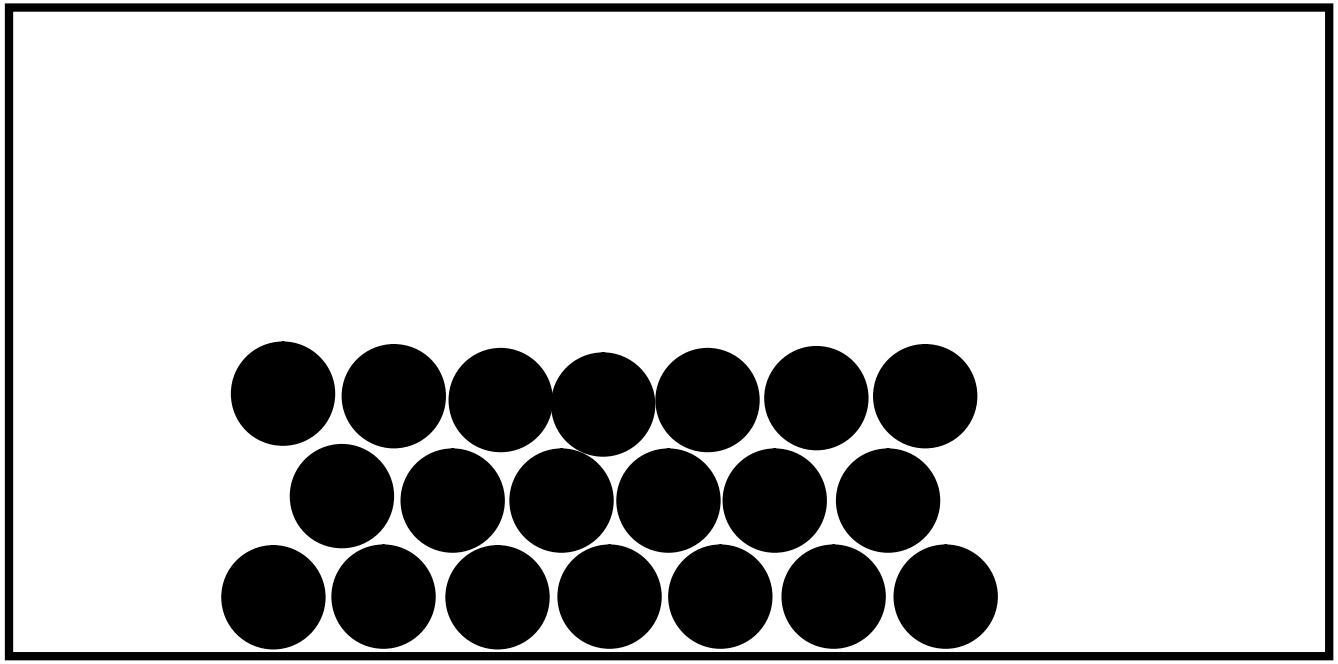

CIECZ

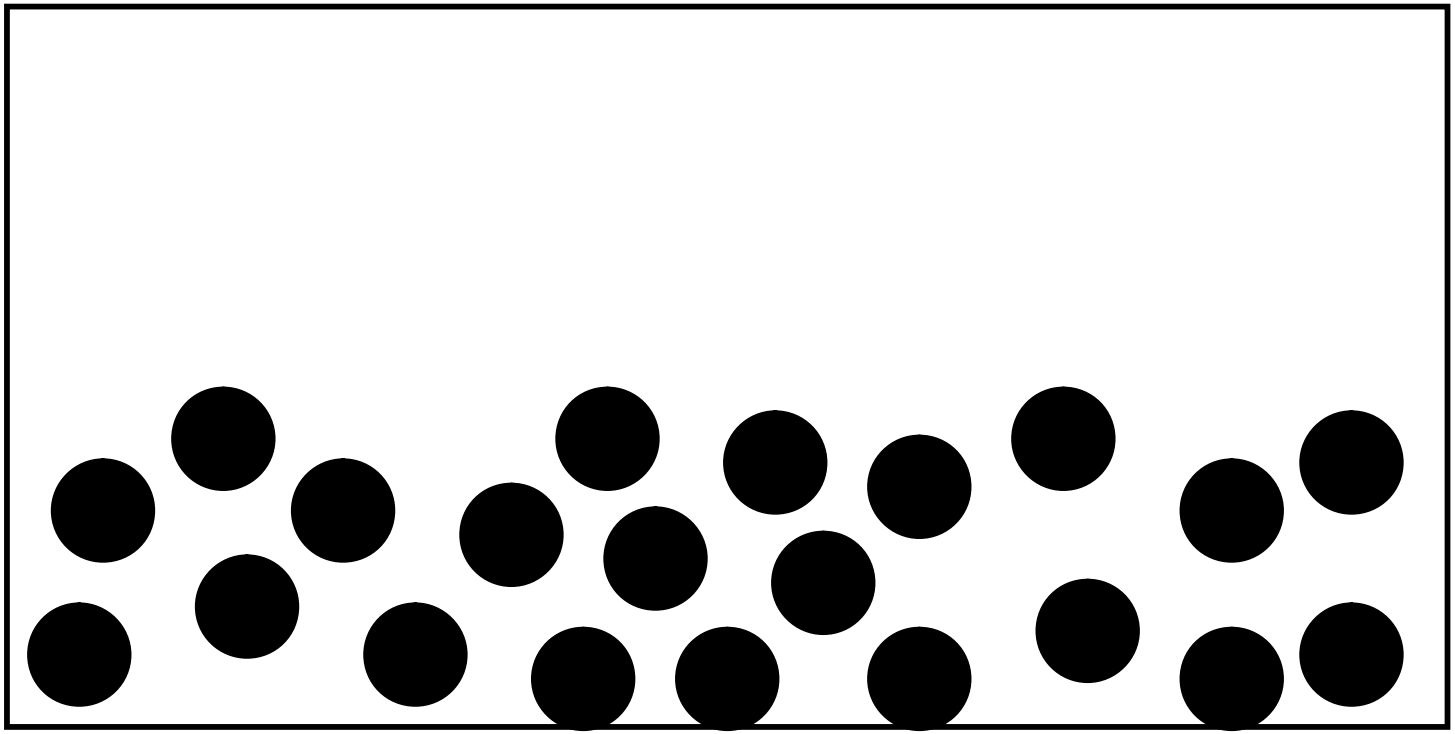

GAZ

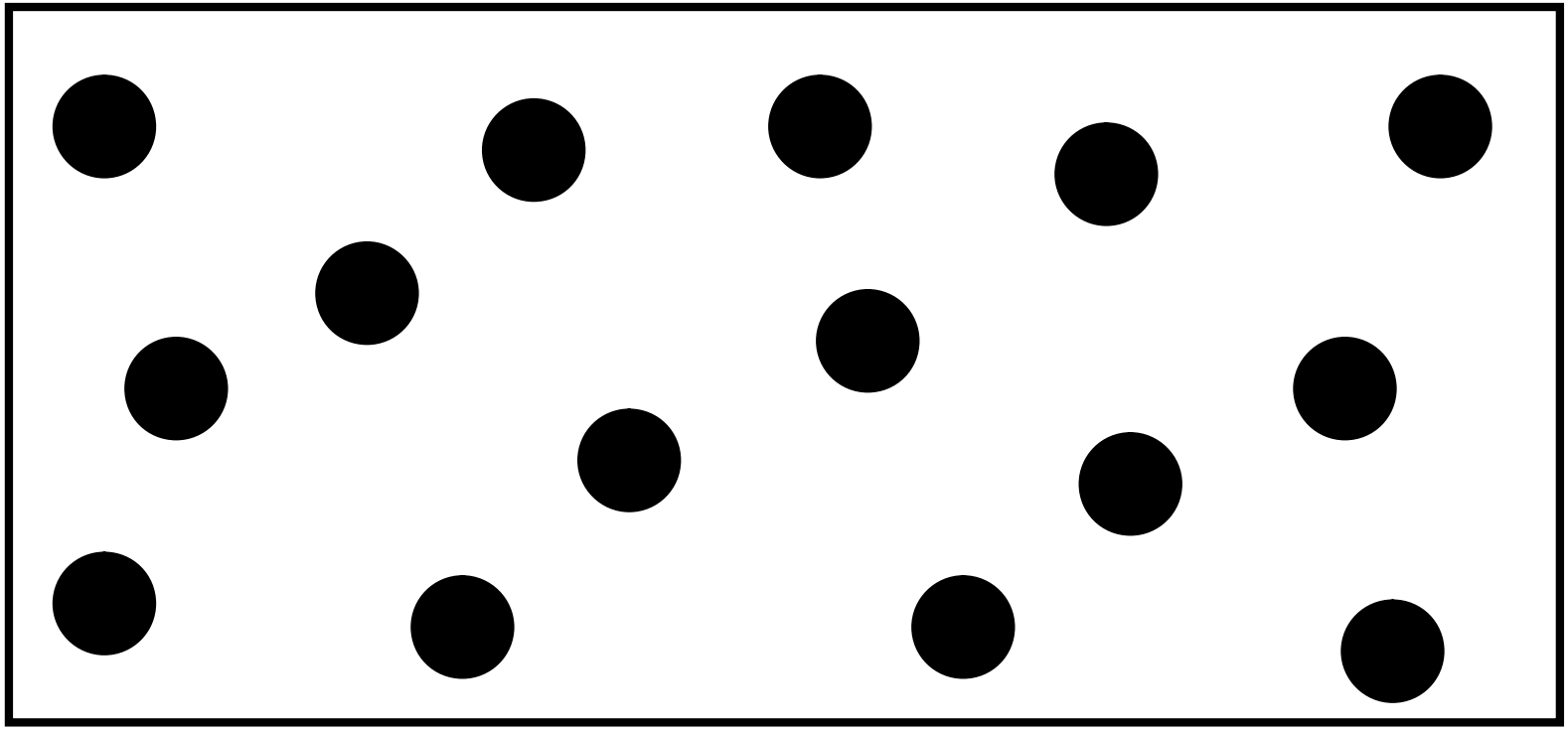

menisk

wklęsły

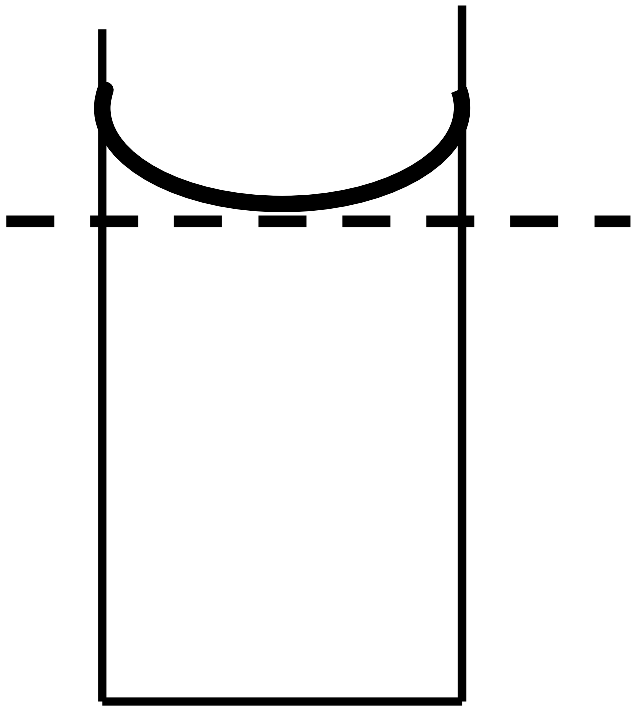

menisk

wypukły

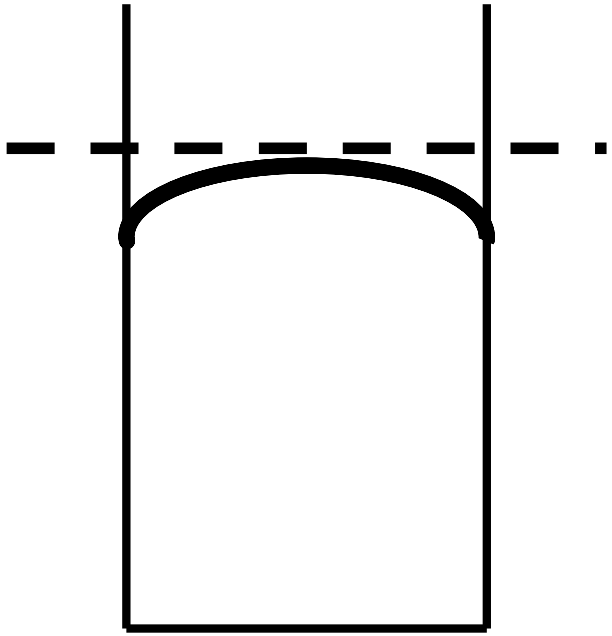

Matematyka

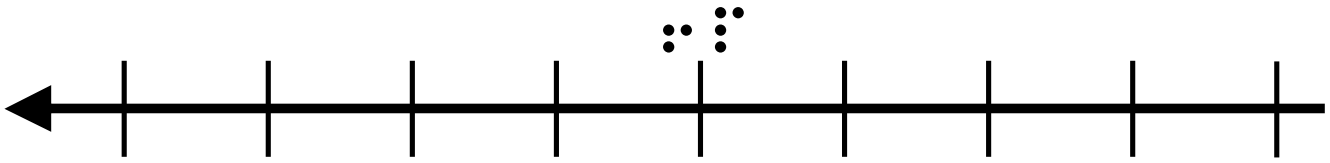

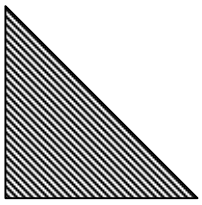

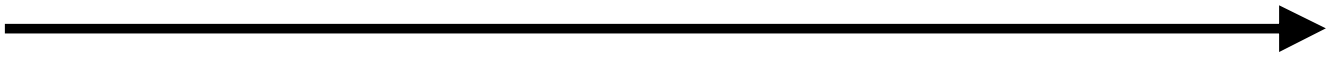

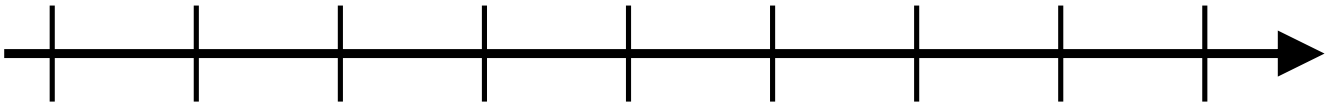

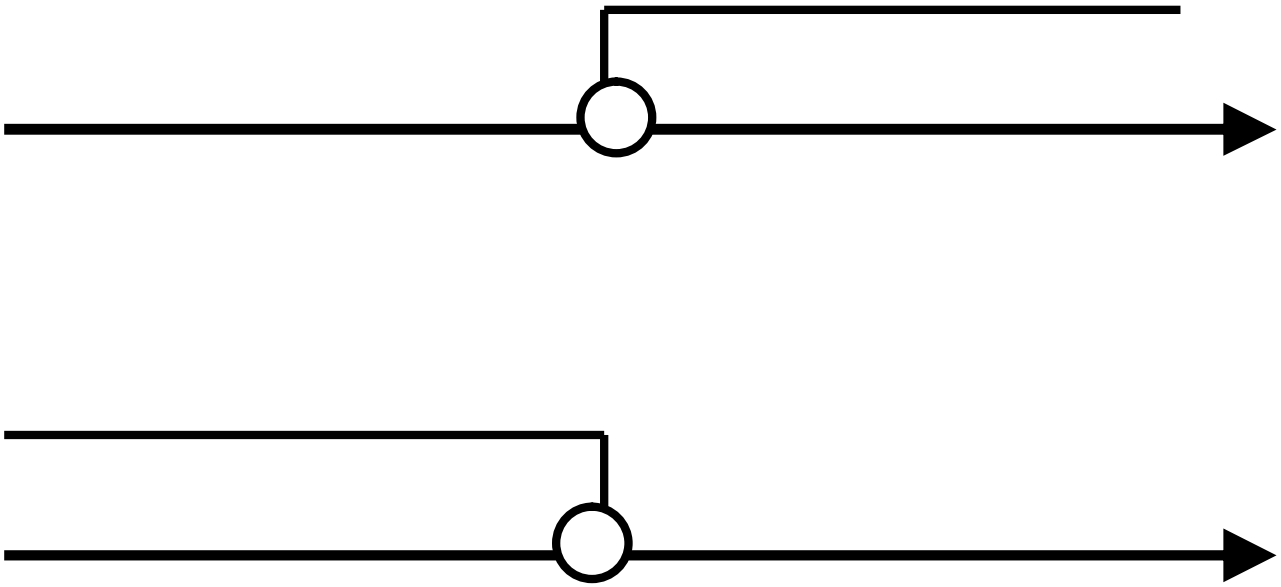

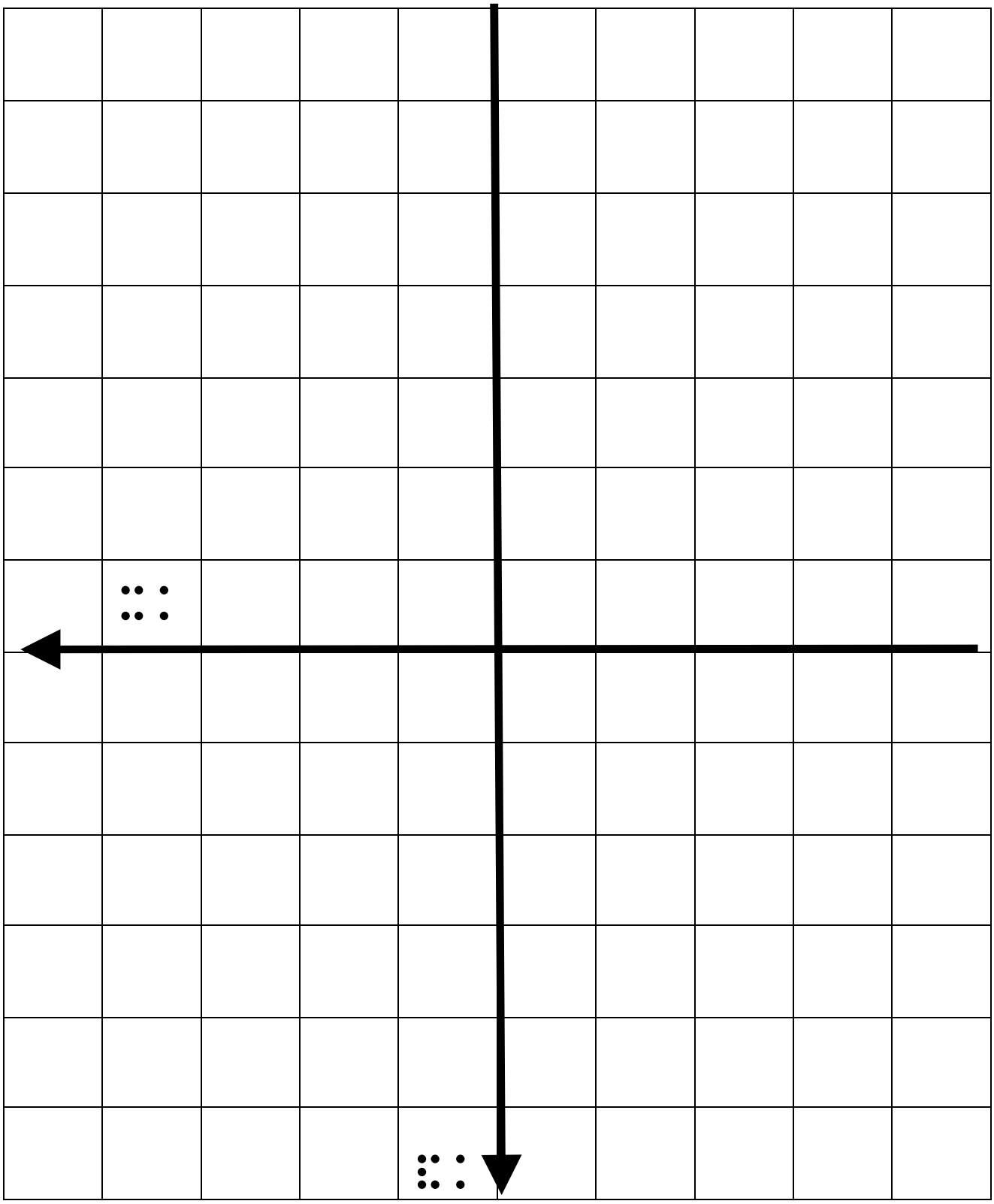

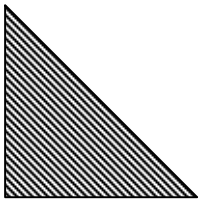

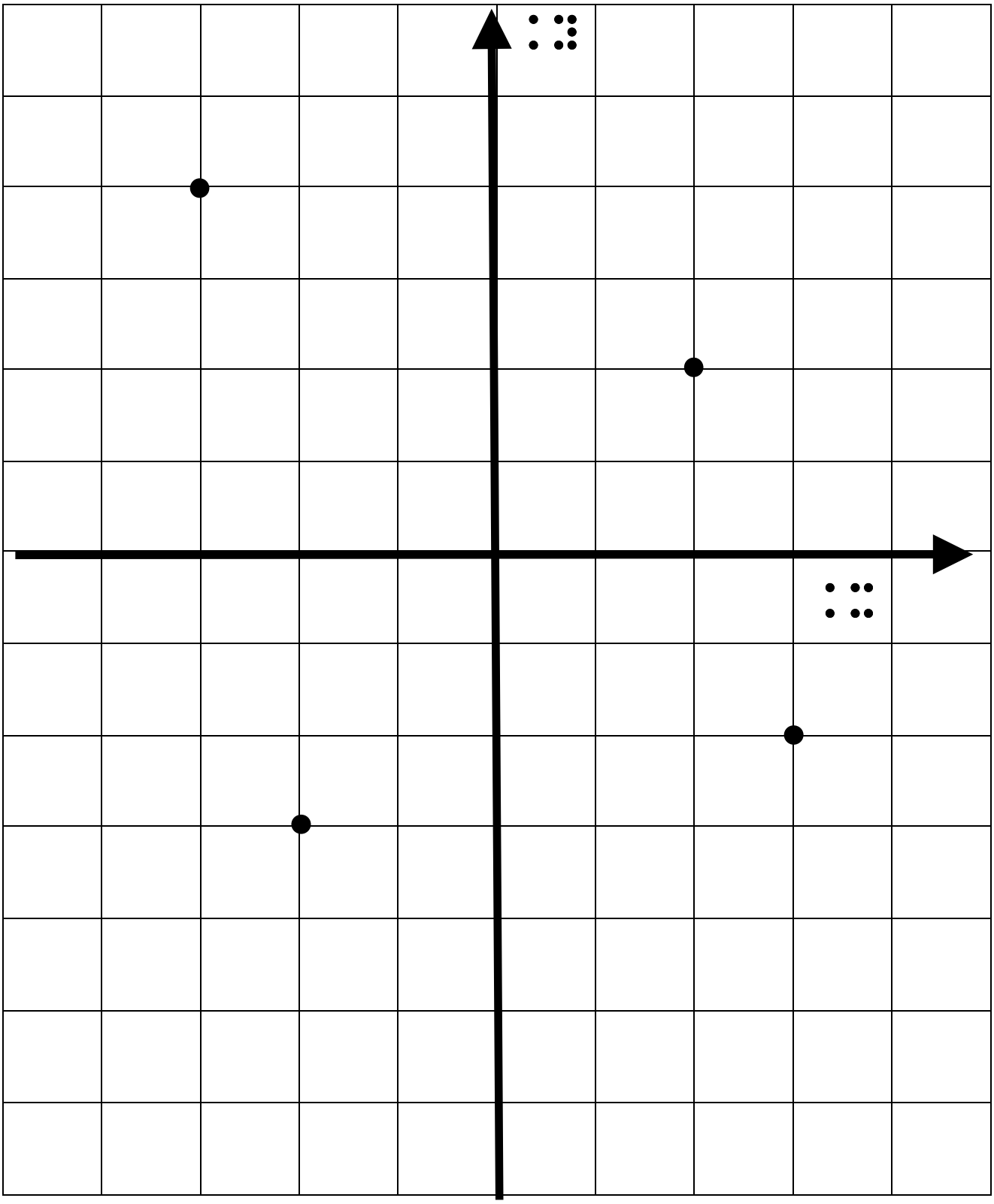

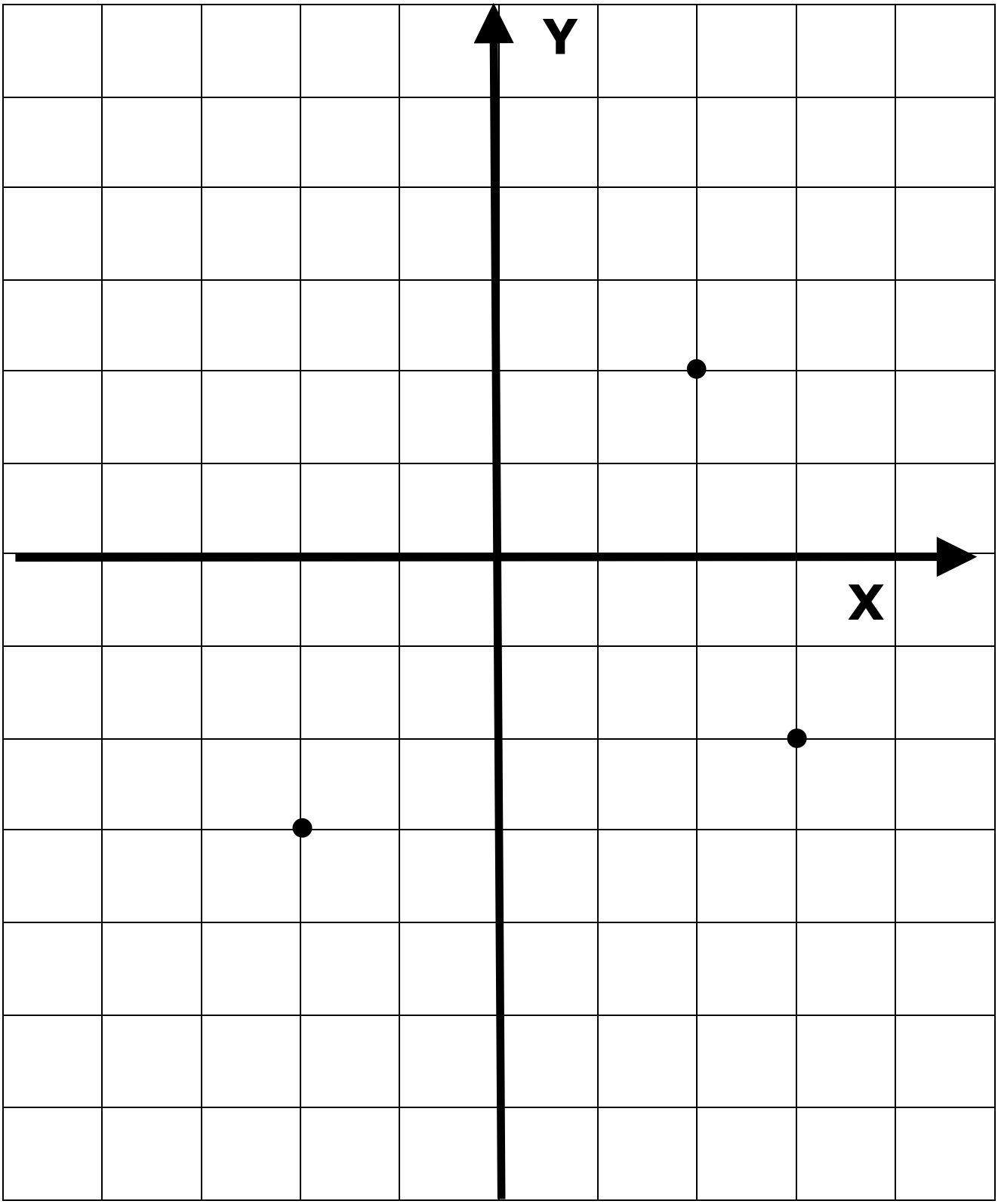

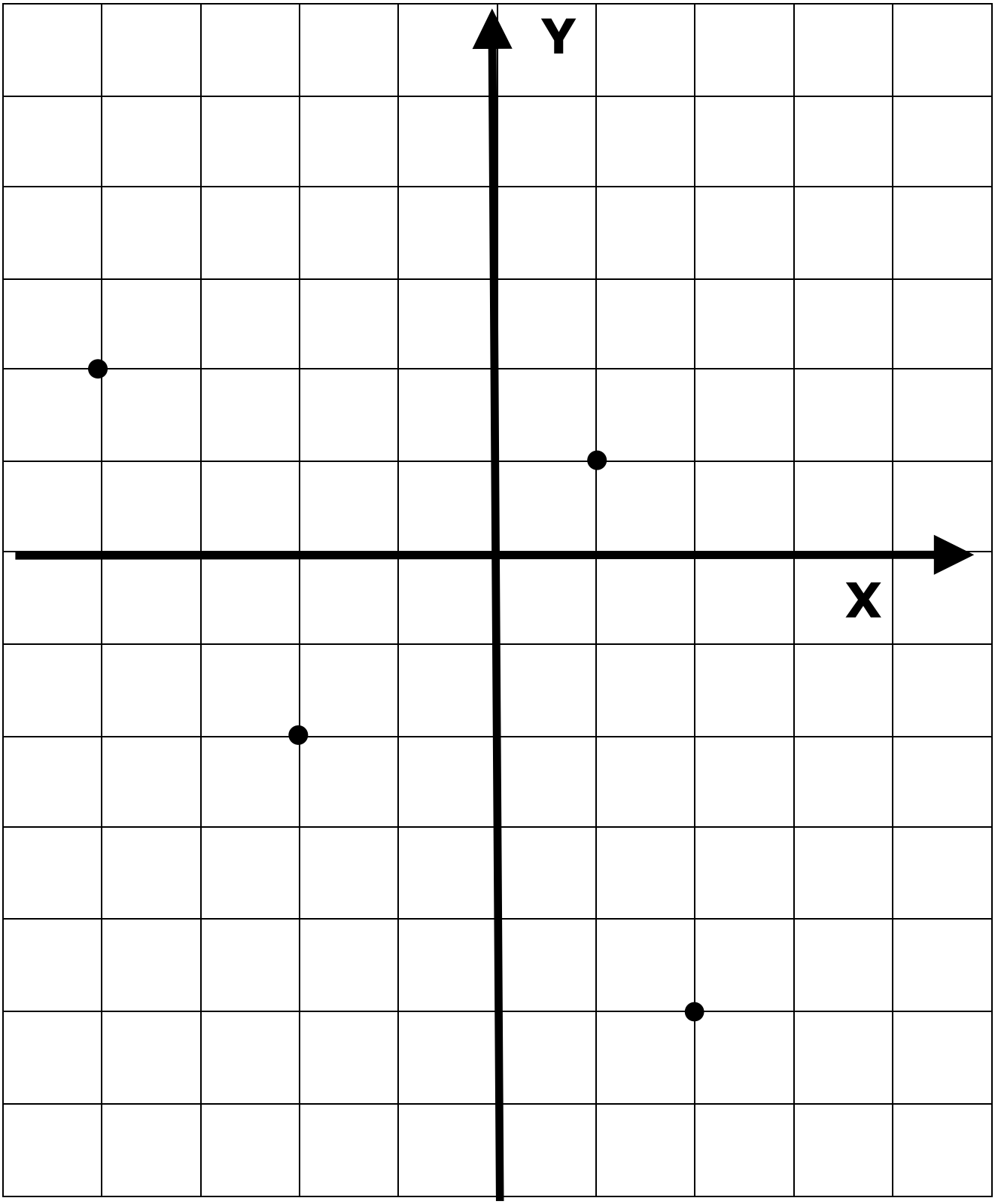

Y
X

Y
X

Oś liczbowa

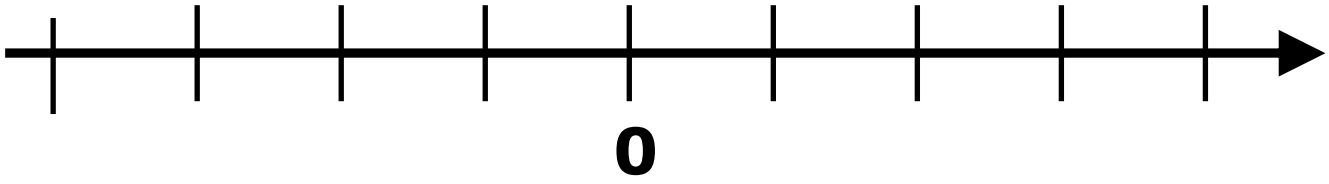

Osie

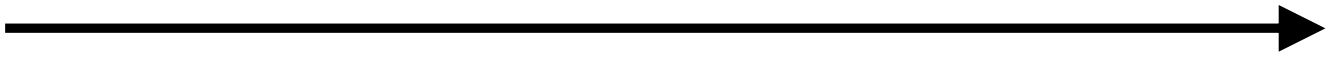

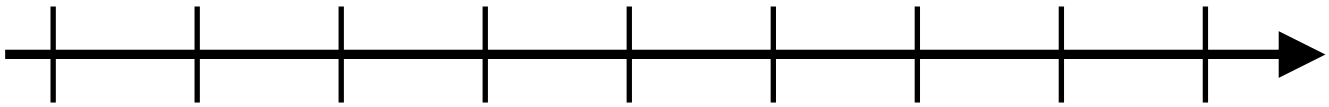

Oś - przedział otwarty

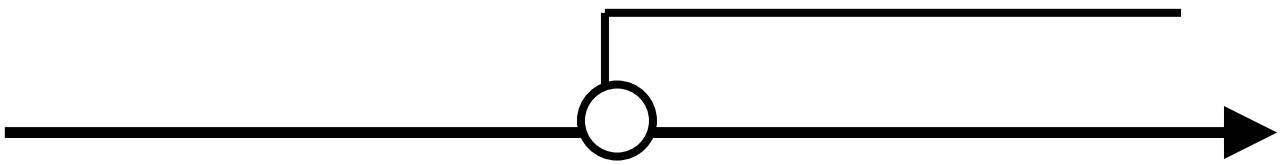

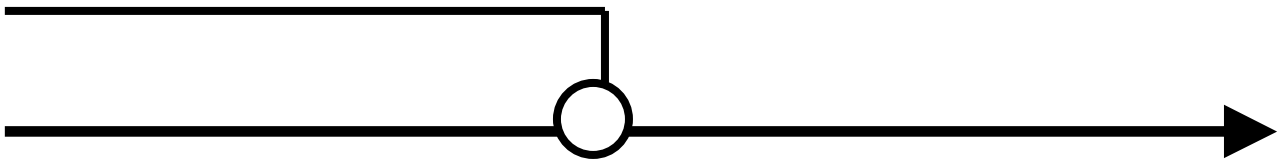

Oś - przedział domknięty

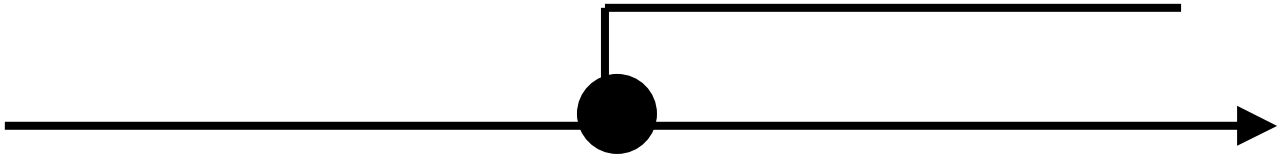

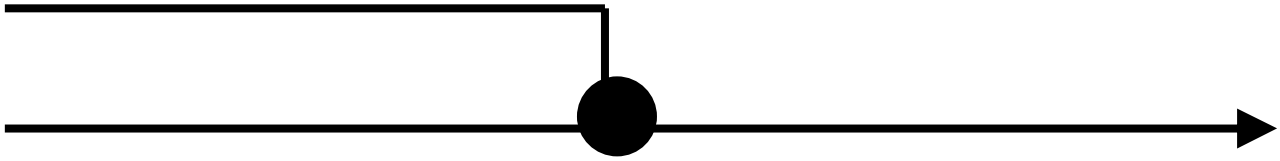

Układ współrzędnych

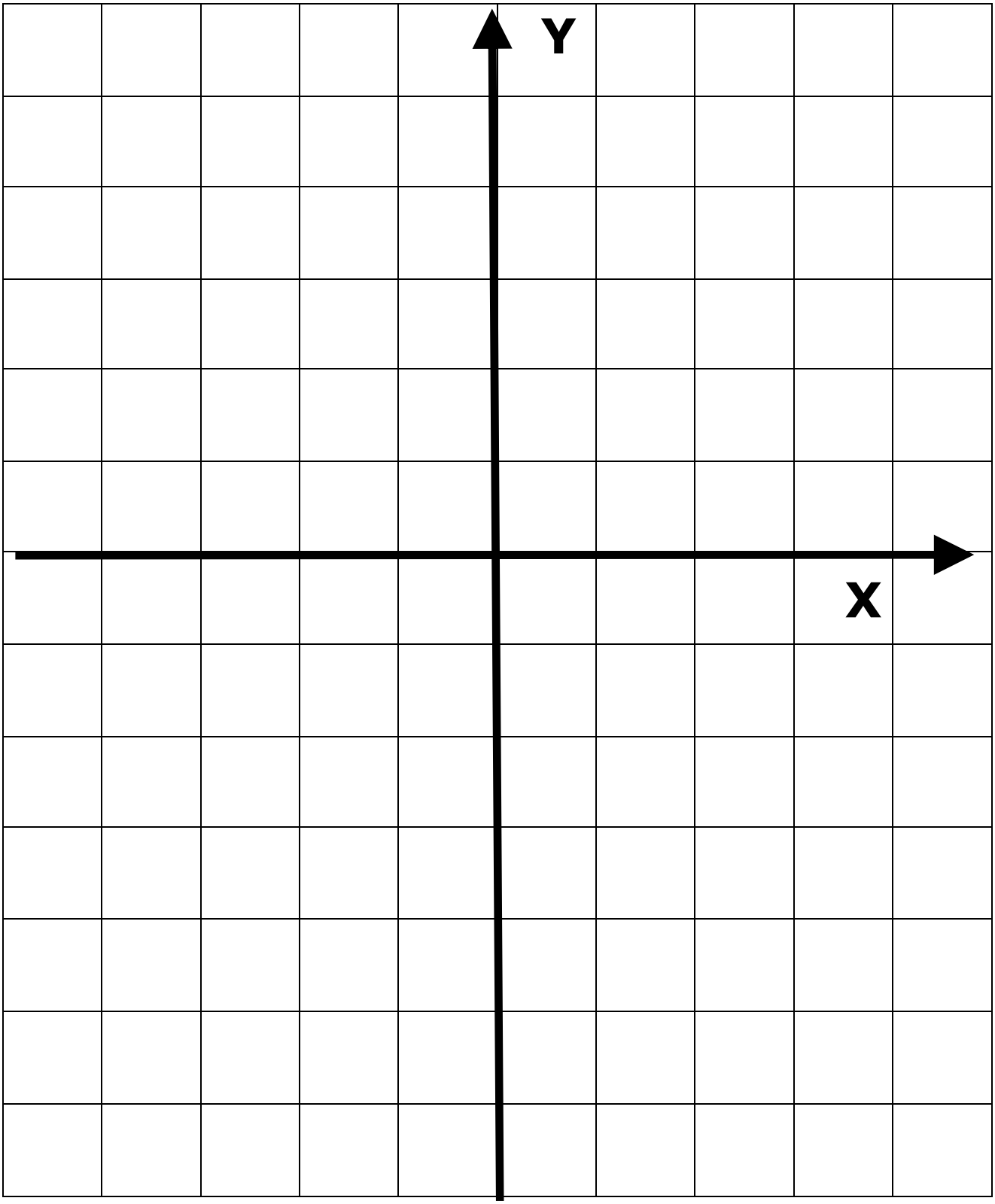

Układ współrzędnych - punkty

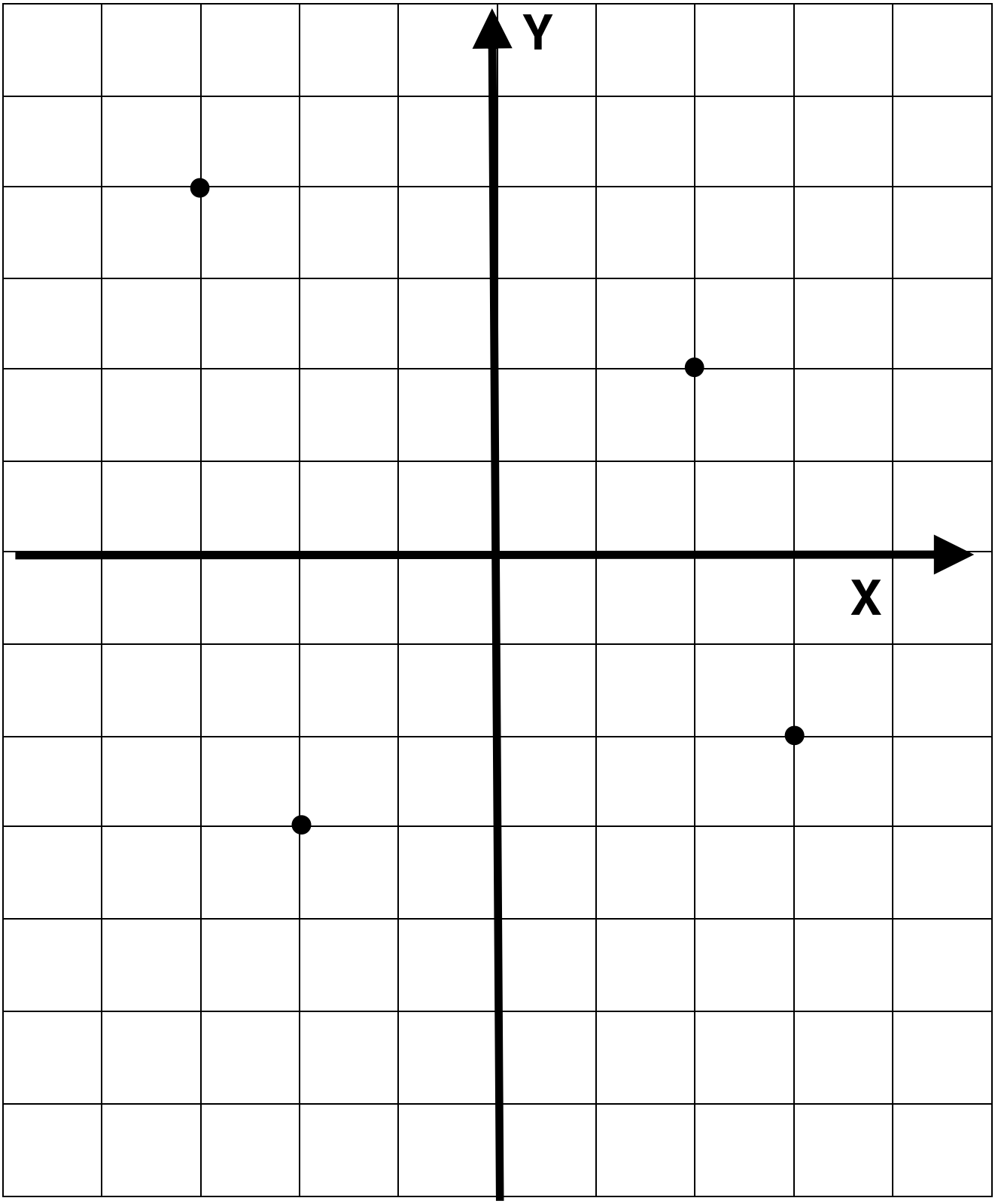

Układ współrzędnych - punkty

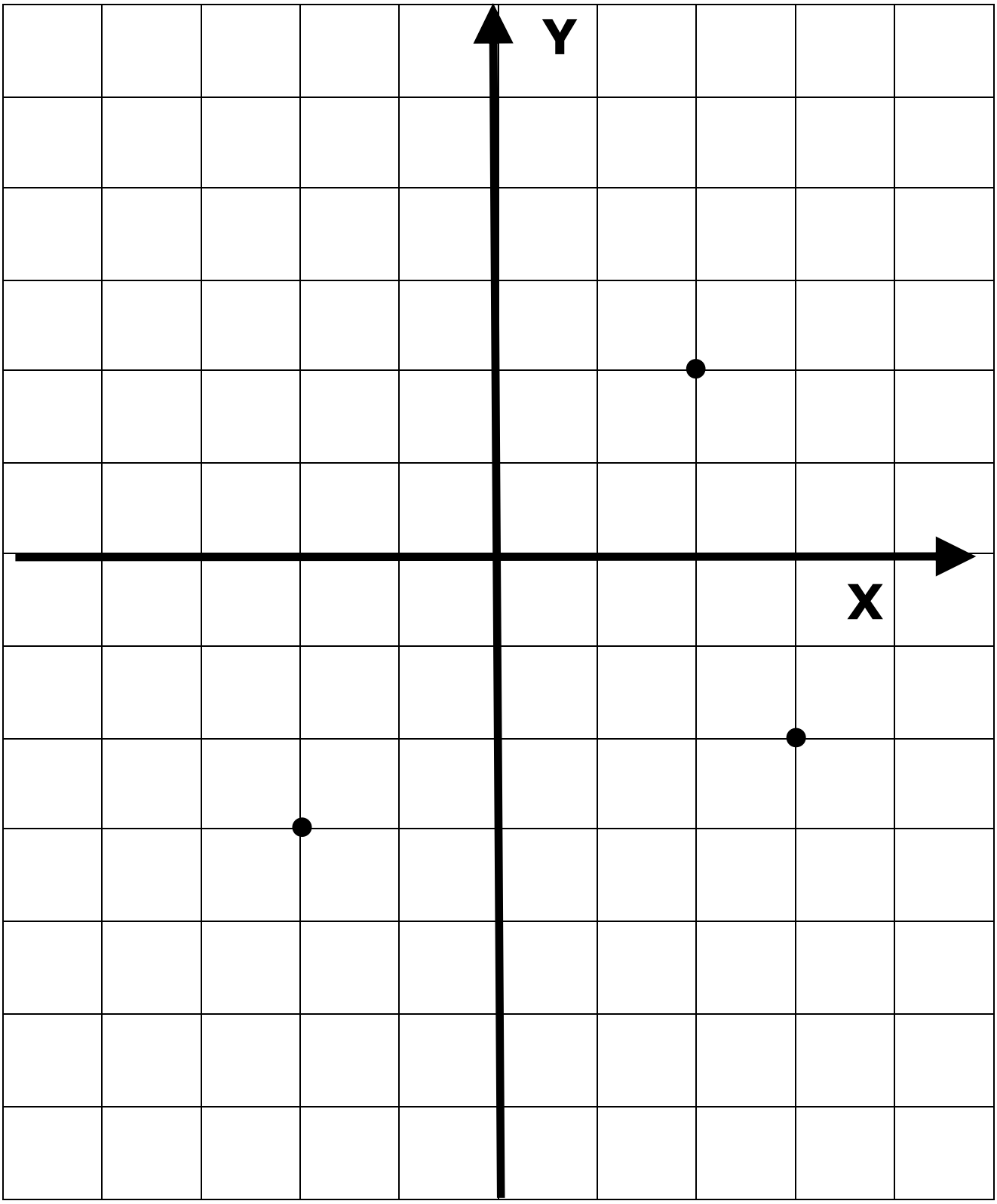

Układ współrzędnych - punkty

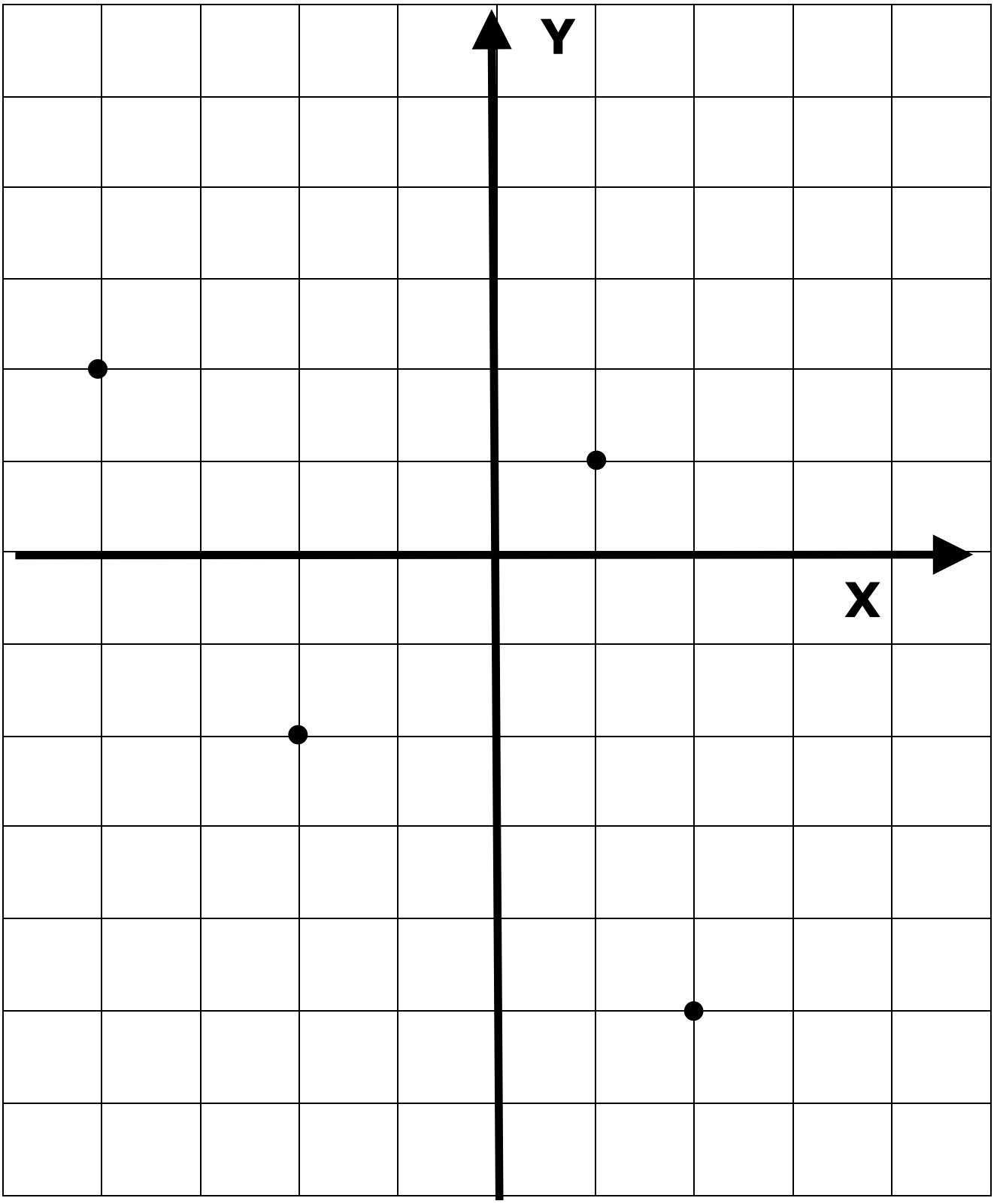

Geografia

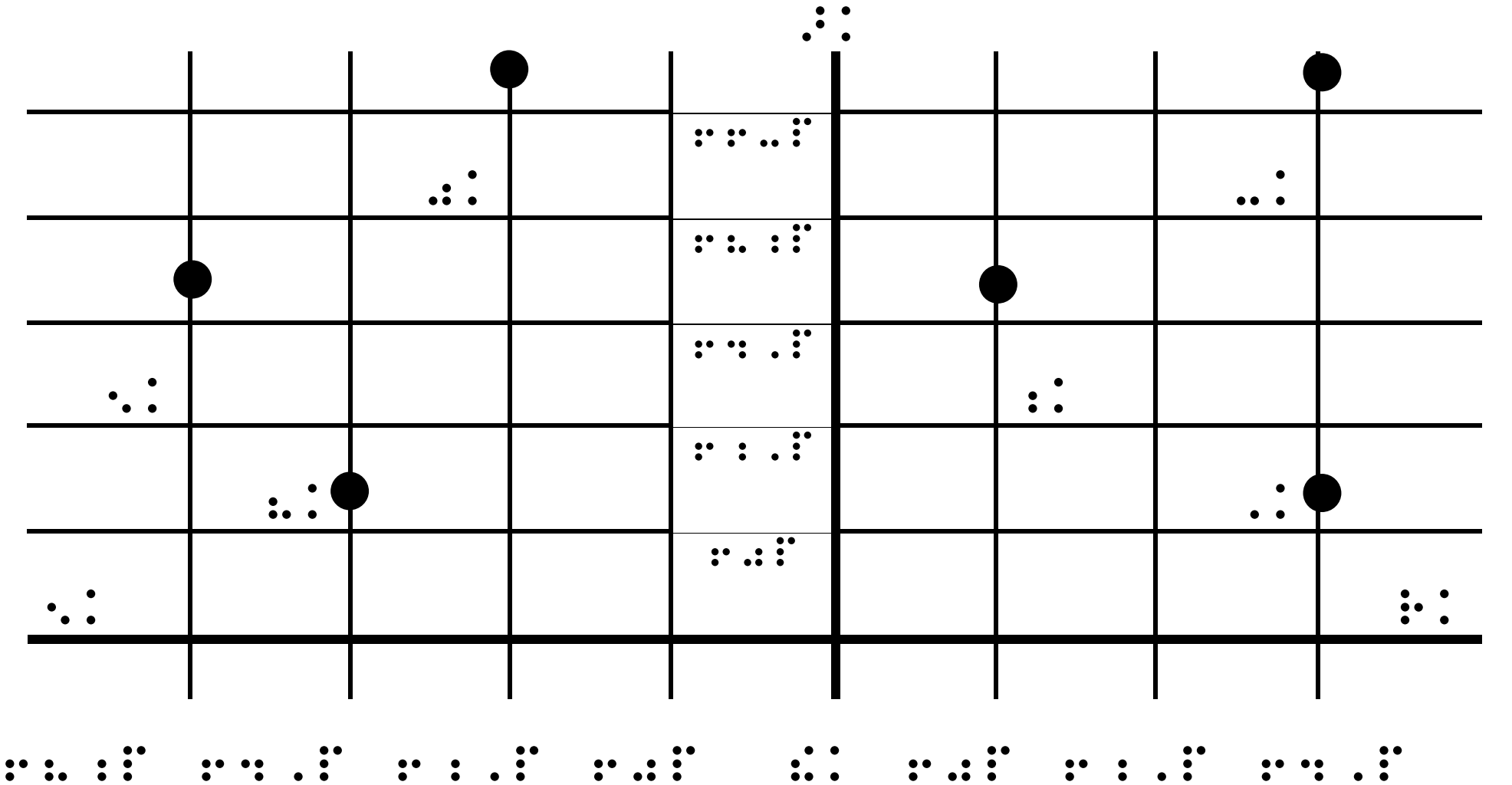

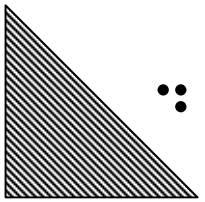

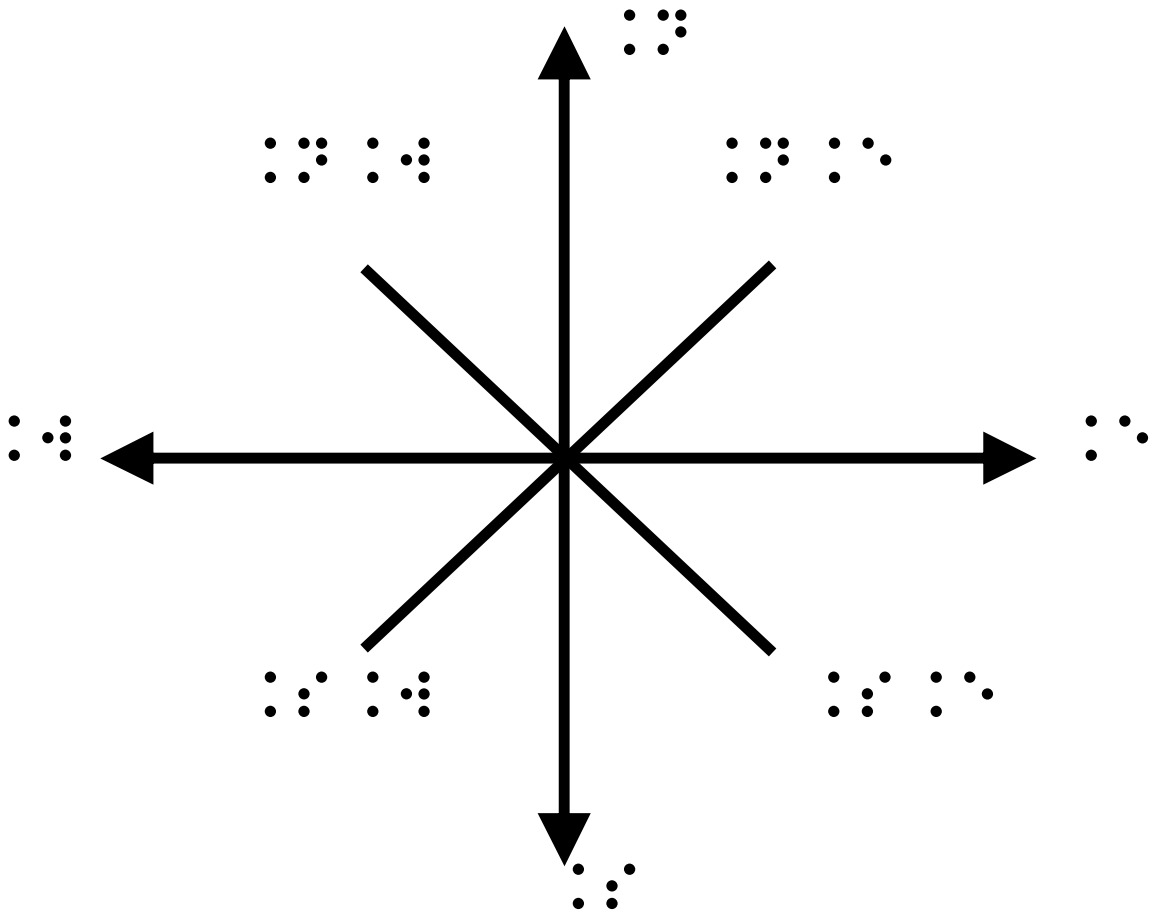

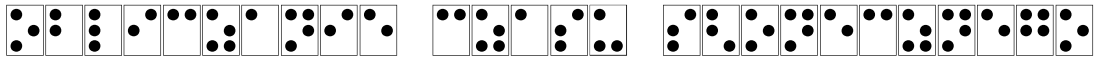

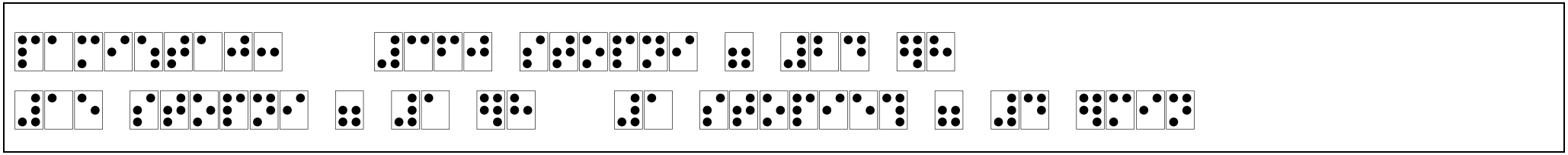

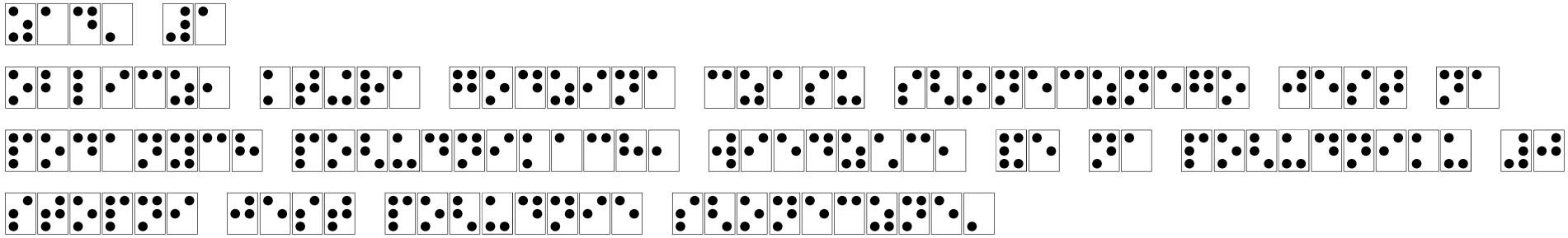

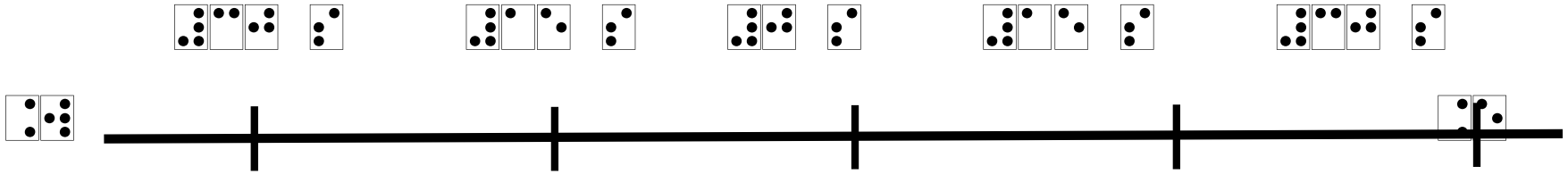
... ... í í

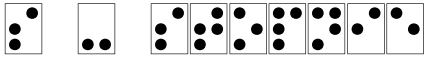

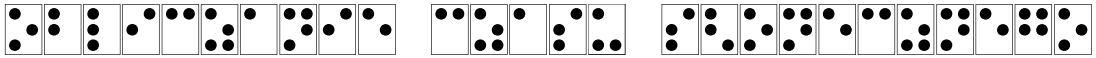

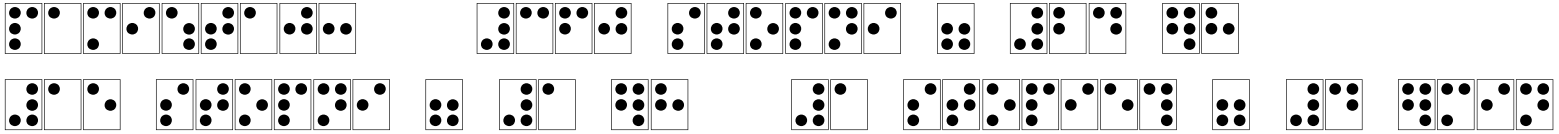

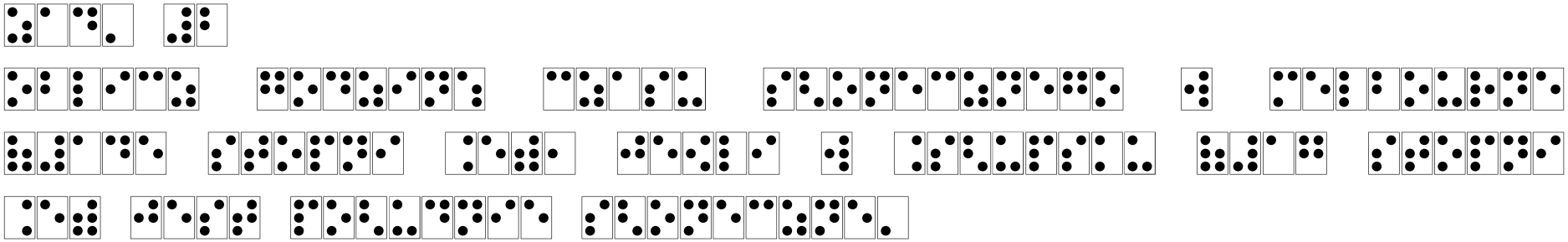

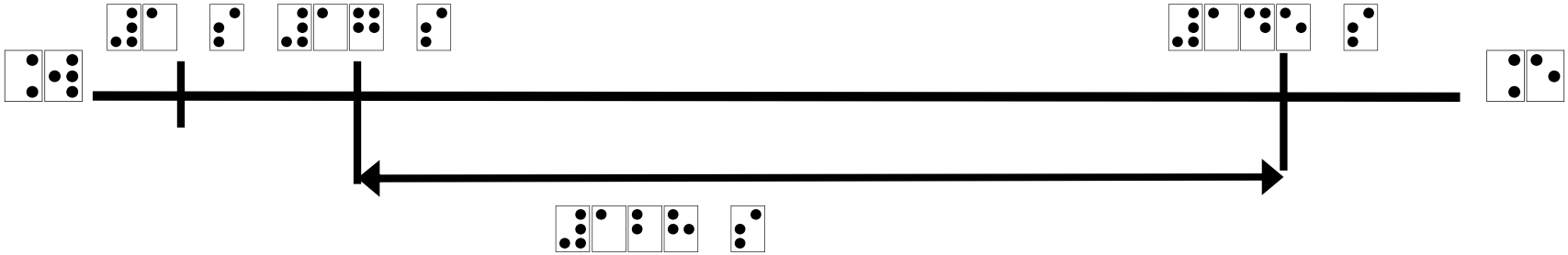

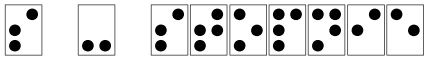

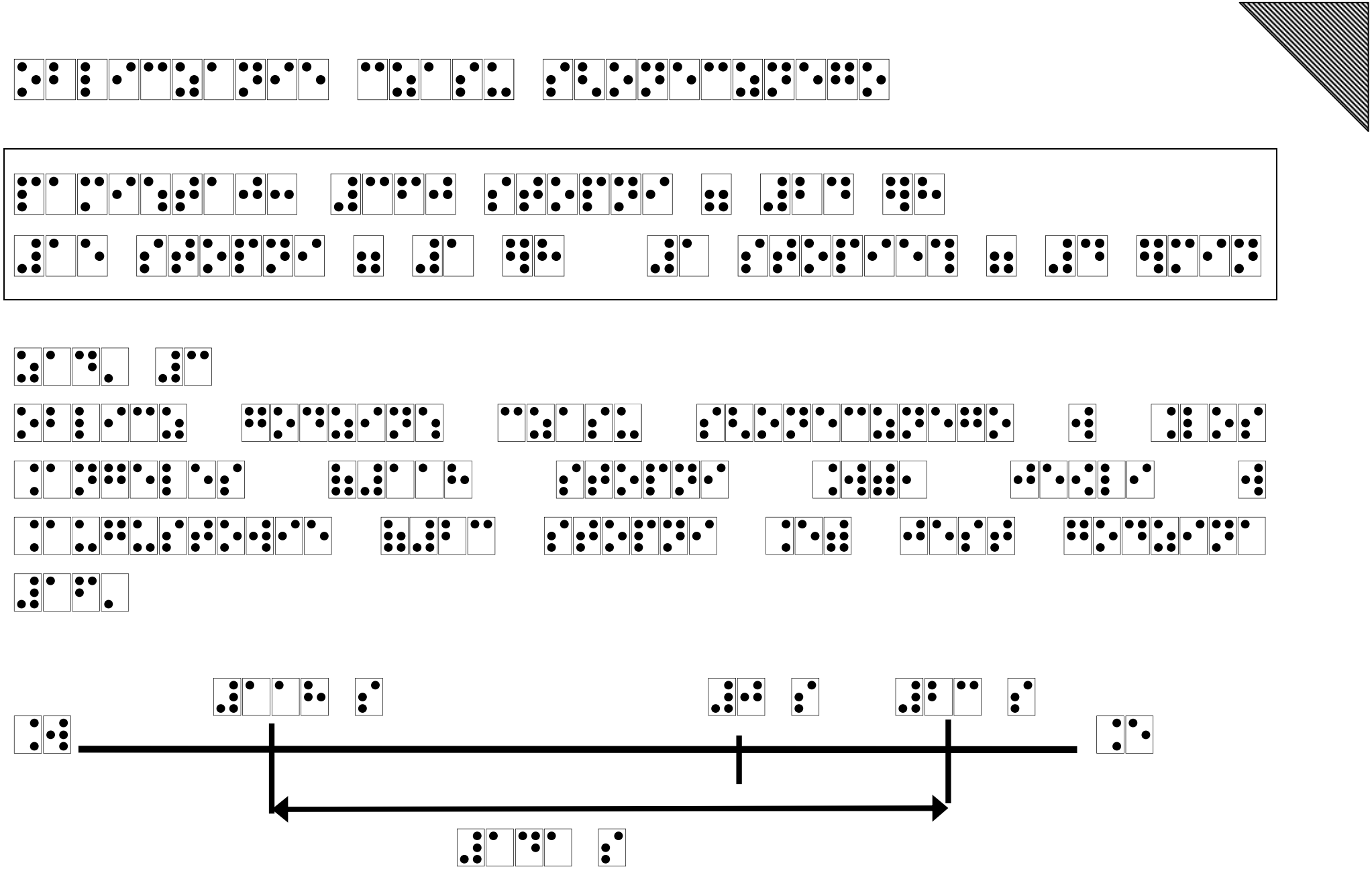

⠊⠝⠞⠑⠗⠝⠁⠇ ⠓⠽⠙⠗⠁⠥⠇⠊⠉ ⠎⠽⠍⠍⠑⠞⠗⠽

⠠⠁⠗⠞⠊⠉⠇⠑ ⠼⠚⠚⠚⠚

⠠⠊⠝⠙⠑⠭ ⠁⠇⠓⠁⠃⠑⠞⠊⠉⠁ ⠞⠁⠃⠇⠁
⠠⠊⠝⠙⠑⠭ ⠁⠇⠓⠁⠃⠑⠞⠊⠉⠁

Czytanie współrzędnych geograficznych

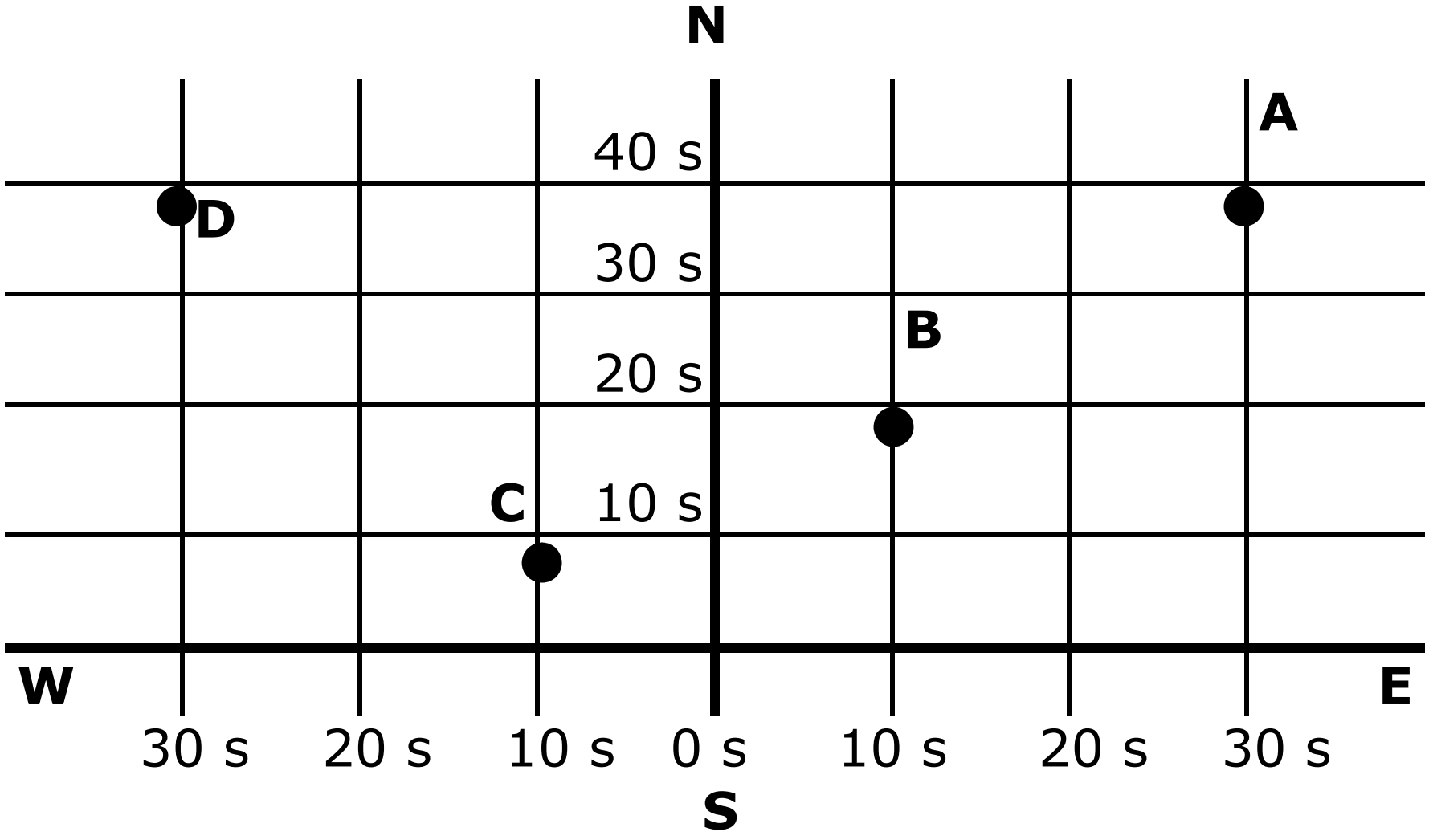

s - stopnie

Czytanie współrzędnych geograficznych

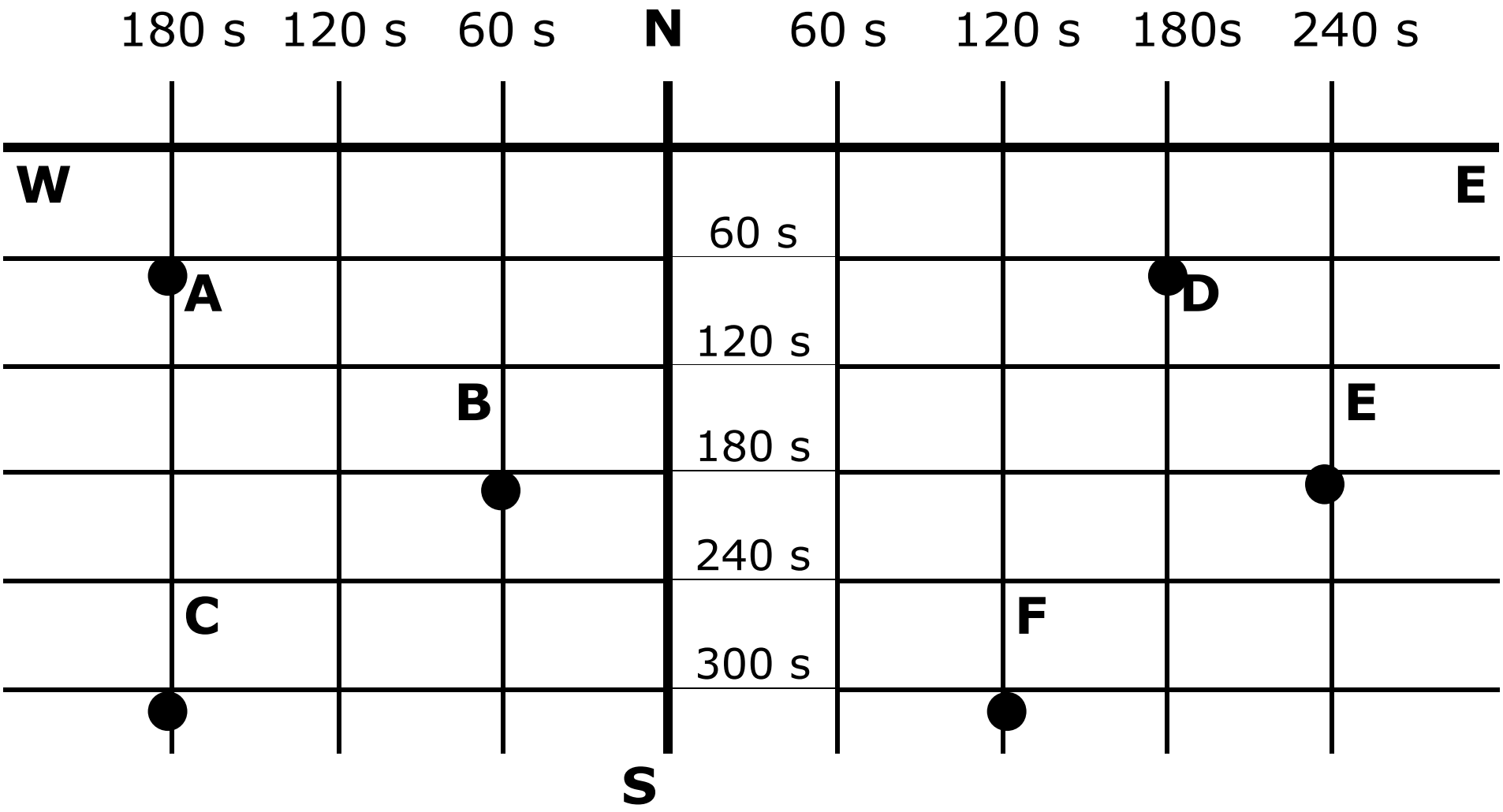

Kierunki świata

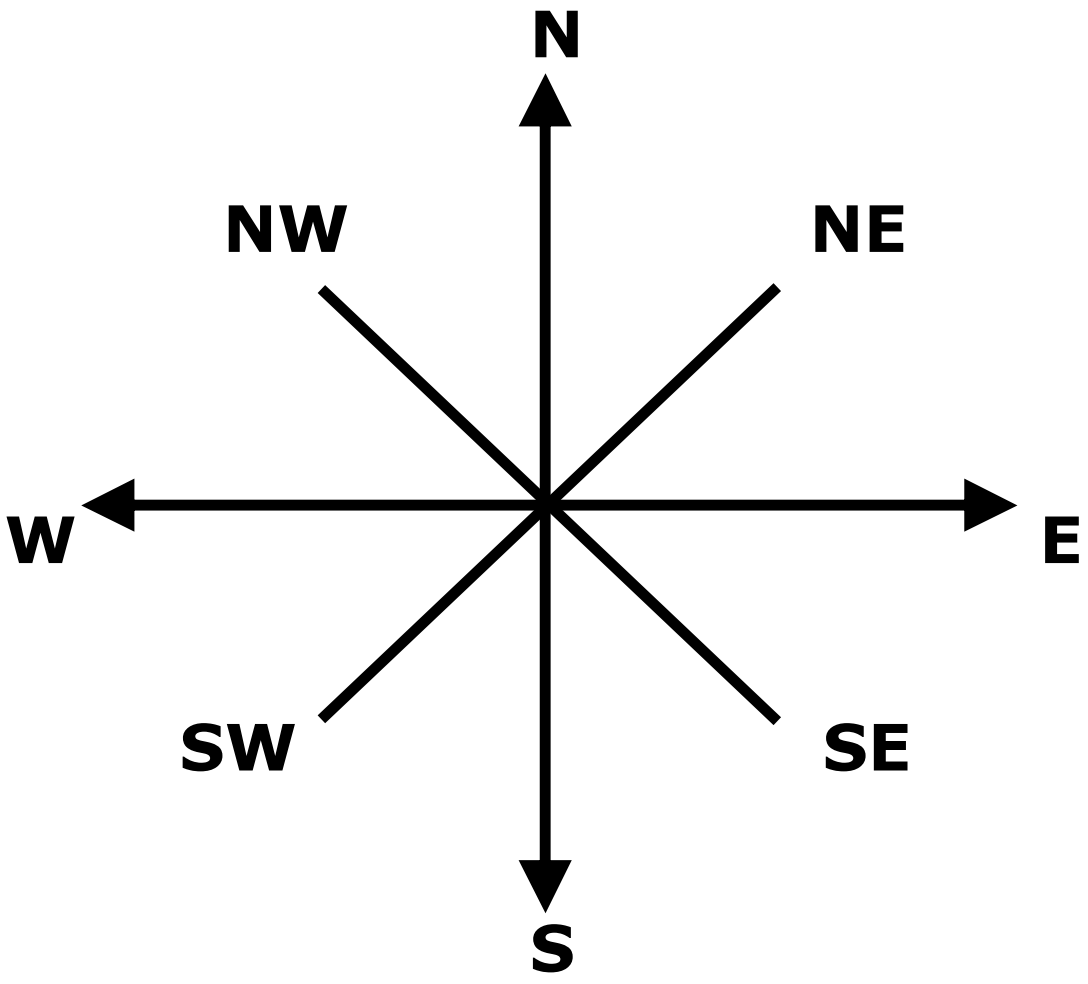

N (North) – północ
S (South) – południe
E (East) – wschód
W (West) - zachód

Obliczanie czasu słonecznego

Pamiętaj:	360 stopni – 24 h
	15 stopni – 1 h
	1 stopień – 4 min

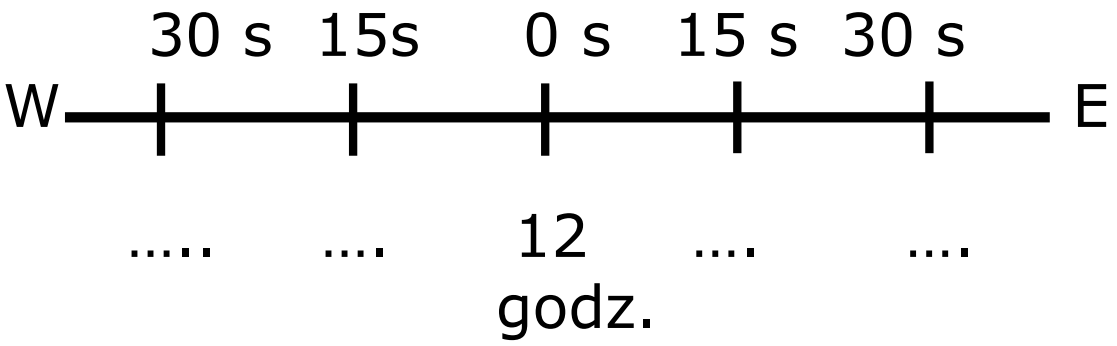

Zad. 1
Oblicz, która godzina czasu słonecznego jest na podanych południkach, wiedząc, że na południku 0 stopni jest południe słoneczne.

s - stopnie

Obliczanie czasu słonecznego

Pamiętaj:	360 stopni – 24 h
	15 stopni – 1 h
	1 stopień – 4 min

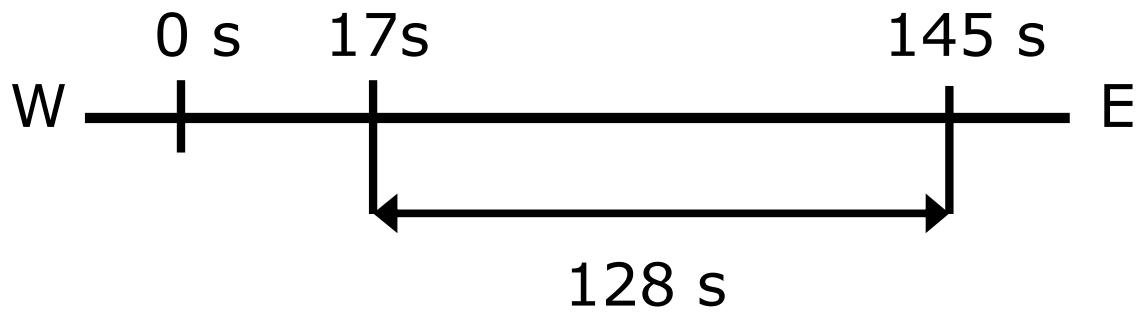

Zad. 2

Oblicz godzinę czasu słonecznego w Melbourne (145 stopni E), jeśli w Słupsku (17 stopni E) jest południe słoneczne.

s - stopnie

Obliczanie czasu słonecznego

Pamiętaj:	360 stopni – 24 h
	15 stopni – 1 h
	1 stopień – 4 min

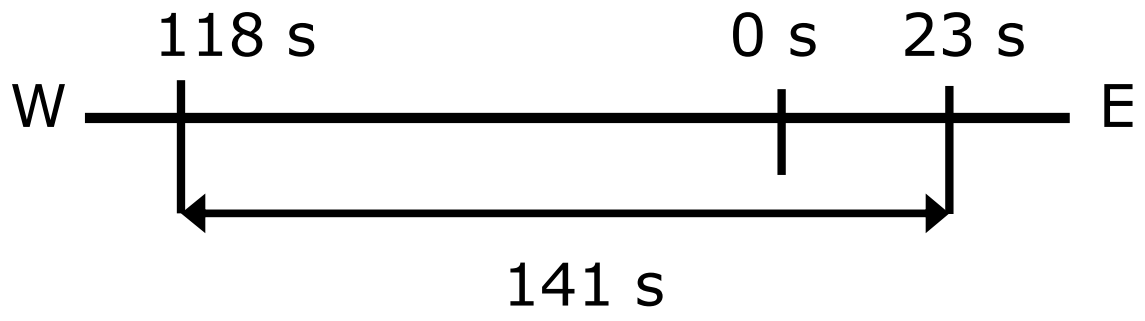

Zad. 3

Oblicz godzinę czasu słonecznego w Los Angeles (118 stopni W), jeśli w Augustowie (23 stopni E) jest godzina 16.

s - stopnie

Meander

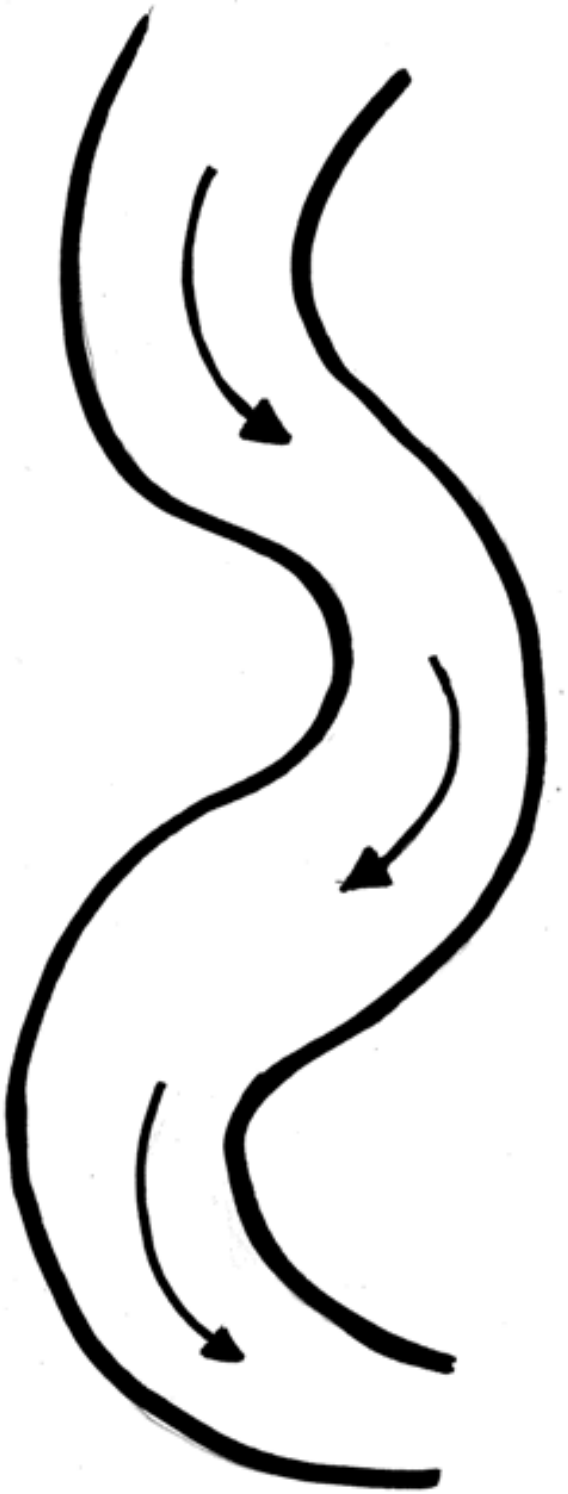

Starorzecza

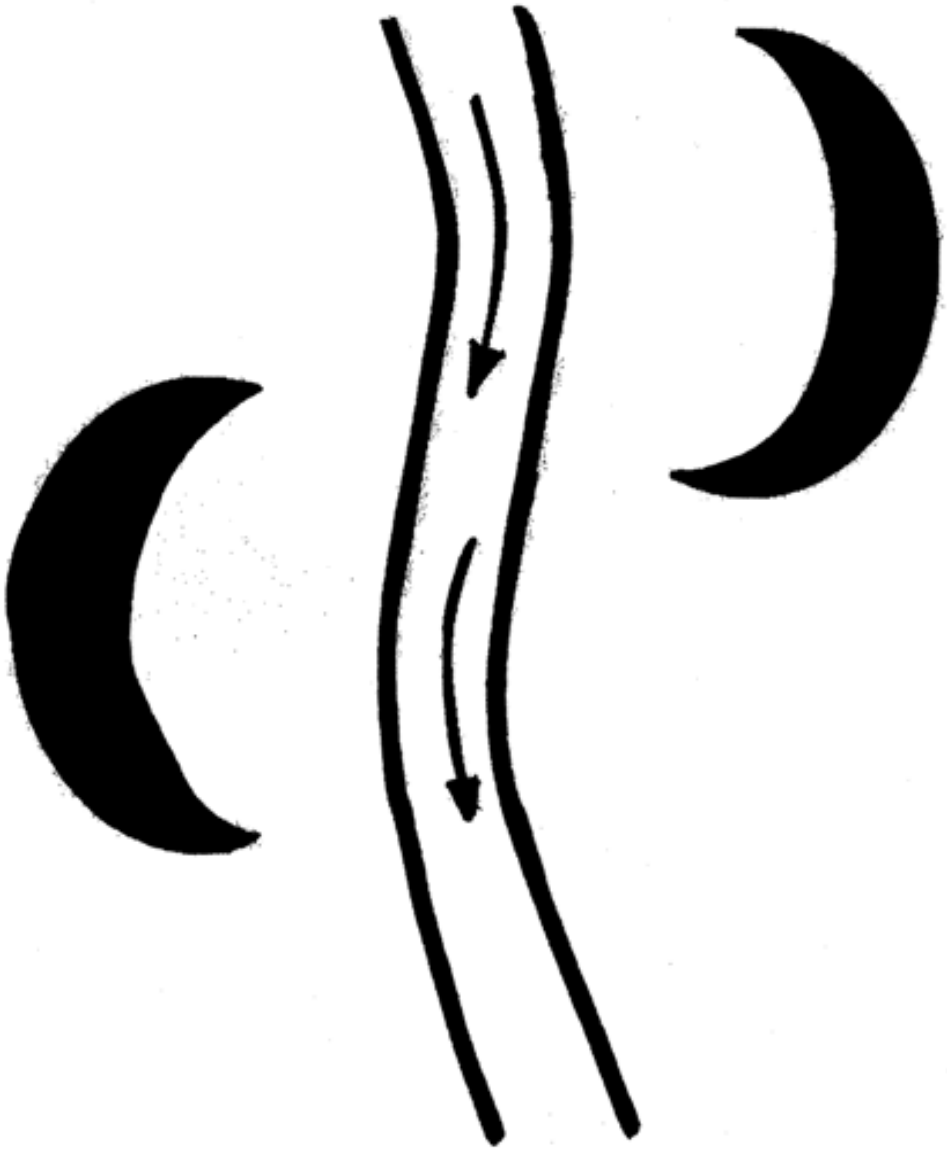

Współrzędne geograficzne Polski

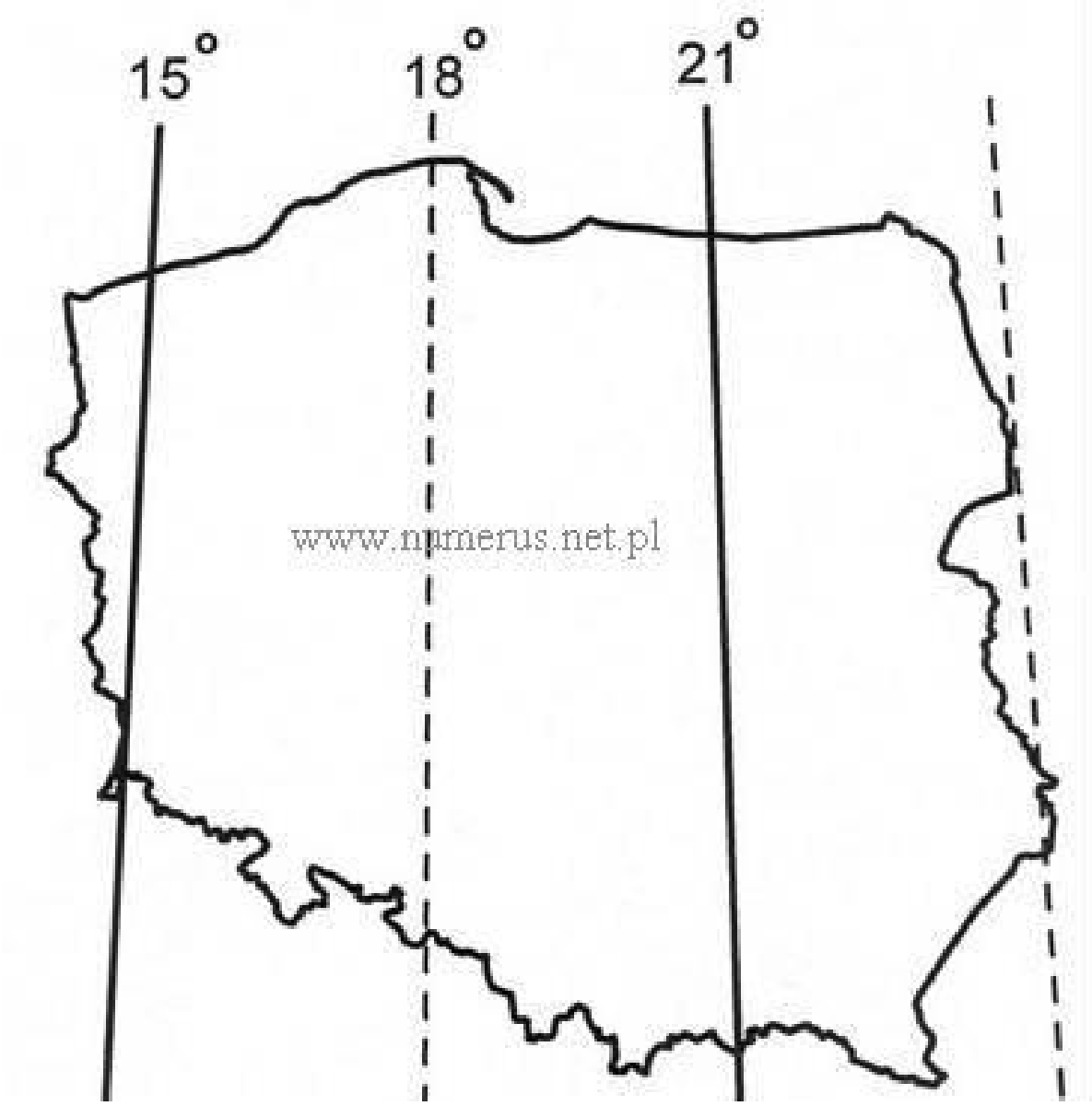

Podziaûadministracyjny Polski

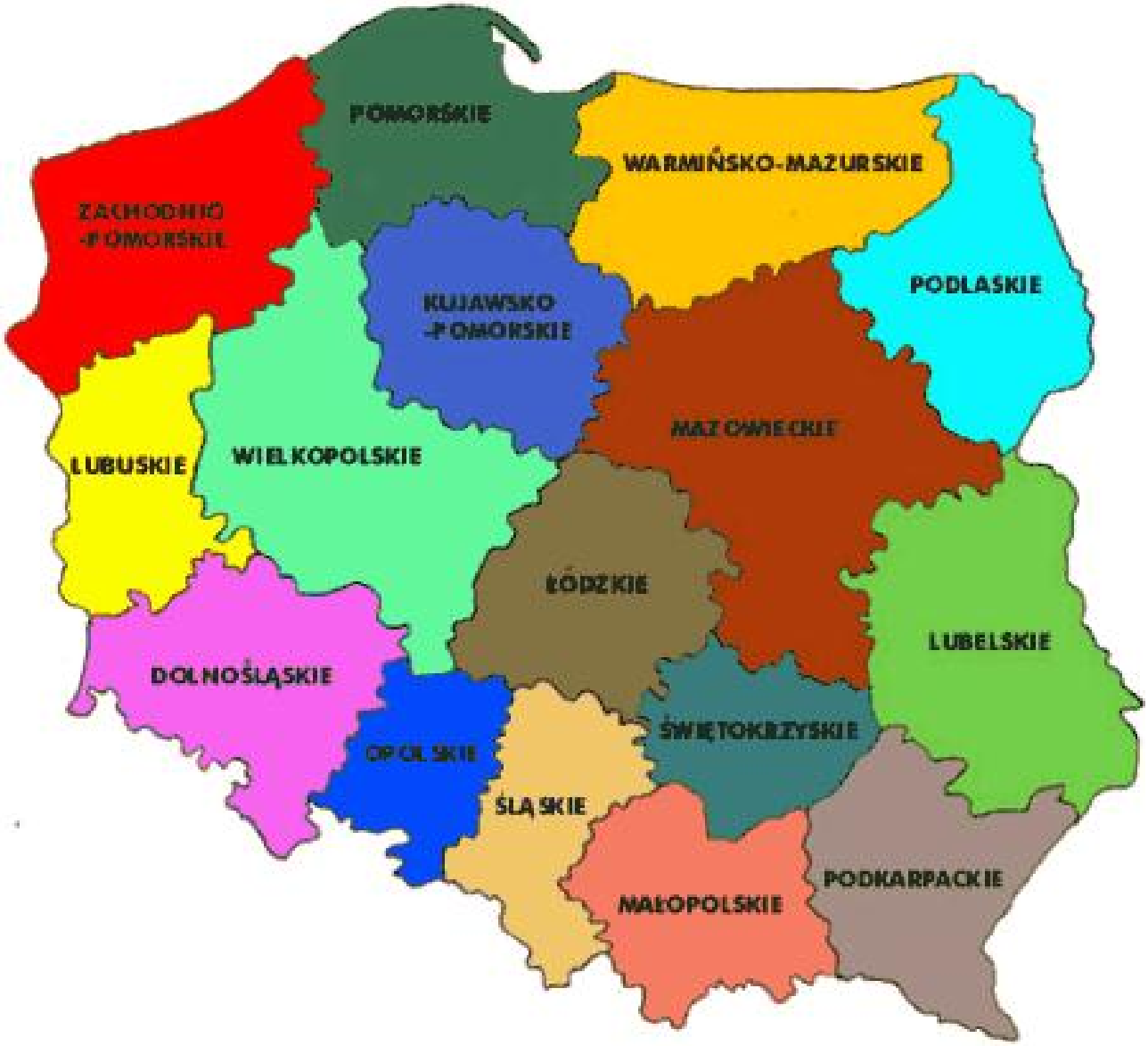